CHAPTER 10 EXERCISES

1.

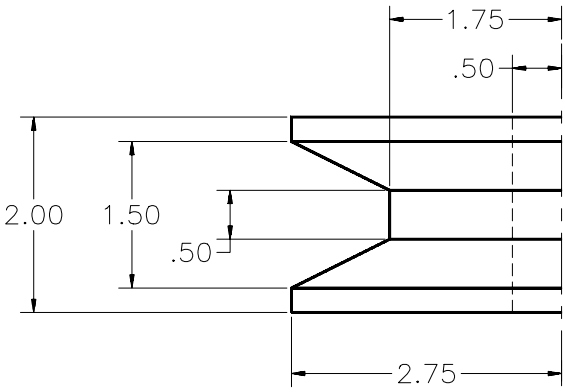

Figure ME10-1

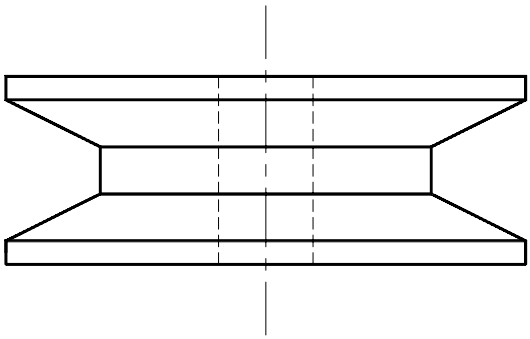

Figure ME10-2

Pulley

Draw one side of the pulley shown in Figure ME10-1. Use the ***Mirror*** command to complete the other side (see Figure ME10-2). ***Save*** the drawing as **PULLEY.**

2.

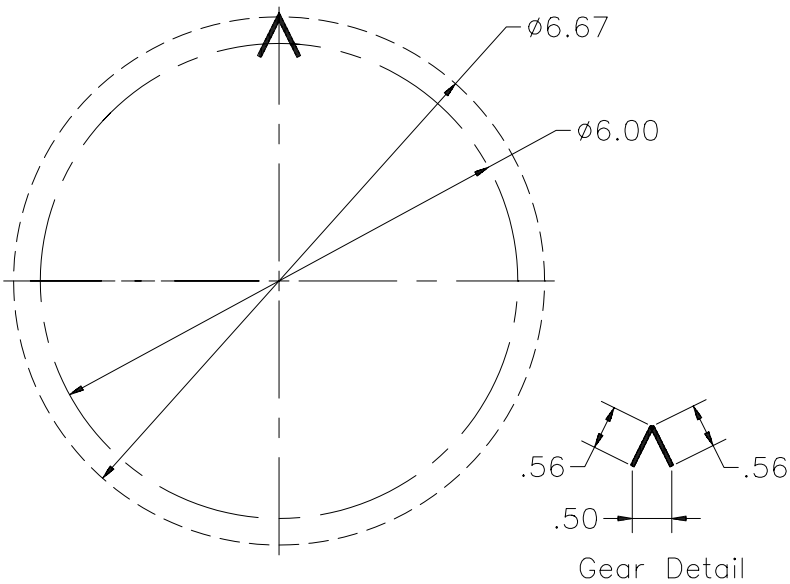

Figure ME10-3

Spur Gear

Complete the diagram of the spur gear shown in Figure ME10-3. Use the ***Array*** command with the ***Polar*** option to create 36 teeth around the entire circle. ***Save*** the drawing as **SGEAR.**

Copyright 2000 The McGraw-Hill Companies. All rights reserved.

3.

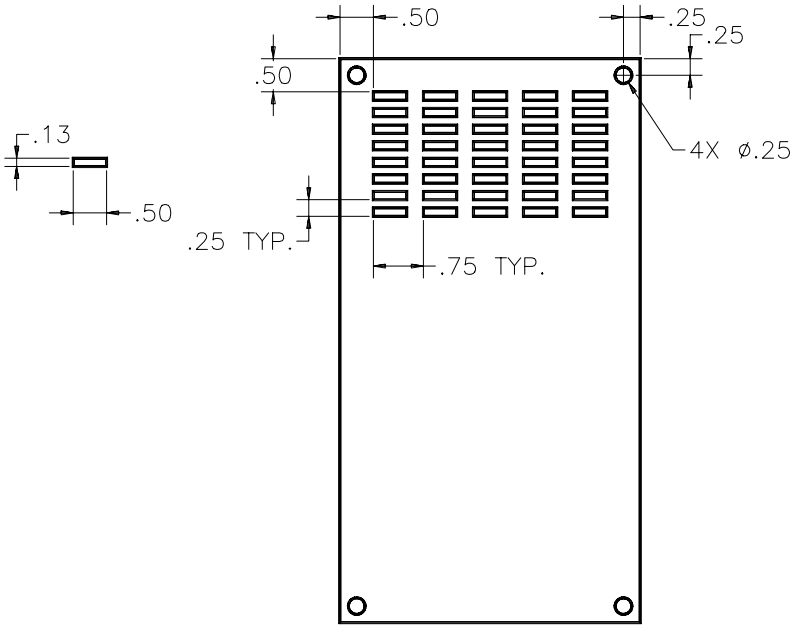

Figure ME10-4

Ventilation Panel

Complete the drawing of the ventilation panel in Figure ME10-4. Use the ***Array*** command with the ***Rectangular*** option to create a total of 8 rows and 5 columns. ***Save*** the drawing as **VENTPNL.**

4.

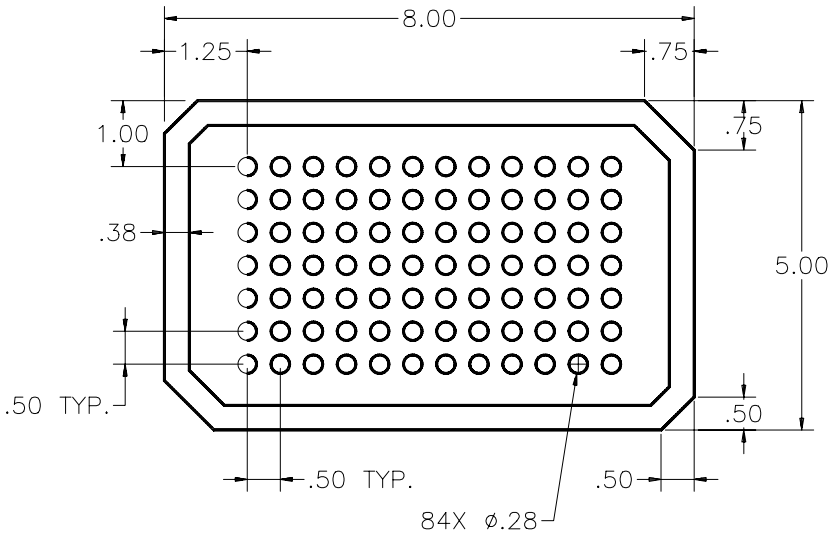

Figure ME10-5

Filter

Draw the filter shown in Figure ME10-5. Use the ***Chamfer*** command to create the 45 corners on the inner and outer rectangles. Complete the filter by using a ***Rectangular Array*** to create 7 rows and 12 columns of the .28 diameter holes. ***Save*** the drawing as **FILTER.**

Copyright 2000 The McGraw-Hill Companies. All rights reserved.