CHAPTER 24 EXERCISES

1.

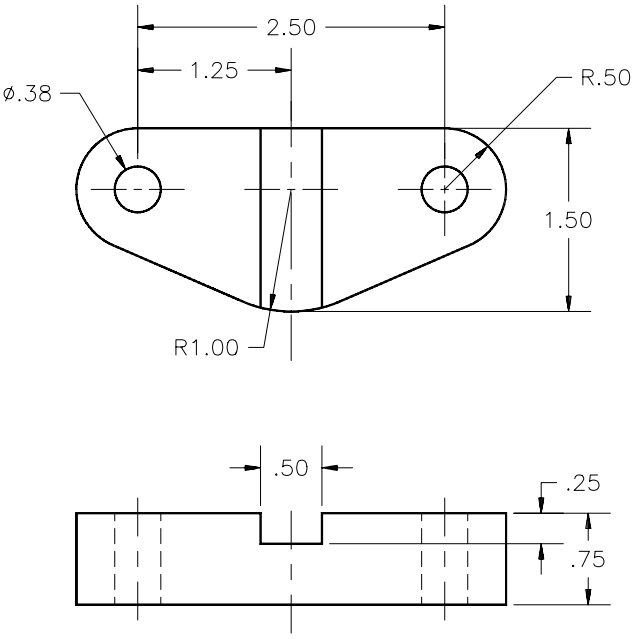

Figure ME24-1

Feeder Plate

Complete three views of the drawing shown in Figure ME24-1. Use different ***Layers*** to draw each linetype. ***Insert*** an appropriate border and titleblock. ***Save*** the drawing as **CH24EX1-M.**

2.

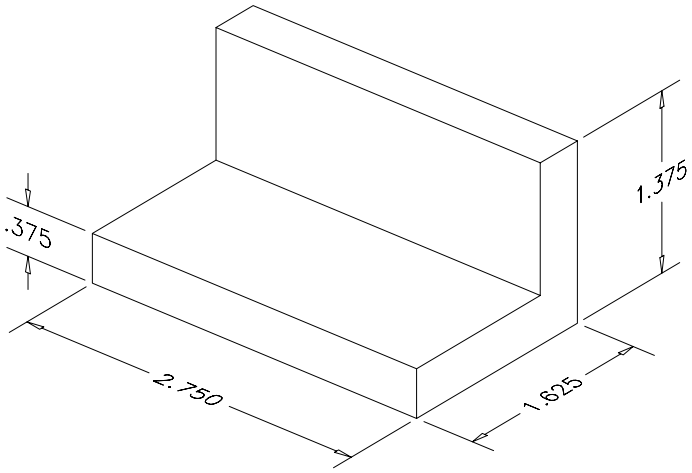

Figure ME24-2

Angle Bracket

Complete all the views necessary to describe the angle bracket shown in Figure ME24-2. Use an appropriate border and titleblock. ***Save*** the drawing as **CH24EX2-M.**

Copyright 2000 The McGraw-Hill Companies. All rights reserved.

3.

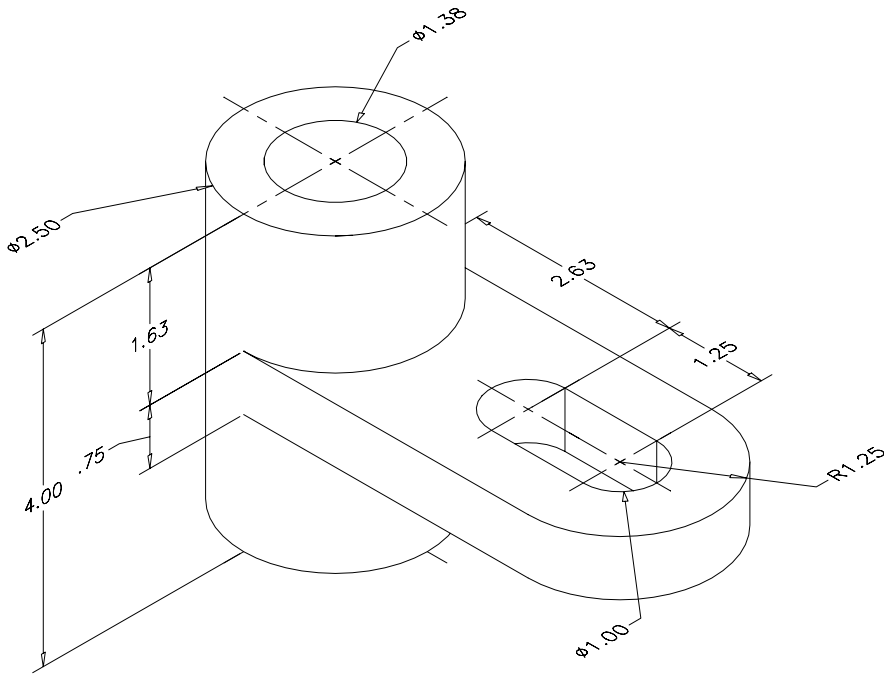

Figure ME24-3

Shaft Support

Complete a multiview drawing of the shaft support shown in Figure ME24-3. ***Save*** the drawing as **CH24EX3-M.**

4.

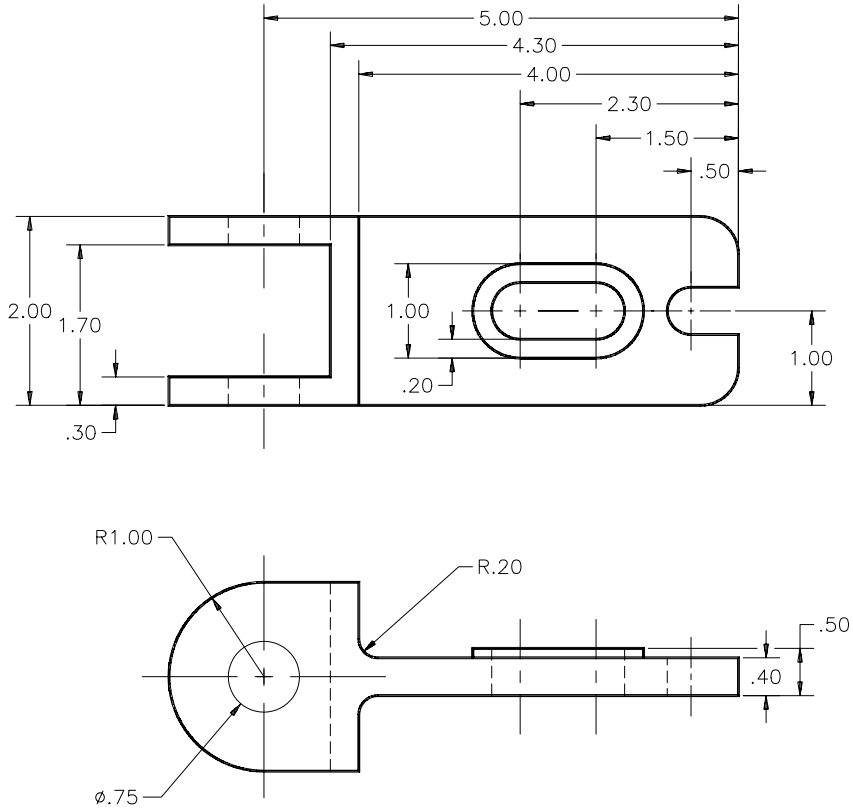

Figure ME24-4

Lift Block

Create a multiview drawing of the lift block shown in Figure ME24-4 complete with three views. ***Save*** the drawing as **CH24EX4-M.**

Copyright 2000 The McGraw-Hill Companies. All rights reserved.