CHAPTER 27 EXERCISES

1.

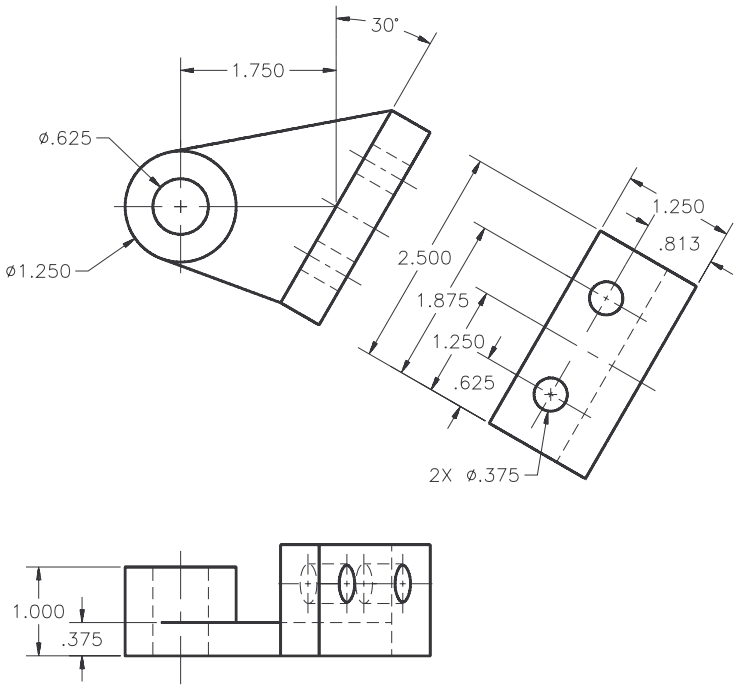

Figure ME27-1

Shaft Support

Complete the front, top, and auxiliary view of the shaft support shown in Figure ME27-1. Do not include dimensions in your drawing. When completed, ***Save*** the drawing and assign the name **CH27EX1-M.**

2.

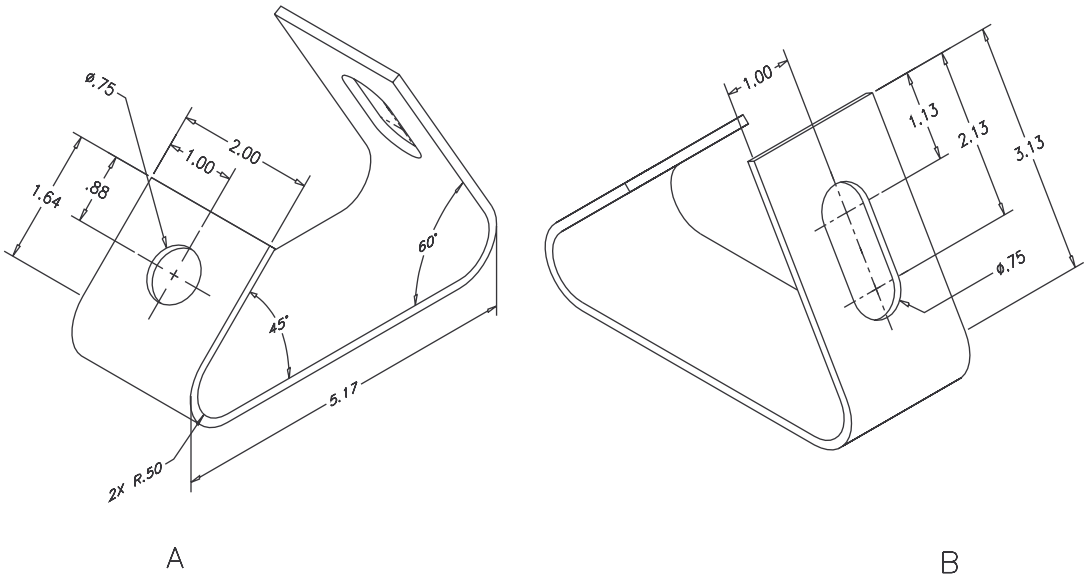

Figure ME27-2

Mounting Bracket

Complete the front view and two primary auxiliary views of the mounting bracket shown in Figure ME27-2 views A and B. The thickness of the part is **.125.** Do not include dimensions in your drawing. ***Save*** the drawing as **CH27EX2-M.**

Copyright 2000 The McGraw-Hill Companies. All rights reserved.

3.

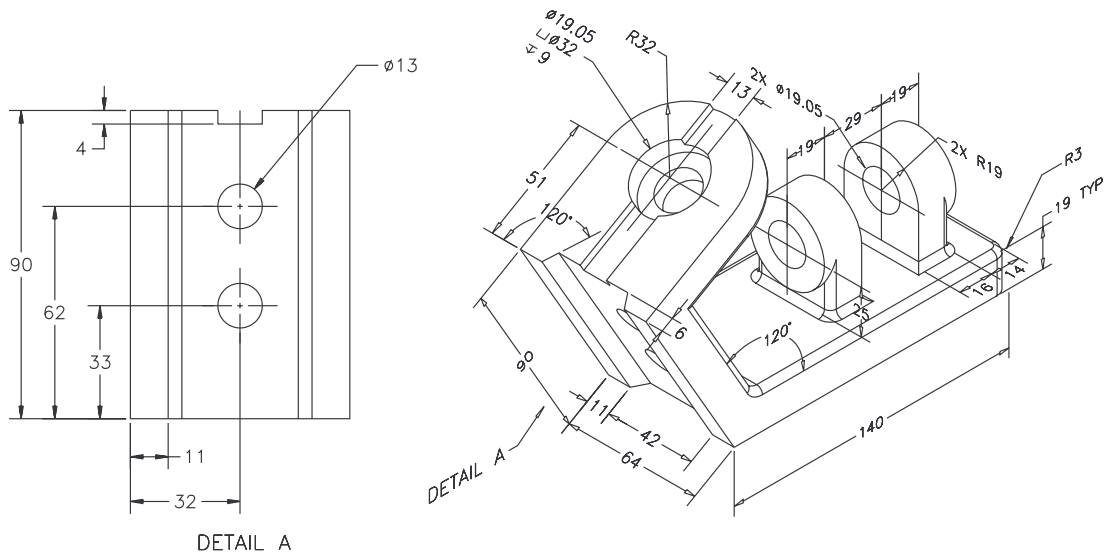

Figure ME27-3

Control Bracket

Draw a front view and two partial auxiliary views of the control bracket shown in Figure ME27-3. Do not include dimensions in your drawing. ***Save*** the drawing as **CH27EX3-M.**

4.

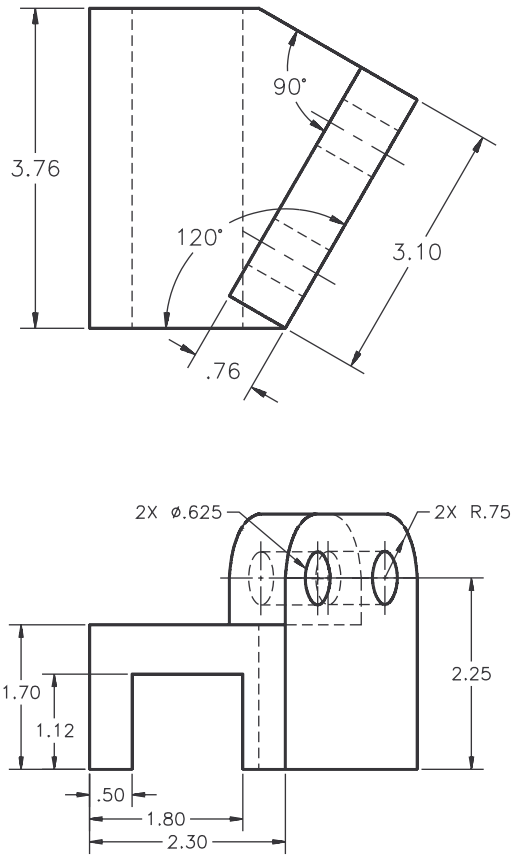

Figure ME27-4

Stop Plate

Complete the top and front views of the stop plate shown in Figure ME27-4. Add the necessary partial auxiliary view of the angled surface. Do not include dimensions in your drawing. ***Save*** the drawing as **CH27EX4-M.**

Copyright 2000 The McGraw-Hill Companies. All rights reserved.