whi02172_ch03.qxd 25/10/02 6:43 PM Page 134 Sahuja 79:PQ240:whi02172_combined:PQ240-03:whi02172_ch03_Repro:

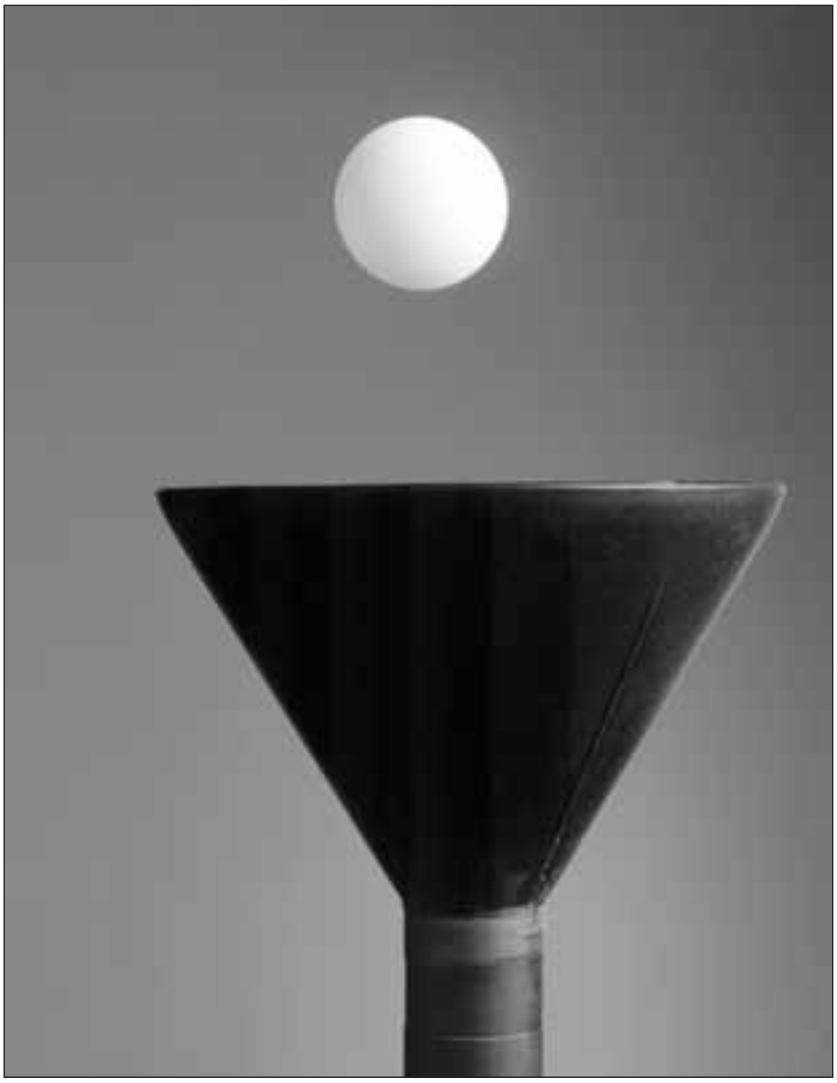

Table tennis ball suspended by an air jet. The control volume momentum principle, studied in this chapter, requires a force to change the direction of a flow. The jet flow - deflects around the ball, and the force is the ball's weight. *(Courtesy of Paul Silverman/Fundamental Photographs)*

whi02172_ch03.qxd 25/10/02 6:43 PM Page 135 Sahuja 79:PQ240:whi02172_combined:PQ240-03:whi02172_ch03_Repro:

Chapter 3
Integral Relations for a Control Volume

Motivation. In analyzing fluid motion, we might take one of two paths: (1) seeking to describe the detailed flow pattern at every point (x, y, z) in the field or (2) working with a finite region, making a balance of flow in versus flow out, and determining gross flow effects such as the force or torque on a body or the total energy exchange. The second is the "control volume" method and is the subject of this chapter. The first is the "differential" approach and is developed in Chap. 4.

We first develop the concept of the control volume, in nearly the same manner as one does in a thermodynamics course, and we find the rate of change of an arbitrary gross fluid property, a result called the *Reynolds transport theorem*. We then apply this theorem, in sequence, to mass, linear momentum, angular momentum, and energy, thus deriving the four basic control volume relations of fluid mechanics. There are many applications, of course. The chapter then ends with a special case of frictionless, shaft-work-free momentum and energy: the *Bernoulli equation*. The Bernoulli equation is a wonderful, historic relation, but it is extremely restrictive and should always be viewed with skepticism and care in applying it to a real (viscous) fluid motion.

3.1 Basic Physical Laws of Fluid Mechanics

It is time now to really get serious about flow problems. The fluid statics applications of Chap. 2 were more like fun than work, at least in this writer's opinion. Statics problems basically require only the density of the fluid and knowledge of the position of the free surface, but most flow problems require the analysis of an arbitrary state of variable fluid motion defined by the geometry, the boundary conditions, and the laws of mechanics. This chapter and the next two outline the three basic approaches to the analysis of arbitrary flow problems:

1. Control volume, or large-scale, analysis (Chap. 3).
2. Differential, or small-scale, analysis (Chap. 4).
3. Experimental, or dimensional, analysis (Chap. 5).

whi02172_ch03.qxd 25/10/02 6:43 PM Page 136 Sahuja 79:PQ240:whi02172_combined:PQ240-03:whi02172_ch03_Repro:

The three approaches are roughly equal in importance. Control volume analysis, the present topic, is accurate for any flow distribution but is often based on average or "one-dimensional" property values at the boundaries. It always gives useful "engineering" estimates. In principle, the differential equation approach of Chap. 4 can be applied to any problem. Only a few problems, such as straight pipe flow, yield to exact analytical solutions. But the differential equations can be modeled numerically, and the flourishing field of computational fluid dynamics (CFD)[8] can now be used to give good estimates for almost any geometry. Finally, the dimensional analysis of Chap. 5 applies to any problem, whether analytical, numerical, or experimental. It is particularly useful to reduce the cost of experimentation. Differential analysis began with Euler and Lagrange in the eighteenth century, and dimensional analysis was pioneered by Lord Rayleigh in the late nineteenth century. The control volume, although proposed by Euler and used again by Osborne Reynolds in the late nineteenth century, was not developed as a general analytical tool until the 1940s.

Systems versus Control Volumes

All the laws of mechanics are written for a *system,* which is defined as an arbitrary quantity of mass of fixed identity. Everything external to this system is denoted by the term *surroundings,* and the system is separated from its surroundings by its *boundaries*. The laws of mechanics then state what happens when there is an interaction between the system and its surroundings.

First, the system is a fixed quantity of mass, denoted by m. Thus the mass of the system is conserved and does not change.[1] This is a law of mechanics and has a very simple mathematical form, called *conservation of mass:*

$$m_{\text{syst}} = \text{const}$$

or

$$\frac{dm}{dt} = 0 \tag{3.1}$$

This is so obvious in solid mechanics problems that we often forget about it. In fluid mechanics, we must pay a lot of attention to mass conservation, and it takes a little analysis to make it hold.

Second, if the surroundings exert a net force $\mathbf{F}$ on the system, Newton's second law states that the mass in the system will begin to accelerate:[2]

$$\mathbf{F} = m\mathbf{a} = m\frac{d\mathbf{V}}{dt} = \frac{d}{dt}(m\mathbf{V}) \tag{3.2}$$

In Eq. (2.12) we saw this relation applied to a differential element of viscous incompressible fluid. In fluid mechanics Newton's second law is called the linear momentum relation. Note that it is a vector law that implies the three scalar equations $F_x = ma_x$, $F_y = ma_y$, and $F_z = ma_z$.

Third, if the surroundings exert a net moment $\mathbf{M}$ about the center of mass of the system, there will be a rotation effect

$$\mathbf{M} = \frac{d\mathbf{H}}{dt} \tag{3.3}$$

[1]We are neglecting nuclear reactions, where mass can be changed to energy.

[2]We are neglecting relativistic effects, where Newton's law must be modified.

whi02172_ch03.qxd 25/10/02 6:43 PM Page 137 Sahuja 79:PQ240:whi02172_combined:PQ240-03:whi02172_ch03_Repro:

where $\mathbf{H} = \Sigma(\mathbf{r} \times \mathbf{V})\delta m$ is the angular momentum of the system about its center of mass. Here we call Eq. (3.3) the angular momentum relation. Note that it is also a vector equation implying three scalar equations such as $M_x = dH_x/dt$.

For an arbitrary mass and arbitrary moment, **H** is quite complicated and contains nine terms (see, for example, Ref. 1). In elementary dynamics we commonly treat only a rigid body rotating about a fixed x axis, for which Eq. (3.3) reduces to

$$M_x = I_x \frac{d}{dt}(\omega_x) \tag{3.4}$$

where ω_x is the angular velocity of the body and I_x is its mass moment of inertia about the x axis. Unfortunately, fluid systems are not rigid and rarely reduce to such a simple relation, as we shall see in Sec. 3.5.

Fourth, if heat δQ is added to the system or work δW is done by the system, the system energy dE must change according to the energy relation, or first law of thermodynamics:

$$\delta Q - \delta W = dE$$

or

$$\dot{Q} - \dot{W} = \frac{dE}{dt} \tag{3.5}$$

Like mass conservation, Eq. (3.1), this is a scalar relation having only a single component.

Finally, the second law of thermodynamics relates entropy change dS to heat added dQ and absolute temperature T:

$$dS \geq \frac{\delta Q}{T} \tag{3.6}$$

This is valid for a system and can be written in control volume form, but there are almost no practical applications in fluid mechanics except to analyze flow loss details (see Sec. 9.5).

All these laws involve thermodynamic properties, and thus we must supplement them with state relations $p = p(\rho, T)$ and $e = e(\rho, T)$ for the particular fluid being studied, as in Sec. 1.6. Although thermodynamics is not the main topic of this book, it is very important to the general study of fluid mechanics. Thermodynamics is crucial to compressible flow, Chap. 9. The student should review the first law and the state relations, as discussed in Refs. 6 and 7.

The purpose of this chapter is to put our four basic laws into the control volume form suitable for arbitrary regions in a flow:

1. Conservation of mass (Sec. 3.3).
2. The linear momentum relation (Sec. 3.4).
3. The angular momentum relation (Sec. 3.5).
4. The energy equation (Sec. 3.6).

Wherever necessary to complete the analysis we also introduce a state relation such as the perfect-gas law.

Equations (3.1) to (3.6) apply to either fluid or solid systems. They are ideal for solid mechanics, where we follow the same system forever because it represents the

whi02172_ch03.qxd 25/10/02 6:43 PM Page 138 Sahuja 79:PQ240:whi02172_combined:PQ240-03:whi02172_ch03_Repro:

product we are designing and building. For example, we follow a beam as it deflects under load. We follow a piston as it oscillates. We follow a rocket system all the way to Mars.

But fluid systems do not demand this concentrated attention. It is rare that we wish to follow the ultimate path of a specific particle of fluid. Instead it is likely that the fluid forms the environment whose effect on our product we wish to know. For the three examples just cited, we wish to know the wind loads on the beam, the fluid pressures on the piston, and the drag and lift loads on the rocket. This requires that the basic laws be rewritten to apply to a specific *region* in the neighborhood of our product. In other words, where the fluid particles in the wind go after they leave the beam is of little interest to a beam designer. The user's point of view underlies the need for the control volume analysis of this chapter.

In analyzing a control volume, we convert the system laws to apply to a specific region, which the system may occupy for only an instant. The system passes on, and other systems come along, but no matter. The basic laws are reformulated to apply to this local region called a control volume. All we need to know is the flow field in this region, and often simple assumptions will be accurate enough (such as uniform inlet and/or outlet flows). The flow conditions away from the control volume are then irrelevant. The technique for making such localized analyses is the subject of this chapter.

Volume and Mass Rate of Flow

All the analyses in this chapter involve evaluation of the volume flow Q or mass flow m passing through a surface (imaginary) defined in the flow.

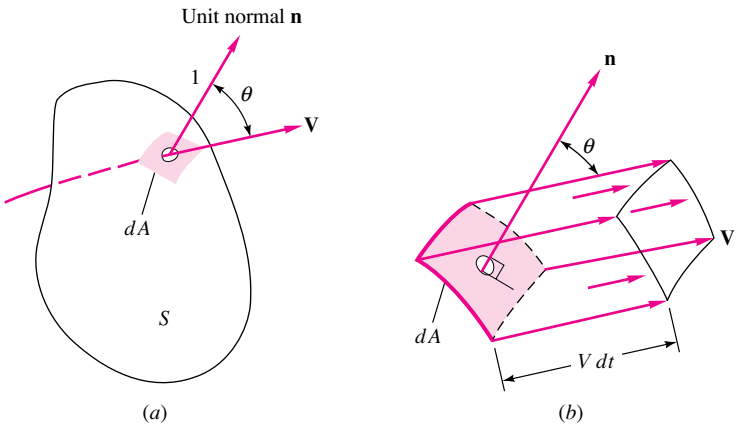

Suppose that the surface S in Fig. 3.1*a* is a sort of (imaginary) wire mesh through which the fluid passes without resistance. How much volume of fluid passes through S in unit time? If, typically, $\mathbf{V}$ varies with position, we must integrate over the elemental surface dA in Fig. 3.1*a*. Also, typically $\mathbf{V}$ may pass through dA at an angle θ off the normal. Let $\mathbf{n}$ be defined as the unit vector normal to dA. Then the amount of fluid swept through dA in time dt is the volume of the slanted parallelepiped in Fig. 3.1*b*:

$$d\mathcal{V} = V\,dt\,dA\cos\theta = (\mathbf{V}\cdot\mathbf{n})\,dA\,dt$$

Fig. 3.1 Volume rate of flow through an arbitrary surface: (*a*) an elemental area dA on the surface; (*b*) the incremental volume swept through dA equals $V\,dt\,dA\cos\theta$.

whi02172_ch03.qxd 25/10/02 6:43 PM Page 139 Sahuja 79:PQ240:whi02172_combined:PQ240-03:whi02172_ch03_Repro:

The integral of $d\mathcal{V}/dt$ is the total volume rate of flow Q through the surface S:

$$Q = \int_s (\mathbf{V} \cdot \mathbf{n})\, dA = \int_s V_n\, dA \tag{3.7}$$

We could replace $\mathbf{V} \cdot \mathbf{n}$ by its equivalent, V_n, the component of $\mathbf{V}$ normal to dA, but the use of the dot product allows Q to have a sign to distinguish between inflow and outflow. By convention throughout this book we consider $\mathbf{n}$ to be the *outward* normal unit vector. Therefore $\mathbf{V} \cdot \mathbf{n}$ denotes outflow if it is positive and inflow if negative. This will be an extremely useful housekeeping device when we are computing volume and mass flow in the basic control volume relations.

Volume flow can be multiplied by density to obtain the mass flow $\dot{m}$. If density varies over the surface, it must be part of the surface integral:

$$\dot{m} = \int_s \rho(\mathbf{V} \cdot \mathbf{n})\, dA = \int_s \rho V_n\, dA$$

If density and velocity are constant over the surface S, a simple expression results:

One-dimensional approximation: $\dot{m} = \rho Q = \rho A V$

3.2 The Reynolds Transport Theorem

To convert a system analysis to a control volume analysis, we must convert our mathematics to apply to a specific region rather than to individual masses. This conversion, called the *Reynolds transport theorem*, can be applied to all the basic laws. Examining the basic laws (3.1) to (3.3) and (3.5), we see that they are all concerned with the time derivative of fluid properties m, $\mathbf{V}$, $\mathbf{H}$, and E. Therefore what we need is to relate the time derivative of a system property to the rate of change of that property within a certain region.

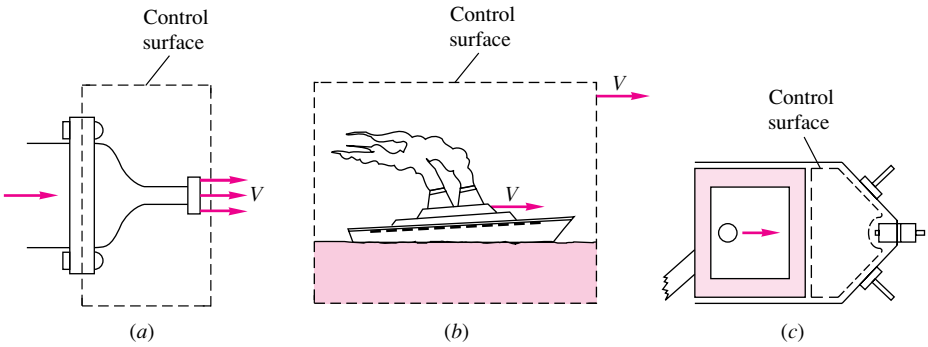

The desired conversion formula differs slightly according to whether the control volume is fixed, moving, or deformable. Figure 3.2 illustrates these three cases. The fixed control volume in Fig. 3.2*a* encloses a stationary region of interest to a nozzle designer. The control surface is an abstract concept and does not hinder the flow in any way. It slices through the jet leaving the nozzle, encloses the surrounding atmosphere, and slices through the flange bolts and the fluid within the nozzle. This particular control volume exposes the stresses in the flange bolts,

Fig. 3.2 Fixed, moving, and deformable control volumes: (*a*) fixed control volume for nozzle stress analysis; (*b*) control volume moving at ship speed for drag force analysis; (*c*) control volume deforming within cylinder for transient pressure variation analysis.

whi02172_ch03.qxd 25/10/02 6:43 PM Page 140 Sahuja 79:PQ240:whi02172_combined:PQ240-03:whi02172_ch03_Repro:

which contribute to applied forces in the momentum analysis. In this sense the control volume resembles the *free-body* concept, which is applied to systems in solid mechanics analyses.

Figure 3.2*b* illustrates a moving control volume. Here the ship is of interest, not the ocean, so that the control surface chases the ship at ship speed V. The control volume is of fixed volume, but the relative motion between water and ship must be considered. If V is constant, this relative motion is a steady flow pattern, which simplifies the analysis.[3] If V is variable, the relative motion is unsteady, so that the computed results are time-variable and certain terms enter the momentum analysis to reflect the noninertial (accelerating) frame of reference.

Figure 3.2*c* shows a deforming control volume. Varying relative motion at the boundaries becomes a factor, and the rate of change of shape of the control volume enters the analysis. We begin by deriving the fixed control volume case, and we consider the other cases as advanced topics.

One-Dimensional Fixed Control Volume

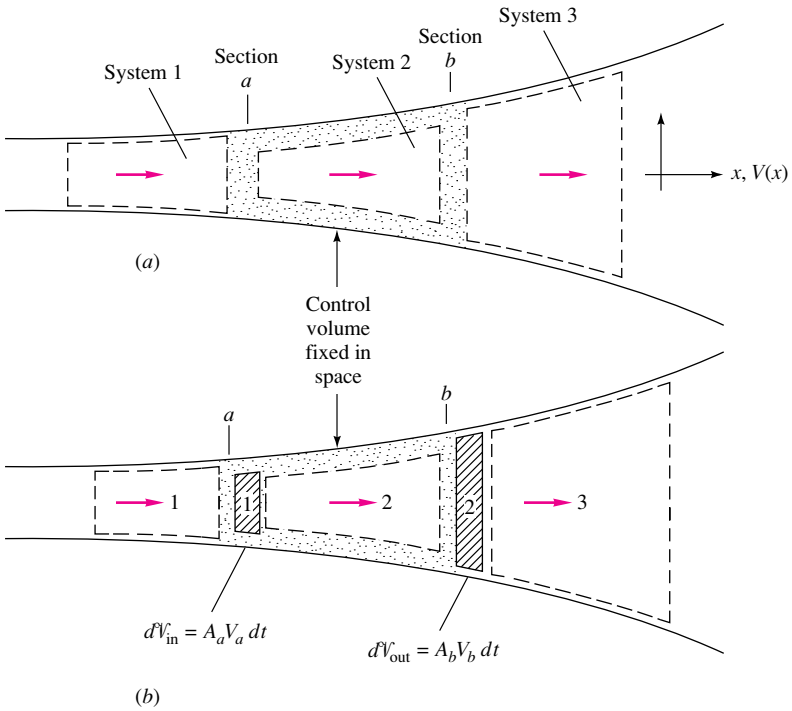

As a simple first example, consider a duct or streamtube with a nearly one-dimensional flow $V = V(x)$, as shown in Fig. 3.3. The selected control volume is the duct region between section a and section b, which happens to be filled exactly by system 2 at a

Fig. 3.3 Example of inflow and outflow as three systems pass through a control volume: (*a*) System 2 fills the control volume at time t; (*b*) at time $t + dt$ system 2 begins to leave and system 1 enters.

[3]A *wind tunnel* uses a fixed model to simulate flow over a body moving through a fluid. A *tow tank* uses a moving model to simulate the same situation.

whi02172_ch03.qxd 25/10/02 6:43 PM Page 141 Sahuja 79:PQ240:whi02172_combined:PQ240-03:whi02172_ch03_Repro:

particular instant t. At time $t + dt$, system 2 has begun to move out, and a sliver of system 1 has entered from the left. The shaded areas show an outflow sliver of volume $A_bV_b\,dt$ and an inflow volume $A_aV_a\,dt$.

Now let B be any property of the fluid (energy, momentum, or the like), and let $\beta = dB/dm$ be the *intensive* value or the amount of B per unit mass in any small portion of the fluid. The total amount of B in the control volume is thus

$$B_{\text{CV}} = \int_{\text{CV}} \beta\rho\, d\mathcal{V} \qquad \beta = \frac{dB}{dm} \tag{3.8}$$

where $\rho\, d\mathcal{V}$ is a differential mass of the fluid. We want to relate the rate of change of B_{CV} to the rate of change of the amount of B in system 2 that happens to coincide with the control volume at time t. The time derivative of B_{CV} is defined by the calculus limit

$$\begin{aligned}\frac{d}{dt}(B_{\text{CV}}) &= \frac{1}{dt}B_{\text{CV}}(t + dt) - \frac{1}{dt}B_{\text{CV}}(t)\\ &= \frac{1}{dt}\left[B_2(t + dt) - (\beta\rho\, d\mathcal{V})_{\text{out}} + (\beta\rho\, d\mathcal{V})_{\text{in}}\right] - \frac{1}{dt}\left[B_2(t)\right]\\ &= \frac{1}{dt}\left[B_2(t + dt) - B_2(t)\right] - (\beta\rho AV)_{\text{out}} + (\beta\rho AV)_{\text{in}}\end{aligned}$$

The first term on the right is the rate of change of B within system 2 at the instant it occupies the control volume. By rearranging the last line of the above equation and applying Eq. (3.8), we have the desired conversion formula relating changes in any property B of a local system to one-dimensional computations concerning a fixed control volume that instantaneously encloses the system.

$$\frac{d}{dt}(B_{\text{syst}}) = \frac{d}{dt}\left(\int_{\text{CV}} \beta\rho\, d\mathcal{V}\right) + (\beta\rho AV)_{\text{out}} - (\beta\rho AV)_{\text{in}} \tag{3.9}$$

This is the one-dimensional Reynolds transport theorem for a fixed volume. The three terms on the right-hand side are, respectively,

1. The rate of change of B within the control volume.
2. The flux of B passing out of the control surface.
3. The flux of B passing into the control surface.

If the flow pattern is steady, the first term vanishes. Equation (3.9) can readily be generalized to an arbitrary flow pattern, as follows.

Arbitrary Fixed Control Volume

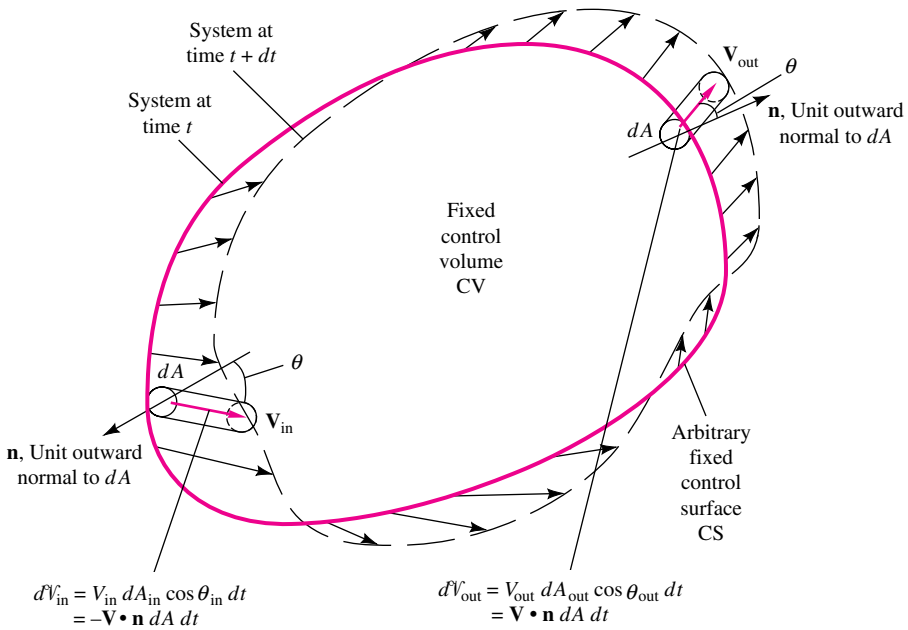

Fig. 3.4 Generalization of Fig. 3.3 to an arbitrary control volume with an arbitrary flow pattern.

Figure 3.4 shows a generalized fixed control volume with an arbitrary flow pattern passing through. The only additional complication is that there are variable slivers of inflow and outflow of fluid all about the control surface. In general, each differential area dA of surface will have a different velocity $\mathbf{V}$ making a different angle θ with the local normal to dA. Some elemental areas will have inflow volume $(VA\cos\theta)_{\text{in}}\,dt$, and others will have outflow volume $(VA\cos\theta)_{\text{out}}\,dt$, as seen in Fig. 3.4. Some surfaces might correspond to streamlines ($\theta = 90°$) or solid walls ($\mathbf{V} = 0$) with neither

whi02172_ch03.qxd 25/10/02 6:43 PM Page 142 Sahuja 79:PQ240:whi02172_combined:PQ240-03:whi02172_ch03_Repro:

inflow nor outflow. Equation (3.9) generalizes to

$$\boxed{\frac{d}{dt}(B_{syst}) = \frac{d}{dt}\left(\int_{CV} \beta\rho\, d\mathcal{V}\right) + \int_{CS} \beta\rho V \cos\theta\, dA_{out} - \int_{CS} \beta\rho V \cos\theta\, dA_{in}} \quad (3.10)$$

This is the Reynolds transport theorem for an arbitrary fixed control volume. By letting the property B be mass, momentum, angular momentum, or energy, we can rewrite all the basic laws in control volume form. Note that all three of the control volume integrals are concerned with the intensive property β. Since the control volume is fixed in space, the elemental volumes $d\mathcal{V}$ do not vary with time, so that the time derivative of the volume integral vanishes unless either β or ρ varies with time (unsteady flow).

Equation (3.10) expresses the basic formula that a system derivative equals the rate of change of B within the control volume plus the flux of B out of the control surface minus the flux of B into the control surface. The quantity B (or β) may be any vector or scalar property of the fluid. Two alternate forms are possible for the flux terms. First we may notice that $V \cos\theta$ is the component of V normal to the area element of the control surface. Thus we can write

$$\text{Flux terms} = \int_{CS} \beta\rho V_n\, dA_{out} - \int_{CS} \beta\rho V_n\, dA_{in} = \int_{CS} \beta\, d\dot{m}_{out} - \int_{CS} \beta\, d\dot{m}_{in} \quad (3.11a)$$

where $d\dot{m} = \rho V_n\, dA$ is the differential mass flux through the surface. Form (3.11a) helps us visualize what is being calculated.

whi02172_ch03.qxd 25/10/02 6:43 PM Page 143 Sahuja 79:PQ240:whi02172_combined:PQ240-03:whi02172_ch03_Repro:

A second, alternative form offers elegance and compactness as advantages. If **n** is defined as the *outward* normal unit vector everywhere on the control surface, then $\mathbf{V} \cdot \mathbf{n} = V_n$ for outflow and $\mathbf{V} \cdot \mathbf{n} = -V_n$ for inflow. Therefore the flux terms can be represented by a single integral involving $\mathbf{V} \cdot \mathbf{n}$ that accounts for both positive outflow and negative inflow:

$$\text{Flux terms} = \int_{CS} \beta\rho(\mathbf{V} \cdot \mathbf{n})\, dA \tag{3.11b}$$

The compact form of the Reynolds transport theorem is thus

$$\boxed{\frac{d}{dt}(B_{\text{syst}}) = \frac{d}{dt}\left(\int_{CV} \beta\rho\, d\mathcal{V}\right) + \int_{CS} \beta\rho(\mathbf{V} \cdot \mathbf{n})\, dA} \tag{3.12}$$

This is beautiful but only occasionally useful, when the coordinate system is ideally suited to the control volume selected. Otherwise the computations are easier when the flux of B out is added and the flux of B in is subtracted, according to (3.10) or (3.11*a*).

The time derivative term can be written in the equivalent form

$$\frac{d}{dt}\left(\int_{CV} \beta\rho\, d\mathcal{V}\right) = \int_{CV} \frac{\partial}{\partial t}(\beta\rho)\, d\mathcal{V} \tag{3.13}$$

for the fixed control volume since the volume elements do not vary.

Control Volume Moving at Constant Velocity

If the control volume is moving uniformly at velocity $\mathbf{V}_s$, as in Fig. 3.2*b*, an observer fixed to the control volume will see a relative velocity $\mathbf{V}_r$ of fluid crossing the control surface, defined by

$$\mathbf{V}_r = \mathbf{V} - \mathbf{V}_s \tag{3.14}$$

where **V** is the fluid velocity relative to the same coordinate system in which the control volume motion $\mathbf{V}_s$ is observed. Note that Eq. (3.14) is a vector subtraction. The flux terms will be proportional to $\mathbf{V}_r$, but the volume integral of Eq. (3.12) is unchanged because the control volume moves as a fixed shape without deforming. The Reynolds transport theorem for this case of a uniformly moving control volume is

$$\frac{d}{dt}(B_{\text{syst}}) = \frac{d}{dt}\left(\int_{CV} \beta\rho\, d\mathcal{V}\right) + \int_{CS} \beta\rho(\mathbf{V}_r \cdot \mathbf{n})\, dA \tag{3.15}$$

which reduces to Eq. (3.12) if $\mathbf{V}_s \equiv 0$.

Control Volume of Constant Shape but Variable Velocity[4]

If the control volume moves with a velocity $\mathbf{V}_s(t)$ that retains its shape, then the volume elements do not change with time, but the boundary relative velocity $\mathbf{V}_r = \mathbf{V}(\mathbf{r}, t) - \mathbf{V}_s(t)$ becomes a somewhat more complicated function. Equation (3.15) is unchanged in form, but the area integral may be more laborious to evaluate.

[4]This section may be omitted without loss of continuity.

whi02172_ch03.qxd 25/10/02 6:43 PM Page 144 Sahuja 79:PQ240:whi02172_combined:PQ240-03:whi02172_ch03_Repro:

Arbitrarily Moving and Deformable Control Volume[5]

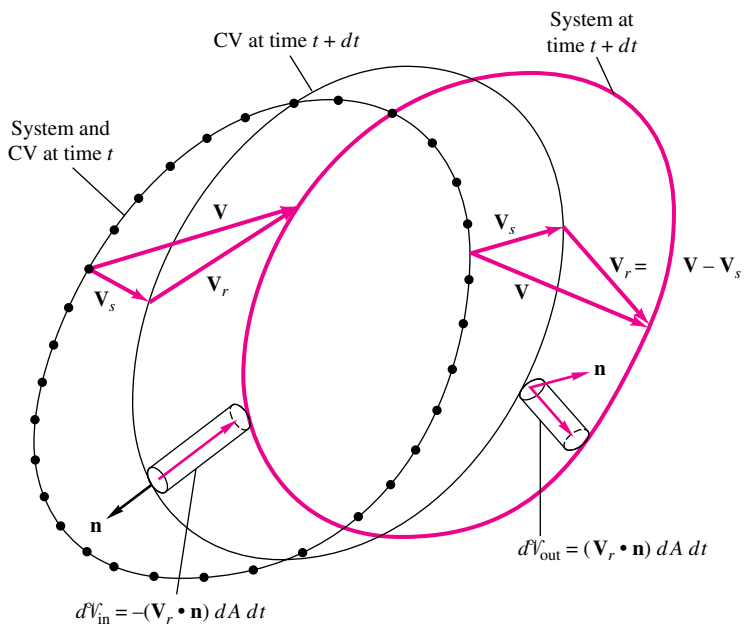

The most general situation is when the control volume is both moving and deforming arbitrarily, as illustrated in Fig. 3.5. The flux of volume across the control surface is again proportional to the relative normal velocity component $\mathbf{V}_r \cdot \mathbf{n}$, as in Eq. (3.15). However, since the control surface has a deformation, its velocity $\mathbf{V}_s = \mathbf{V}_s(\mathbf{r}, t)$, so that the relative velocity $\mathbf{V}_r = \mathbf{V}(\mathbf{r}, t) - \mathbf{V}_s(\mathbf{r}, t)$ is or can be a complicated function, even though the flux integral is the same as in Eq. (3.15). Meanwhile, the volume integral in Eq. (3.15) must allow the volume elements to distort with time. Thus the time derivative must be applied *after* integration. For the deforming control volume, then, the transport theorem takes the form

$$\boxed{\frac{d}{dt}(B_{\text{syst}}) = \frac{d}{dt}\left(\int_{\text{CV}} \beta\rho \, d\mathcal{V}\right) + \int_{\text{CS}} \beta\rho(\mathbf{V}_r \cdot \mathbf{n}) \, dA} \tag{3.16}$$

This is the most general case, which we can compare with the equivalent form for a fixed control volume:

$$\frac{d}{dt}(B_{\text{syst}}) = \int_{\text{CV}} \frac{\partial}{\partial t}(\beta\rho) \, d\mathcal{V} + \int_{\text{CS}} \beta\rho(\mathbf{V} \cdot \mathbf{n}) \, dA \tag{3.17}$$

The moving and deforming control volume, Eq. (3.16), contains only two complications: (1) The time derivative of the first integral on the right must be taken outside, and (2) the second integral involves the *relative* velocity $\mathbf{V}_r$ between the fluid system and the control surface. These differences and mathematical subtleties are best shown by examples.

Fig. 3.5 Relative velocity effects between a system and a control volume when both move and deform. The system boundaries move at velocity $\mathbf{V}$, and the control surface moves at velocity $\mathbf{V}_s$.

[5]This section may be omitted without loss of continuity.

whi02172_ch03.qxd 25/10/02 6:43 PM Page 145 Sahuja 79:PQ240:whi02172_combined:PQ240-03:whi02172_ch03_Repro:

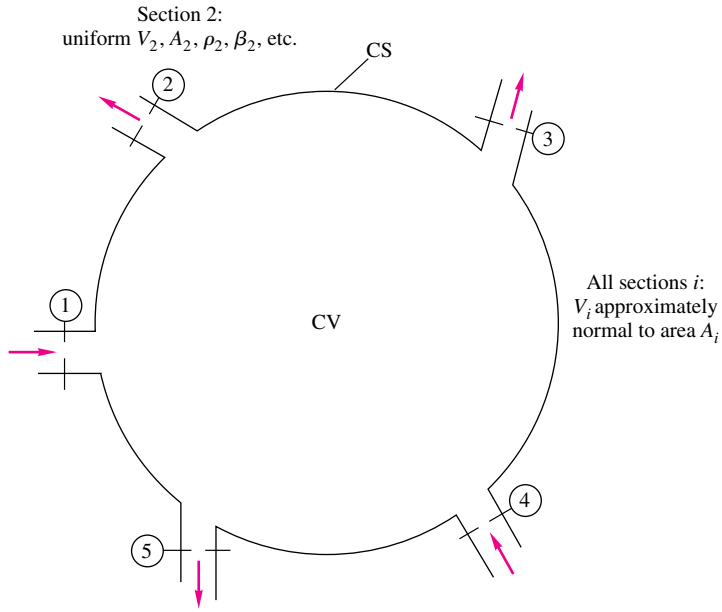

Fig. 3.6 A control volume with simplified one-dimensional inlets and exits.

One-Dimensional Flux Term Approximations

In many situations, the flow crosses the boundaries of the control surface only at simplified inlets and exits that are approximately *one-dimensional;* that is, flow properties are nearly uniform over the cross section. For a fixed control volume, the surface integral in Eq. (3.12) reduces to a sum of positive (outlet) and negative (inlet) product terms for each cross section:

$$\frac{d}{dt}(B_{\text{syst}}) = \frac{d}{dt}\left(\int_{\text{CV}} \beta\, dm\right) + \sum_{\text{outlets}} \beta_i \dot{m}_i\,|_{\text{out}} - \sum_{\text{inlets}} \beta_i \dot{m}_i\,|_{\text{in}} \quad \text{where } \dot{m}_i = \rho_i A_i V_i \tag{3.18}$$

To the writer, this is an attractive way to set up a control volume analysis without using the dot product notation. An example of multiple one-dimensional fluxes is shown in Fig. 3.6. There are inlet flows at sections 1 and 4 and outflows at sections 2, 3, and 5. Equation (3.18) becomes

$$\begin{aligned}\frac{d}{dt}(B_{\text{syst}}) = \frac{d}{dt}\left(\int_{\text{CV}} \beta\, dm\right) &+ \beta_2(\rho AV)_2 + \beta_3(\rho AV)_3 + \beta_5(\rho AV)_5 \\ &- \beta_1(\rho AV)_1 - \beta_5(\rho AV)_5\end{aligned} \tag{3.19}$$

with no contribution from any other portion of the control surface because there is no flow across the boundary.

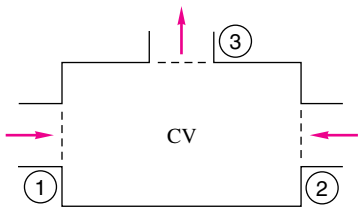

E3.1

EXAMPLE 3.1

A fixed control volume has three one-dimensional boundary sections, as shown in Fig. E3.1. The flow within the control volume is steady. The flow properties at each section are tabulated below. Find the rate of change of energy of the system that occupies the control volume at this instant.

whi02172_ch03.qxd 25/10/02 6:43 PM Page 146 Sahuja 79:PQ240:whi02172_combined:PQ240-03:whi02172_ch03_Repro:

Section	Type	ρ, kg/m^3	V, m/s	A, m^2	e, J/kg
1	Inlet	800	5.0	2.0	300
2	Inlet	800	8.0	3.0	100
3	Outlet	800	17.0	2.0	150

Solution

- *System sketch:* Figure E3.1 shows two inlet flows, 1 and 2, and a single outlet flow, 3.
- *Assumptions:* Steady flow, fixed control volume, one-dimensional inlet and exit flows.
- *Approach:* Apply Eq. (3.17) with *energy* as the property, where $B = E$ and $\beta = dE/dm = e$. Use the one-dimensional flux approximation and then insert the data from the table.
- *Solution steps:* Outlet 3 contributes a positive term, and inlets 1 and 2 are negative. The appropriate form of Eq. (3.12) is

$$\left(\frac{dE}{dt}\right)_{\text{syst}} = \cancel{\frac{d}{dt}\left(\int_{\text{CV}} e\,\rho\,d\upsilon\right)} + e_3\,\dot{m}_3 - e_1\,\dot{m}_1 - e_2\,\dot{m}_2$$

Since the flow is steady, the time-derivative volume integral term is zero. Introducing $(\rho AV)_i$ as the mass flow grouping, we obtain

$$\left(\frac{dE}{dt}\right)_{\text{syst}} = -e_1\rho_1A_1V_1 - e_2\rho_2A_2V_2 + e_3\rho_3A_3V_3$$

Introducing the numerical values from the table, we have

$$\begin{aligned}\left(\frac{dE}{dt}\right)_{\text{syst}} &= -(300\text{ J/kg})(800\text{ kg/m}^3)(2\text{ m}^2)(5\text{ m/s}) - 100(800)(3)(8) + 150(800)(2)(17)\\ &= (-2{,}400{,}000 - 1{,}920{,}000 + 4{,}080{,}000)\text{ J/s}\\ &= -240{,}000\text{ J/s} = -0.24\text{ MJ/s}\end{aligned}$$

Ans.

Thus the system is losing energy at the rate of 0.24 MJ/s = 0.24 MW. Since we have accounted for all fluid energy crossing the boundary, we conclude from the first law that there must be heat loss through the control surface, or the system must be doing work on the environment through some device not shown. Notice that the use of SI units leads to a consistent result in joules per second without any conversion factors. We promised in Chap. 1 that this would be the case.

- *Comments:* This problem involves energy, but suppose we check the balance of mass also. Then B = mass m, and $B = dm/dm$ = unity. Again the volume integral vanishes for steady flow, and Eq. (3.17) reduces to

$$\begin{aligned}\left(\frac{dm}{dt}\right)_{\text{syst}} &= \int_{\text{CS}} \rho(\mathbf{V}\cdot\mathbf{n})\,dA = -\rho_1A_1V_1 - \rho_2A_2V_2 + \rho_3A_3V_3\\ &= -(800\text{ kg/m}^3)(2\text{ m}^2)(5\text{ m/s}) - 800(3)(8) + 800(17)(2)\\ &= (-8000 - 19{,}200 + 27{,}200)\text{ kg/s} = 0\text{ kg/s}\end{aligned}$$

Thus the system mass does not change, which correctly expresses the law of conservation of system mass, Eq. (3.1).

whi02172_ch03.qxd 25/10/02 6:43 PM Page 147 Sahuja 79:PQ240:whi02172_combined:PQ240-03:whi02172_ch03_Repro:

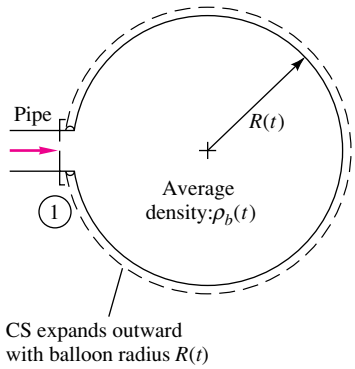

E3.2

EXAMPLE 3.2

The balloon in Fig. E3.2 is being filled through section 1, where the area is A_1, velocity is V_1, and fluid density is ρ_1. The average density within the balloon is $\rho_b(t)$. Find an expression for the rate of change of system mass within the balloon at this instant.

Solution

- *System sketch:* Figure E3.2 shows one inlet, no exits. The control volume and system expand together, hence the relative velocity $V_r = 0$ on the balloon surface.
- *Assumptions:* Unsteady flow (the control volume mass increases), deformable control surface, one-dimensional inlet conditions.
- *Approach:* Apply Eq. (3.16) with $V_r = 0$ on the balloon surface and $V_r = V_1$ at the inlet.
- *Solution steps:* The property being studied is *mass*, $B = m$ and $\beta = dm/dm =$ unity. Apply Eq. (3.16). The volume integral is evaluated based on average density ρ_b, and the surface integral term is negative (for an inlet):

$$\left(\frac{dm}{dt}\right)_{\text{syst}} = \frac{d}{dt}\left(\int_{\text{CV}} \rho\, d\mathcal{V}\right) + \int_{\text{CS}} \rho(\mathbf{V}_r \cdot \mathbf{n})dA = \frac{d}{dt}\left(\rho_b \frac{4\pi}{3} R^3\right) - \rho_1 A_1 V_1 \qquad \textit{Ans.}$$

- *Comments:* The relation given is the answer to the question that was asked. Actually, by the conservation law for mass, Eq. (3.1), $(dm/dt)_{\text{syst}} = 0$, and the answer could be rewritten as

$$\frac{d}{dt}(\rho_b R^3) = \frac{3}{4\pi}\rho_1 A_1 V_1$$

This is a first-order ordinary differential equation relating gas density and balloon radius. It could form part of an engineering analysis of balloon inflation. It cannot be solved without further use of mechanics and thermodynamics to relate the four unknowns ρ_b, ρ_1, V_1, and R. The pressure and temperature and the elastic properties of the balloon would also have to be brought into the analysis.

For advanced study, many more details of the analysis of deformable control volumes can be found in Hansen [4] and Potter et al. [5].

3.3 Conservation of Mass

The Reynolds transport theorem, Eq. (3.16) or (3.17), establishes a relation between system rates of change and control volume surface and volume integrals. But system derivatives are related to the basic laws of mechanics, Eqs. (3.1) to (3.5). Eliminating system derivatives between the two gives the control volume, or *integral,* forms of the laws of mechanics of fluids. The dummy variable B becomes, respectively, mass, linear momentum, angular momentum, and energy.

For conservation of mass, as discussed in Examples 3.1 and 3.2, $B = m$ and $\beta = dm/dm = 1$. Equation (3.1) becomes

$$\left(\frac{dm}{dt}\right)_{\text{syst}} = 0 = \frac{d}{dt}\left(\int_{\text{CV}} \rho\, d\mathcal{V}\right) + \int_{\text{CS}} \rho(\mathbf{V}_r \cdot \mathbf{n})\, dA \tag{3.20}$$

whi02172_ch03.qxd 25/10/02 6:43 PM Page 148 Sahuja 79:PQ240:whi02172_combined:PQ240-03:whi02172_ch03_Repro:

This is the integral mass conservation law for a deformable control volume. For a fixed control volume, we have

$$\int_{CV} \frac{\partial \rho}{\partial t}\, d\mathcal{V} + \int_{CS} \rho(\mathbf{V} \cdot \mathbf{n})\, dA = 0 \tag{3.21}$$

If the control volume has only a number of one-dimensional inlets and outlets, we can write

$$\boxed{\int_{CV} \frac{\partial \rho}{\partial t}\, d\mathcal{V} + \sum_i (\rho_i A_i V_i)_{out} - \sum_i (\rho_i A_i V_i)_{in} = 0} \tag{3.22}$$

Other special cases occur. Suppose that the flow within the control volume is steady; then $\partial\rho/\partial t \equiv 0$, and Eq. (3.21) reduces to

$$\int_{CS} \rho(\mathbf{V} \cdot \mathbf{n})\, dA = 0 \tag{3.23}$$

This states that in steady flow the mass flows entering and leaving the control volume must balance exactly.[6] If, further, the inlets and outlets are one-dimensional, we have for steady flow

$$\sum_i (\rho_i A_i V_i)_{in} = \sum_i (\rho_i A_i V_i)_{out} \tag{3.24}$$

This simple approximation is widely used in engineering analyses. For example, referring to Fig. 3.6, we see that if the flow in that control volume is steady, the three outlet mass fluxes balance the two inlets:

$$\text{Outflow} = \text{inflow}$$

$$\rho_2 A_2 V_2 + \rho_3 A_3 V_3 + \rho_5 A_5 V_5 = \rho_1 A_1 V_1 + \rho_4 A_4 V_4 \tag{3.25}$$

The quantity ρAV is called the *mass flow* $\dot{m}$ passing through the one-dimensional cross section and has consistent units of kilograms per second (or slugs per second) for SI (or BG) units. Equation (3.25) can be rewritten in the short form

$$\dot{m}_2 + \dot{m}_3 + \dot{m}_5 = \dot{m}_1 + \dot{m}_4 \tag{3.26}$$

and, in general, the steady-flow–mass-conservation relation (3.23) can be written as

$$\sum_i (\dot{m}_i)_{out} = \sum_i (\dot{m}_i)_{in} \tag{3.27}$$

If the inlets and outlets are not one-dimensional, one has to compute $\dot{m}$ by integration over the section

$$\dot{m}_{cs} = \int_{CS} \rho(\mathbf{V} \cdot \mathbf{n})\, dA \tag{3.28}$$

where "cs" stands for cross section. An illustration of this is given in Example 3.4.

[6]Throughout this section we are neglecting *sources* or *sinks* of mass that might be embedded in the control volume. Equations (3.20) and (3.21) can readily be modified to add source and sink terms, but this is rarely necessary.

whi02172_ch03.qxd 25/10/02 6:43 PM Page 149 Sahuja 79:PQ240:whi02172_combined:PQ240-03:whi02172_ch03_Repro:

Incompressible Flow

Still further simplification is possible if the fluid is incompressible, which we may define as having density variations that are negligible in the mass conservation requirement.[7] As we saw in Chap. 1, all liquids are nearly incompressible, and gas flows can *behave* as if they were incompressible, particularly if the gas velocity is less than about 30 percent of the speed of sound of the gas.

Again consider the fixed control volume. For nearly incompressible flow, the term $\partial\rho/\partial t$ is small, so the time-derivative volume integral in Eq. (3.21) can be neglected. The constant density can then be removed from the surface integral for a nice simplification:

$$\frac{d}{dt}\left(\cancel{\int_{CV} \frac{\partial\rho}{\partial t}\, d\upsilon}\right) + \int_{CS} \rho(\mathbf{V}\cdot\mathbf{n})\, dA = 0 = \int_{CS} \rho(\mathbf{V}\cdot\mathbf{n})\, dA = \cancel{\rho}\int_{CS} (\mathbf{V}\cdot\mathbf{n})\, dA$$

or

$$\int_{CS} (\mathbf{V}\cdot\mathbf{n})\, dA = 0 \tag{3.29}$$

If the inlets and outlets are one-dimensional, we have

$$\sum_i (V_i A_i)_{\text{out}} = \sum_i (V_i A_i)_{\text{in}} \tag{3.30}$$

or

$$\sum Q_{\text{out}} = \sum Q_{\text{in}}$$

where $Q_i = V_i A_i$ is called the *volume flow* passing through the given cross section.

Again, if consistent units are used, $Q = VA$ will have units of cubic meters per second (SI) or cubic feet per second (BG). If the cross section is not one-dimensional, we have to integrate

$$Q_{CS} = \int_{CS} (\mathbf{V}\cdot\mathbf{n})\, dA \tag{3.31}$$

Equation (3.31) allows us to define an *average velocity* V_{av} that, when multiplied by the section area, gives the correct volume flow:

$$V_{\text{av}} = \frac{Q}{A} = \frac{1}{A}\int (\mathbf{V}\cdot\mathbf{n})\, dA \tag{3.32}$$

This could be called the *volume-average velocity*. If the density varies across the section, we can define an average density in the same manner:

$$\rho_{\text{av}} = \frac{1}{A}\int \rho\, dA \tag{3.33}$$

But the mass flow would contain the product of density and velocity, and the average product $(\rho V)_{\text{av}}$ would in general have a different value from the product of the averages:

$$(\rho V)_{\text{av}} = \frac{1}{A}\int \rho(\mathbf{V}\cdot\mathbf{n})\, dA = \rho_{\text{av}} V_{\text{av}} \tag{3.34}$$

[7]Be warned that there is subjectivity in specifying incompressibility. Oceanographers consider a 0.1 percent density variation very significant, while aerodynamicists may neglect density variations in highly compressible, even hypersonic, gas flows. Your task is to justify the incompressible approximation when you make it.

whi02172_ch03.qxd 25/10/02 6:43 PM Page 150 Sahuja 79:PQ240:whi02172_combined:PQ240-03:whi02172_ch03_Repro:

We illustrate average velocity in Example 3.4. We can often neglect the difference or, if necessary, use a correction factor between mass average and volume average.

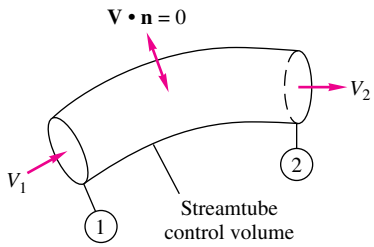

E3.3

EXAMPLE 3.3

Write the conservation-of-mass relation for steady flow through a streamtube (flow everywhere parallel to the walls) with a single one-dimensional exit 1 and inlet 2 (Fig. E3.3).

Solution

For steady flow Eq. (3.24) applies with the single inlet and exit:

$$\dot{m} = \rho_1 A_1 V_1 = \rho_2 A_2 V_2 = \text{const}$$

Thus, in a streamtube in steady flow, the mass flow is constant across every section of the tube. If the density is constant, then

$$Q = A_1 V_1 = A_2 V_2 = \text{const} \qquad \text{or} \qquad V_2 = \frac{A_1}{A_2} V_1$$

The volume flow is constant in the tube in steady incompressible flow, and the velocity increases as the section area decreases. This relation was derived by Leonardo da Vinci in 1500.

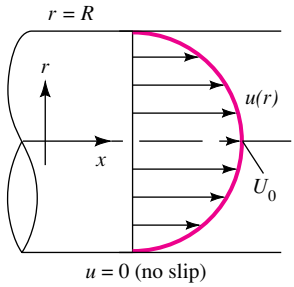

E3.4

EXAMPLE 3.4

For steady viscous flow through a circular tube (Fig. E3.4), the axial velocity profile is given approximately by

$$u = U_0\left(1 - \frac{r}{R}\right)^m$$

so that u varies from zero at the wall ($r = R$), or no slip, up to a maximum $u = U_0$ at the centerline $r = 0$. For highly viscous (laminar) flow $m \approx \frac{1}{2}$, while for less viscous (turbulent) flow $m \approx \frac{1}{7}$. Compute the average velocity if the density is constant.

Solution

The average velocity is defined by Eq. (3.32). Here $\mathbf{V} = \mathbf{i}u$ and $\mathbf{n} = \mathbf{i}$, and thus $\mathbf{V} \cdot \mathbf{n} = u$. Since the flow is symmetric, the differential area can be taken as a circular strip $dA = 2\,\pi r\,dr$. Equation (3.32) becomes

$$V_{av} = \frac{1}{A}\int u\,dA = \frac{1}{\pi R^2}\int_0^R U_0\left(1 - \frac{r}{R}\right)^m 2\pi r\,dr$$

or

$$V_{av} = U_0 \frac{2}{(1+m)(2+m)} \qquad \textit{Ans.}$$

whi02172_ch03.qxd 25/10/02 6:43 PM Page 151 Sahuja 79:PQ240:whi02172_combined:PQ240-03:whi02172_ch03_Repro:

For the laminar flow approximation, $m \approx \frac{1}{2}$ and $V_{av} \approx 0.53U_0$. (The exact laminar theory in Chap. 6 gives $V_{av} = 0.50U_0$.) For turbulent flow, $m \approx \frac{1}{7}$ and $V_{av} \approx 0.82U_0$. (There is no exact turbulent theory, and so we accept this approximation.) The turbulent velocity profile is more uniform across the section, and thus the average velocity is only slightly less than maximum.

EXAMPLE 3.5

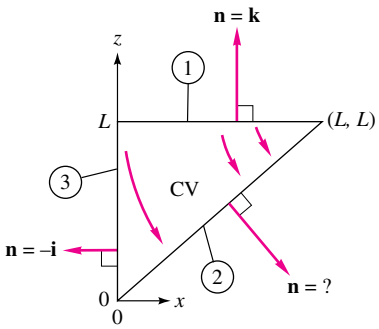

Consider the constant-density velocity field

$$u = \frac{V_0 x}{L} \quad v = 0 \quad w = -\frac{V_0 z}{L}$$

similar to Example 1.13. Use the triangular control volume in Fig. E3.5, bounded by (0, 0), (L, L), and (0, L), with depth b into the paper. Compute the volume flow through sections 1, 2, and 3, and compare to see whether mass is conserved.

Depth b into paper

E3.5

Solution

- *System sketch:* Figure E3.5 shows one inlet (section 1), one outlet (section 2), and no flow across 3.
- *Assumptions:* Incompressible flow. The flow is steady because time does not appear in (u, v, w).
- *Approach:* Evaluate the volume flow across each section, using Eq. (3.31). The control volume is the triangular prism shown in Fig. E3.5.
- *Solution steps:* In vector form, the velocity $\mathbf{V} = \mathbf{i}u + \mathbf{k}w$, since $v = 0$. Begin with section 1, which is the plane $z = L$ with depth b. The unit outward normal is $\mathbf{n}_1 = \mathbf{k}$, as shown. The normal velocity is

$$(\mathbf{V} \cdot \mathbf{n})_1 = (\mathbf{i}u + \mathbf{k}w)_1 \cdot \mathbf{k} = w_1 = -\frac{V_0 z}{L}\bigg|_{z=L} = -V_0$$

The differential area along section 1 is a strip of depth b, varying with x: $dA = b\,dx$. Thus the flow through section 1 is found from Eq. (3.31):

$$Q_1 = \int_1 (\mathbf{V} \cdot \mathbf{n})_1\, dA = \int_0^L (-V_0)b\,dx = -V_0 bL \qquad \textit{Ans. (1)}$$

- *Comment on section 1:* The flow rate is negative, denoting an inflow. The dimensions of (V_0bL) are $\{L/T\}\{L\}\{L\} = \{L^3/T\}$, which is correct for a volume flow. Along section 3, the plane $x = 0$ with depth b, the unit outward normal is $\mathbf{n}_3 = -\mathbf{i}$, as shown. But the normal velocity is

$$(\mathbf{V} \cdot \mathbf{n})_3 = (\mathbf{i}u + \mathbf{k}w)_3 \cdot (-\mathbf{i}) = -u_3 = -\frac{V_0 x}{L}\bigg|_{x=0} = 0 \qquad \textit{Ans. (3)}$$

Since $V_n = 0$ all along section 3, it follows that $Q_3 = 0$.
- *Comment on section 3:* We could infer from Fig. E3.5 that there was no flow across 3.

whi02172_ch03.qxd 25/10/02 6:43 PM Page 152 Sahuja 79:PQ240:whi02172_combined:PQ240-03:whi02172_ch03_Repro:

Finally, section 2 is the plane $x = z$ with depth b. The unit outward normal is to the right ($\mathbf{i}$) and down ($-\mathbf{k}$) but must have *unit* magnitude; thus $\mathbf{n}_3 = (\frac{1}{\sqrt{2}})(\mathbf{i} - \mathbf{k})$. The normal velocity component is

$$(\mathbf{V} \cdot \mathbf{n})_2 = (\mathbf{i}u + \mathbf{k}w)_2 \cdot \frac{1}{\sqrt{2}}(\mathbf{i} - \mathbf{k}) = \frac{1}{\sqrt{2}}(u_2 - w_2)$$

$$= \frac{1}{\sqrt{2}}\left[\left(\frac{V_0 x}{L}\right) - \left(-\frac{V_0 z}{L}\right)\right]_{x=z} = \frac{\sqrt{2}V_0 x}{L} = \frac{\sqrt{2}V_0 z}{L}$$

The differential area is either $dA = b\,dx\sqrt{2}$ or $b\,dz\sqrt{2}$. Then, from Eq. (3.31), the volume flow is

$$Q_2 = \int_2 (\mathbf{V} \cdot \mathbf{n})\,dA = \int_0^L \left(\frac{\sqrt{2}V_0 x}{L}\right)(\sqrt{2}b\,dx) = +V_0 bL \qquad \textit{Ans. (2)}$$

- *Comment on section 2:* The flow is positive, an outflow, as shown. We should note that the volume flow is zero through the front and back triangular faces of the prismatic control volume because $V_n = v = 0$ on those faces; that is, the flow is *two-dimensional*, in the x-z plane only.

  The last requirement was to check mass conservation. The sum of the three volume flows is

$$\sum Q_i = Q_1 + Q_2 + Q_3 = -V_0 bL + V_0 bL + 0 = 0$$

- *Comment:* Mass is conserved for this incompressible flow. This is a very realistic flow pattern that was considered earlier in Example 1.13.

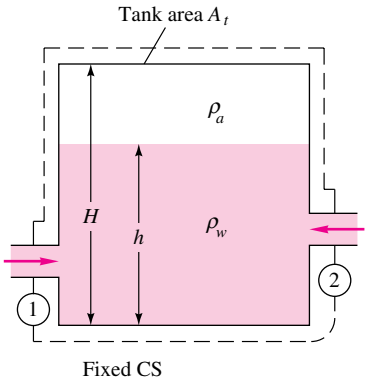

E3.6

EXAMPLE 3.6

The tank in Fig. E3.6 is being filled with water by two one-dimensional inlets. Air is trapped at the top of the tank. The water height is h. (*a*) Find an expression for the change in water height dh/dt. (*b*) Compute dh/dt if $D_1 = 1$ in, $D_2 = 3$ in, $V_1 = 3$ ft/s, $V_2 = 2$ ft/s, and $A_t = 2$ ft^2, assuming water at 20°C.

Solution

Part (a)

A suggested control volume encircles the tank and cuts through the two inlets. The flow within is unsteady, and Eq. (3.22) applies with no outlets and two inlets:

$$\frac{d}{dt}\left(\int_{CV} \rho\,d\mathcal{V}\right) - \rho_1 A_1 V_1 - \rho_2 A_2 V_2 = 0 \qquad (1)$$

Now if A_t is the tank cross-sectional area, the unsteady term can be evaluated as follows:

$$\frac{d}{dt}\left(\int_{CV} \rho\,d\mathcal{V}\right) = \frac{d}{dt}(\rho_w A_t h) + \frac{d}{dt}[\rho_a A_t(H - h)] = \rho_w A_t \frac{dh}{dt} \qquad (2)$$

whi02172_ch03.qxd 25/10/02 6:43 PM Page 153 Sahuja 79:PQ240:whi02172_combined:PQ240-03:whi02172_ch03_Repro:

The ρ_a term vanishes because it is the rate of change of air mass and is zero because the air is trapped at the top. Substituting (2) into (1), we find the change of water height

$$\frac{dh}{dt} = \frac{\rho_1 A_1 V_1 + \rho_2 A_2 V_2}{\rho_w A_t} \qquad \textit{Ans. (a)}$$

For water, $\rho_1 = \rho_2 = \rho_w$, and this result reduces to

$$\frac{dh}{dt} = \frac{A_1 V_1 + A_2 V_2}{A_t} = \frac{Q_1 + Q_2}{A_t} \qquad (3)$$

Part (b) The two inlet volume flows are

$$Q_1 = A_1 V_1 = \tfrac{1}{4}\pi(\tfrac{1}{12}\text{ ft})^2(3\text{ ft/s}) = 0.016\text{ ft}^3/\text{s}$$

$$Q_2 = A_2 V_2 = \tfrac{1}{4}\pi(\tfrac{3}{12}\text{ ft})^2(2\text{ ft/s}) = 0.098\text{ ft}^3/\text{s}$$

Then, from Eq. (3),

$$\frac{dh}{dt} = \frac{(0.016 + 0.098)\text{ ft}^3/\text{s}}{2\text{ ft}^2} = 0.057\text{ ft/s} \qquad \textit{Ans. (b)}$$

Suggestion: Repeat this problem with the top of the tank open.

An illustration of a mass balance with a deforming control volume has already been given in Example 3.2.

The control volume mass relations, Eq. (3.20) or (3.21), are fundamental to all fluid flow analyses. They involve only velocity and density. Vector directions are of no consequence except to determine the normal velocity at the surface and hence whether the flow is *in* or *out*. Although your specific analysis may concern forces or moments or energy, you must always make sure that mass is balanced as part of the analysis; otherwise the results will be unrealistic and probably incorrect. We shall see in the examples that follow how mass conservation is constantly checked in performing an analysis of other fluid properties.

3.4 The Linear Momentum Equation

In Newton's second law, Eq. (3.2), the property being differentiated is the linear momentum $m\mathbf{V}$. Therefore our dummy variable is $\mathbf{B} = m\mathbf{V}$ and $\beta = d\mathbf{B}/dm = \mathbf{V}$, and application of the Reynolds transport theorem gives the linear momentum relation for a deformable control volume:

$$\boxed{\frac{d}{dt}(m\mathbf{V})_{\text{syst}} = \sum \mathbf{F} = \frac{d}{dt}\left(\int_{\text{CV}} \mathbf{V}\rho\, d\mathcal{V}\right) + \int_{\text{CS}} \mathbf{V}\rho(\mathbf{V}_r \cdot \mathbf{n})\, dA} \qquad (3.35)$$

The following points concerning this relation should be strongly emphasized:

1. The term $\mathbf{V}$ is the fluid velocity relative to an *inertial* (nonaccelerating) coordinate system; otherwise Newton's second law must be modified to include noninertial relative acceleration terms (see the end of this section).

whi02172_ch03.qxd 25/10/02 6:43 PM Page 154 Sahuja 79:PQ240:whi02172_combined:PQ240-03:whi02172_ch03_Repro:

2. The term $\Sigma\,\mathbf{F}$ is the *vector* sum of all forces acting on the system material considered as a free body; that is, it includes surface forces on all fluids and solids cut by the control surface plus all body forces (gravity and electromagnetic) acting on the masses within the control volume.
3. The entire equation is a vector relation; both the integrals are vectors due to the term $\mathbf{V}$ in the integrands. The equation thus has three components. If we want only, say, the x component, the equation reduces to

$$\sum F_x = \frac{d}{dt}\left(\int_{\mathrm{CV}} u\rho\, d\mathcal{V}\right) + \int_{\mathrm{CS}} u\rho(\mathbf{V}_r \cdot \mathbf{n})\, dA \tag{3.36}$$

and similarly, $\Sigma\, F_y$ and $\Sigma\, F_z$ would involve v and w, respectively. Failure to account for the vector nature of the linear momentum relation (3.35) is probably the greatest source of student error in control volume analyses.

For a fixed control volume, the relative velocity $\mathbf{V}_r \equiv \mathbf{V}$, and Eq. (3.35) becomes

$$\boxed{\sum \mathbf{F} = \frac{d}{dt}\left(\int_{\mathrm{CV}} \mathbf{V}\rho\, d\mathcal{V}\right) + \int_{\mathrm{CS}} \mathbf{V}\rho(\mathbf{V} \cdot \mathbf{n})\, dA} \tag{3.37}$$

Again we stress that this is a vector relation and that $\mathbf{V}$ must be an inertial-frame velocity. Most of the momentum analyses in this text are concerned with Eq. (3.37).

One-Dimensional Momentum Flux

By analogy with the term *mass flow* used in Eq. (3.28), the surface integral in Eq. (3.37) is called the *momentum flux term*. If we denote momentum by $\mathbf{M}$, then

$$\dot{\mathbf{M}}_{\mathrm{CS}} = \int_{\mathrm{sec}} \mathbf{V}\rho(\mathbf{V} \cdot \mathbf{n})\, dA \tag{3.38}$$

Because of the dot product, the result will be negative for inlet momentum flux and positive for outlet flux. If the cross section is one-dimensional, $\mathbf{V}$ and ρ are uniform over the area and the integrated result is

$$\dot{\mathbf{M}}_{\mathrm{sec}i} = \mathbf{V}_i(\rho_i V_{ni} A_i) = \dot{m}_i \mathbf{V}_i \tag{3.39}$$

for outlet flux and $-\dot{m}_i\mathbf{V}_i$ for inlet flux. Thus if the control volume has only one-dimensional inlets and outlets, Eq. (3.37) reduces to

$$\boxed{\sum \mathbf{F} = \frac{d}{dt}\left(\int_{\mathrm{CV}} \mathbf{V}\rho\, d\mathcal{V}\right) + \sum (\dot{m}_i\mathbf{V}_i)_{\mathrm{out}} - \sum (\dot{m}_i\mathbf{V}_i)_{\mathrm{in}}} \tag{3.40}$$

This is a commonly used approximation in engineering analyses. It is crucial to realize that we are dealing with vector sums. Equation (3.40) states that the net vector force on a fixed control volume equals the rate of change of vector momentum within the control volume plus the vector sum of outlet momentum fluxes minus the vector sum of inlet fluxes.

Net Pressure Force on a Closed Control Surface

Generally speaking, the surface forces on a control volume are due to (1) forces exposed by cutting through solid bodies that protrude through the surface and (2) forces due to pressure and viscous stresses of the surrounding fluid. The computation

whi02172_ch03.qxd 25/10/02 6:43 PM Page 155 Sahuja 79:PQ240:whi02172_combined:PQ240-03:whi02172_ch03_Repro:

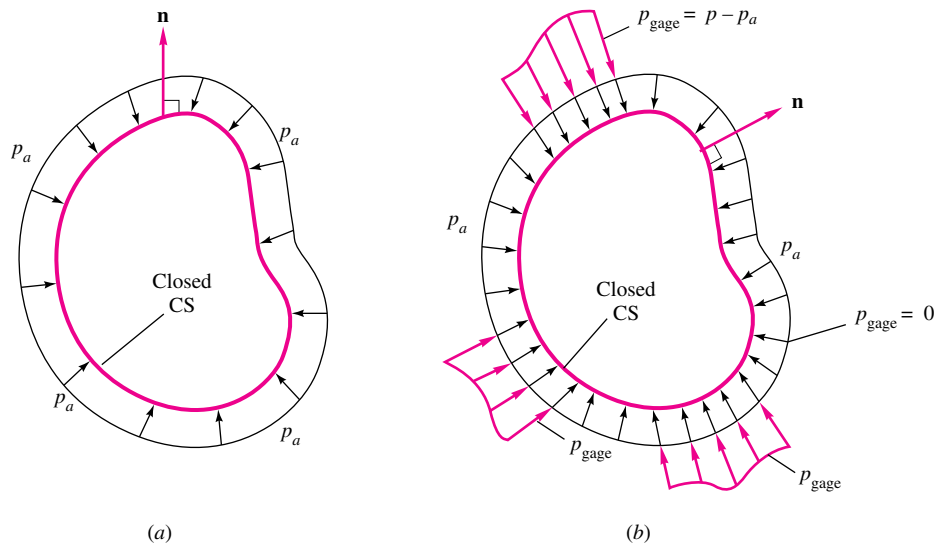

Fig. 3.7 Pressure force computation by subtracting a uniform distribution: (*a*) uniform pressure, $\mathbf{F} = -p_a \int \mathbf{n}\, dA \equiv 0$; (*b*) nonuniform pressure, $\mathbf{F} = -\int (p - p_a)\mathbf{n}\, dA$.

of pressure force is relatively simple, as shown in Fig. 3.7. Recall from Chap. 2 that the external pressure force on a surface is normal to the surface and *inward*. Since the unit vector **n** is defined as *outward,* one way to write the pressure force is

$$\mathbf{F}_{\text{press}} = \int_{\text{CS}} p(-\mathbf{n})\, dA \tag{3.41}$$

Now if the pressure has a uniform value p_a all around the surface, as in Fig. 3.7*a*, the net pressure force is zero:

$$\mathbf{F}_{\text{UP}} = \int p_a(-\mathbf{n})\, dA = -p_a \int \mathbf{n}\, dA \equiv 0 \tag{3.42}$$

where the subscript UP stands for uniform pressure. This result is *independent of the shape of the surface*[8] as long as the surface is closed and all our control volumes are closed. Thus a seemingly complicated pressure force problem can be simplified by subtracting any convenient uniform pressure p_a and working only with the pieces of gage pressure that remain, as illustrated in Fig. 3.7*b*. So Eq. (3.41) is entirely equivalent to

$$\mathbf{F}_{\text{press}} = \int_{\text{CS}} (p - p_a)(-\mathbf{n})\, dA = \int_{\text{CS}} p_{\text{gage}}(-\mathbf{n})\, dA$$

This trick can mean quite a saving in computation.

EXAMPLE 3.7

A control volume of a nozzle section has surface pressures of 40 lbf/in^{2}absolute at section 1 and atmospheric pressure of 15 lbf/in^2 absolute at section 2 and on the external rounded part of the nozzle, as in Fig. E3.7*a*. Compute the net pressure force if $D_1 = 3$ in and $D_2 = 1$ in.

[8]Can you prove this? It is a consequence of Gauss's theorem from vector analysis.

whi02172_ch03.qxd 25/10/02 6:43 PM Page 156 Sahuja 79:PQ240:whi02172_combined:PQ240-03:whi02172_ch03_Repro:

Solution

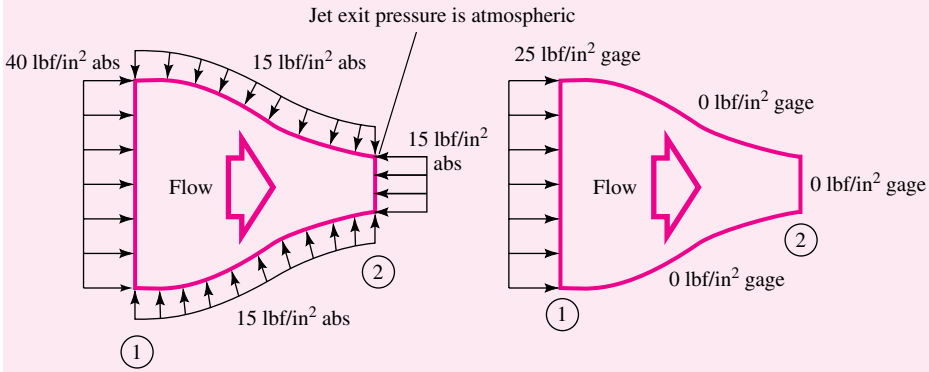

- *System sketch:* The control volume is the *outside* of the nozzle, plus the cut sections (1) and (2). There would also be *stresses* in the cut nozzle wall at section 1, which we are neglecting here. The pressures acting on the control volume are shown in Fig. E3.7*a*. Figure E3.7*b* shows the pressures after 15 lbf/in^2 has been subtracted from all sides. Here we compute the net pressure force only.

E3.7

- *Assumptions:* Known pressures, as shown, on all surfaces of the control volume.
- *Approach:* Since three surfaces have $p = 15$ lbf/in^2, subtract this amount everywhere so that these three sides reduce to zero "gage pressure" for convenience. This is allowable because of Eq. (3.42).
- *Solution steps:* For the modified pressure distribution, Fig. E3.7*b*, only section 1 is needed:

$$\mathbf{F}_{\text{press}} = p_{\text{gage},1}(-\mathbf{n})_1 A_1 = \left(25\frac{\text{lbf}}{\text{in}^2}\right)\left[-(-\mathbf{i})\right]\left[\frac{\pi}{4}(3\text{ in})^2\right] = 177\mathbf{i}\text{ lbf} \qquad \textit{Ans.}$$

- *Comments:* This "uniform subtraction" artifice, which is entirely legal, has greatly simplified the calculation of pressure force. *Note:* We were a bit too informal when multiplying pressure in lbf/in^2 times area in square inches. We achieved lbf correctly, but it would be better practice to convert all data to standard BG units. *Further note:* In addition to $\mathbf{F}_{\text{press}}$, there are other forces involved in this flow, due to tension stresses in the cut nozzle wall and the fluid weight inside the control volume.

Pressure Condition at a Jet Exit

Figure E3.7 illustrates a pressure boundary condition commonly used for jet exit flow problems. When a fluid flow leaves a confined internal duct and exits into an ambient "atmosphere," its free surface is exposed to that atmosphere. Therefore the jet itself will essentially be at atmospheric pressure also. This condition was used at section 2 in Fig. E3.7.

Only two effects could maintain a pressure difference between the atmosphere and a free exit jet. The first is surface tension, Eq. (1.31), which is usually negligible. The second effect is a *supersonic* jet, which can separate itself from an atmosphere with

whi02172_ch03.qxd 25/10/02 6:43 PM Page 157 Sahuja 79:PQ240:whi02172_combined:PQ240-03:whi02172_ch03_Repro:

expansion or compression waves (Chap. 9). For the majority of applications, therefore, we shall set the pressure in an exit jet as atmospheric.

EXAMPLE 3.8

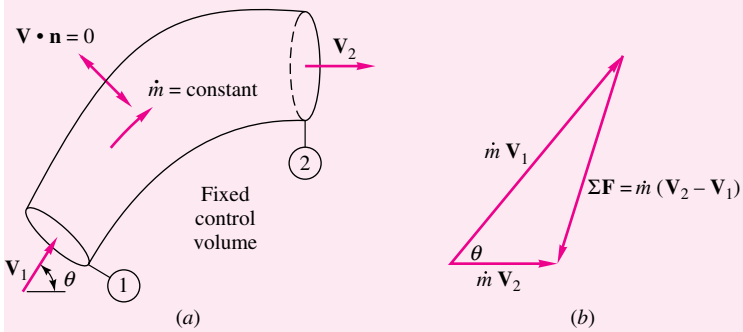

Fig. 3.8 Net force on a one-dimensional streamtube in steady flow: (*a*) streamtube in steady flow; (*b*) vector diagram for computing net force.

A fixed control volume of a streamtube in steady flow has a uniform inlet flow (ρ_1, A_1, V_1) and a uniform exit flow (ρ_2, A_2, V_2), as shown in Fig. 3.8. Find an expression for the net force on the control volume.

Solution

Equation (3.40) applies with one inlet and exit:

$$\sum \mathbf{F} = \dot{m}_2\mathbf{V}_2 - \dot{m}_1\mathbf{V}_1 = (\rho_2 A_2 V_2)\mathbf{V}_2 - (\rho_1 A_1 V_1)\mathbf{V}_1$$

The volume integral term vanishes for steady flow, but from conservation of mass in Example 3.3 we saw that

$$\dot{m}_1 = \dot{m}_2 = \dot{m} = \text{const}$$

Therefore a simple form for the desired result is

$$\sum \mathbf{F} = \dot{m}(\mathbf{V}_2 - \mathbf{V}_1) \qquad \textit{Ans.}$$

This is a *vector* relation and is sketched in Fig. 3.8*b*. The term $\Sigma\,\mathbf{F}$ represents the net force acting on the control volume due to all causes; it is needed to balance the change in momentum of the fluid as it turns and decelerates while passing through the control volume.

EXAMPLE 3.9

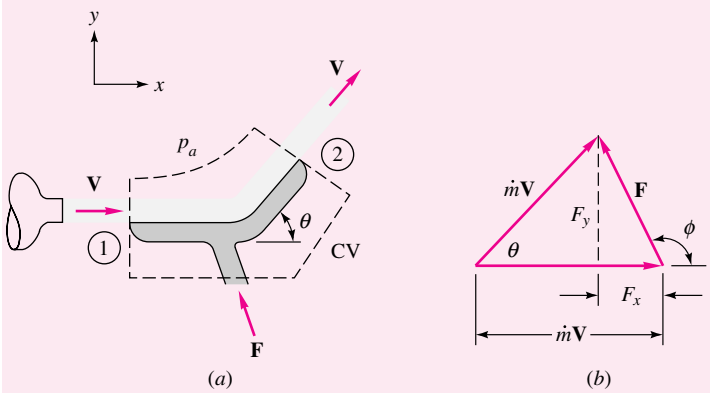

Fig. 3.9 Net applied force on a fixed jet-turning vane: (*a*) geometry of the vane turning the water jet; (*b*) vector diagram for the net force.

As shown in Fig. 3.9*a*, a fixed vane turns a water jet of area A through an angle θ without changing its velocity magnitude. The flow is steady, pressure is p_a everywhere, and friction on the vane is negligible. (*a*) Find the components F_x and F_y of the applied vane force. (*b*) Find expressions for the force magnitude F and the angle ϕ between F and the horizontal; plot them versus θ.

whi02172_ch03.qxd 25/10/02 6:43 PM Page 158 Sahuja 79:PQ240:whi02172_combined:PQ240-03:whi02172_ch03_Repro:

Solution

Part (a) The control volume selected in Fig. 3.9*a* cuts through the inlet and exit of the jet and through the vane support, exposing the vane force **F**. Since there is no cut along the vane–jet interface, vane friction is internally self-canceling. The pressure force is zero in the uniform atmosphere. We neglect the weight of fluid and the vane weight within the control volume. Then Eq. (3.40) reduces to

$$\mathbf{F}_{\text{vane}} = \dot{m}_2\mathbf{V}_2 - \dot{m}_1\mathbf{V}_1$$

But the magnitude $V_1 = V_2 = V$ as given, and conservation of mass for the streamtube requires $\dot{m}_1 = \dot{m}_2 = \dot{m} = \rho AV$. The vector diagram for force and momentum change becomes an isosceles triangle with legs $\dot{m}\mathbf{V}$ and base **F**, as in Fig. 3.9*b*. We can readily find the force components from this diagram:

$$F_x = \dot{m}V(\cos\theta - 1) \qquad F_y = \dot{m}V\sin\theta \qquad \textit{Ans. (a)}$$

where $\dot{m}V = \rho AV^2$ for this case. This is the desired result.

Part (b) The force magnitude is obtained from part (*a*):

$$F = (F_x^2 + F_y^2)^{1/2} = \dot{m}V[\sin^2\theta + (\cos\theta - 1)^2]^{1/2} = 2\dot{m}V\sin\frac{\theta}{2} \qquad \textit{Ans. (b)}$$

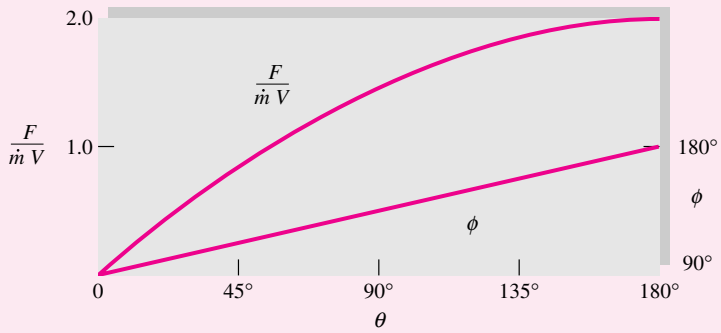

E3.9

whi02172_ch03.qxd 25/10/02 6:43 PM Page 159 Sahuja 79:PQ240:whi02172_combined:PQ240-03:whi02172_ch03_Repro:

From the geometry of Fig. 3.9*b* we obtain

$$\phi = 180° - \tan^{-1}\frac{F_y}{F_x} = 90° + \frac{\theta}{2} \qquad \textit{Ans. (b)}$$

These can be plotted versus θ as shown in Fig. E3.9. Two special cases are of interest. First, the maximum force occurs at $\theta = 180°$—that is, when the jet is turned around and thrown back in the opposite direction with its momentum completely reversed. This force is $2\dot{m}V$ and acts to the *left*; that is, $\phi = 180°$. Second, at very small turning angles ($\theta < 10°$) we obtain approximately

$$F \approx \dot{m}V\theta \qquad \phi \approx 90°$$

The force is linearly proportional to the turning angle and acts nearly normal to the jet. This is the principle of a lifting vane, or airfoil, which causes a slight change in the oncoming flow direction and thereby creates a lift force normal to the basic flow.

EXAMPLE 3.10

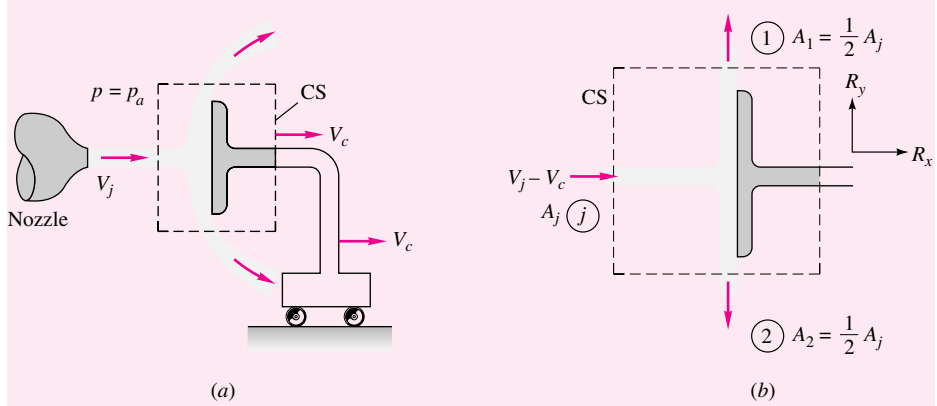

Fig. 3.10 Force on a plate moving at constant velocity: (*a*) jet striking a moving plate normally; (*b*) control volume fixed relative to the plate.

A water jet of velocity V_j impinges normal to a flat plate that moves to the right at velocity V_c, as shown in Fig. 3.10*a*. Find the force required to keep the plate moving at constant velocity if the jet density is 1000 kg/m^3, the jet area is 3 cm^2, and V_j and V_c are 20 and 15 m/s, respectively. Neglect the weight of the jet and plate, and assume steady flow with respect to the moving plate with the jet splitting into an equal upward and downward half-jet.

Solution

The suggested control volume in Fig. 3.10*a* cuts through the plate support to expose the desired forces R_x and R_y. This control volume moves at speed V_c and thus is fixed relative to the plate, as in Fig. 3.10*b*. We must satisfy both mass and momentum conservation for the assumed steady flow pattern in Fig. 3.10*b*. There are two outlets and one inlet, and Eq. (3.30) applies for mass conservation:

$$\dot{m}_{\text{out}} = \dot{m}_{\text{in}}$$

or

$$\rho_1 A_1 V_1 + \rho_2 A_2 V_2 = \rho_j A_j (V_j - V_c) \qquad (1)$$

whi02172_ch03.qxd 25/10/02 6:43 PM Page 160 Sahuja 79:PQ240:whi02172_combined:PQ240-03:whi02172_ch03_Repro:

We assume that the water is incompressible $\rho_1 = \rho_2 = \rho_j$, and we are given that $A_1 = A_2 = \frac{1}{2}A_j$. Therefore Eq. (1) reduces to

$$V_1 + V_2 = 2(V_j - V_c) \tag{2}$$

Strictly speaking, this is all that mass conservation tells us. However, from the symmetry of the jet deflection and the neglect of gravity on the fluid trajectory, we conclude that the two velocities V_1 and V_2 must be equal, and hence (2) becomes

$$V_1 = V_2 = V_j - V_c \tag{3}$$

This equality can also be predicted by Bernoulli's equation in Sect 3.7. For the given numerical values, we have

$$V_1 = V_2 = 20 - 15 = 5 \text{ m/s}$$

Now we can compute R_x and R_y from the two components of momentum conservation. Equation (3.40) applies with the unsteady term zero:

$$\sum F_x = R_x = \dot{m}_1 u_1 + \dot{m}_2 u_2 - \dot{m}_j u_j \tag{4}$$

where from the mass analysis, $\dot{m}_1 = \dot{m}_2 = \frac{1}{2}\dot{m}_j = \frac{1}{2}\rho_j A_j(V_j - V_c)$. Now check the flow directions at each section: $u_1 = u_2 = 0$, and $u_j = V_j - V_c = 5$ m/s. Thus Eq. (4) becomes

$$R_x = -\dot{m}_j u_j = -[\rho_j A_j(V_j - V_c)](V_j - V_c) \tag{5}$$

For the given numerical values we have

$$R_x = -(1000 \text{ kg/m}^3)(0.0003 \text{ m}^2)(5 \text{ m/s})^2 = -7.5 \text{ (kg} \cdot \text{m)/s}^2 = -7.5 \text{ N} \qquad \textit{Ans.}$$

This acts to the *left*; that is, it requires a restraining force to keep the plate from accelerating to the right due to the continuous impact of the jet. The vertical force is

$$F_y = R_y = \dot{m}_1 \mathfrak{v}_1 + \dot{m}_2 \mathfrak{v}_2 - \dot{m}_j \mathfrak{v}_j$$

Check directions again: $\mathfrak{v}_1 = V_1$, $\mathfrak{v}_2 = -V_2$, $\mathfrak{v}_j = 0$. Thus

$$R_y = \dot{m}_1(V_1) + \dot{m}_2(-V_2) = \tfrac{1}{2}\dot{m}_j(V_1 - V_2) \tag{6}$$

But since we found earlier that $V_1 = V_2$, this means that $R_y = 0$, as we could expect from the symmetry of the jet deflection.[9] Two other results are of interest. First, the relative velocity at section 1 was found to be 5 m/s up, from Eq. (3). If we convert this to absolute motion by adding on the control-volume speed $V_c = 15$ m/s to the right, we find that the absolute velocity $\mathbf{V}_1 = 15\mathbf{i} + 5\mathbf{j}$ m/s, or 15.8 m/s at an angle of 18.4° upward, as indicated in Fig. 3.10*a*. Thus the absolute jet speed changes after hitting the plate. Second, the computed force R_x does not change if we assume the jet deflects in all radial directions along the plate surface rather than just up and down. Since the plate is normal to the x axis, there would still be zero outlet x-momentum flux when Eq. (4) was rewritten for a radial deflection condition.

[9]Symmetry can be a powerful tool if used properly. Try to learn more about the uses and misuses of symmetry conditions.

whi02172_ch03.qxd 25/10/02 6:43 PM Page 161 Sahuja 79:PQ240:whi02172_combined:PQ240-03:whi02172_ch03_Repro:

EXAMPLE 3.11

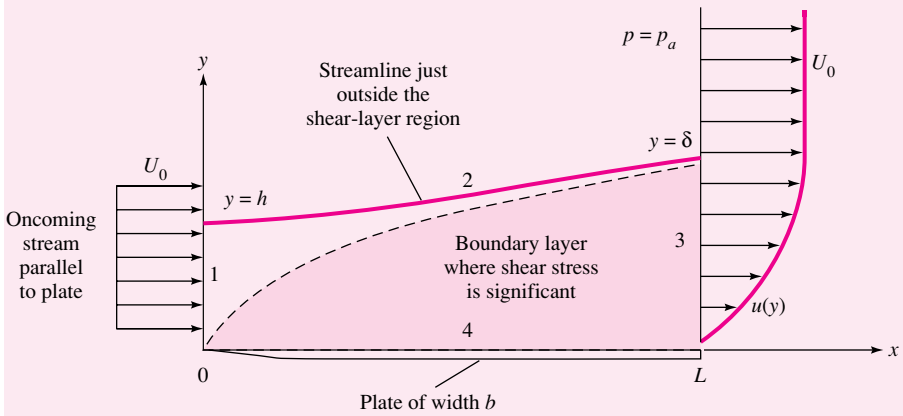

Fig. 3.11 Control volume analysis of drag force on a flat plate due to boundary shear. The control volume is bounded by sections 1, 2, 3, and 4.

The previous example treated a plate at normal incidence to an oncoming flow. In Fig. 3.11 the plate is parallel to the flow. The stream is not a jet but a broad river, or *free stream,* of uniform velocity $\mathbf{V} = U_0\mathbf{i}$. The pressure is assumed uniform, and so it has no net force on the plate. The plate does not block the flow as in Fig. 3.10, so the only effect is due to boundary shear, which was neglected in the previous example. The no-slip condition at the wall brings the fluid there to a halt, and these slowly moving particles retard their neighbors above, so that at the end of the plate there is a significant retarded shear layer, or *boundary layer,* of thickness $y = \delta$. The viscous stresses along the wall can sum to a finite drag force on the plate. These effects are illustrated in Fig. 3.11. The problem is to make an integral analysis and find the drag force D in terms of the flow properties ρ, U_0, and δ and the plate dimensions L and b.[10]

Solution

Like most practical cases, this problem requires a combined mass and momentum balance. A proper selection of control volume is essential, and we select the four-sided region from 0 to h to δ to L and back to the origin 0, as shown in Fig. 3.11. Had we chosen to cut across horizontally from left to right along the height $y = h$, we would have cut through the shear layer and exposed unknown shear stresses. Instead we follow the streamline passing through $(x, y) = (0, h)$, which is outside the shear layer and also has no mass flow across it. The four control volume sides are thus

1. From (0, 0) to (0, h): a one-dimensional inlet, $\mathbf{V} \cdot \mathbf{n} = -U_0$.
2. From (0, h) to (L, δ): a streamline, no shear, $\mathbf{V} \cdot \mathbf{n} \equiv 0$.
3. From (L, δ) to (L, 0): a two-dimensional outlet, $\mathbf{V} \cdot \mathbf{n} = +u(y)$.
4. From (L, 0) to (0, 0): a streamline just above the plate surface, $\mathbf{V} \cdot \mathbf{n} = 0$, shear forces summing to the drag force $-D\mathbf{i}$ acting from the plate onto the retarded fluid.

[10]The general analysis of such wall shear problems, called *boundary-layer theory,* is treated in Sec. 7.3.

whi02172_ch03.qxd 25/10/02 6:43 PM Page 162 Sahuja 79:PQ240:whi02172_combined:PQ240-03:whi02172_ch03_Repro:

The pressure is uniform, and so there is no net pressure force. Since the flow is assumed incompressible and steady, Eq. (3.37) applies with no unsteady term and fluxes only across sections 1 and 3:

$$\sum F_x = -D = \rho \int_1 u(0, y)(\mathbf{V} \cdot \mathbf{n})\, dA + \rho \int_3 u(L, y)\,(\mathbf{V} \cdot \mathbf{n})\, dA$$

$$= \rho \int_0^h U_0(-U_0)b\, dy + \rho \int_0^\delta u(L, y)[+u(L, y)]b\, dy$$

Evaluating the first integral and rearranging give

$$D = \rho U_0^2 bh - \rho b \int_0^\delta u^2 dy\, |_{x=L} \tag{1}$$

This could be considered the answer to the problem, but it is not useful because the height h is not known with respect to the shear layer thickness δ. This is found by applying mass conservation, since the control volume forms a streamtube:

$$\rho \int_{\text{CS}} (\mathbf{V} \cdot \mathbf{n})\, dA = 0 = \rho \int_0^h (-U_0)b\, dy + \rho \int_0^\delta ub\, dy\, |_{x=L}$$

or

$$U_0 h = \int_0^\delta u\, dy\, |_{x=L} \tag{2}$$

after canceling b and ρ and evaluating the first integral. Introduce this value of h into Eq. (1) for a much cleaner result:

$$D = \rho b \int_0^\delta u(U_0 - u)\, dy\, |_{x=L} \qquad \textit{Ans. (3)}$$

This result was first derived by Theodore von Kármán in 1921.[11] It relates the friction drag on one side of a flat plate to the integral of the *momentum deficit* $\rho u(U_0 - u)$ across the trailing cross section of the flow past the plate. Since $U_0 - u$ vanishes as y increases, the integral has a finite value. Equation (3) is an example of *momentum integral theory* for boundary layers, which is treated in Chap. 7.

Momentum Flux Correction Factor

For flow in a duct, the axial velocity is usually nonuniform, as in Example 3.4. For this case the simple momentum flux calculation $\int u\rho(\mathbf{V} \cdot \mathbf{n})\, dA = \dot{m}V = \rho AV^2$ is somewhat in error and should be corrected to $\beta\rho AV^2$, where β is the dimensionless momentum flux correction factor, $\beta \geq 1$.

The factor β accounts for the variation of u^2 across the duct section. That is, we compute the exact flux and set it equal to a flux based on average velocity in the duct:

$$\rho \int u^2 dA = \beta \dot{m}\, V_{\text{av}} = \beta\rho A V_{\text{av}}^2$$

or

$$\beta = \frac{1}{A} \int \left(\frac{u}{V_{\text{av}}}\right)^2 dA \tag{3.43a}$$

[11]The autobiography of this great twentieth-century engineer and teacher [2] is recommended for its historical and scientific insight.

whi02172_ch03.qxd 25/10/02 6:43 PM Page 163 Sahuja 79:PQ240:whi02172_combined:PQ240-03:whi02172_ch03_Repro:

Values of β can be computed based on typical duct velocity profiles similar to those in Example 3.4. The results are as follows:

Laminar flow:
$$u = U_0\left(1 - \frac{r^2}{R^2}\right) \qquad \beta = \frac{4}{3} \tag{3.43b}$$

Turbulent flow:
$$u \approx U_0\left(1 - \frac{r}{R}\right)^m \qquad \frac{1}{9} \le m \le \frac{1}{5}$$

$$\beta = \frac{(1 + m)^2(2 + m)^2}{2(1 + 2m)(2 + 2m)} \tag{3.43c}$$

The turbulent correction factors have the following range of values:

Turbulent flow:

m	$\frac{1}{5}$	$\frac{1}{6}$	$\frac{1}{7}$	$\frac{1}{8}$	$\frac{1}{9}$
β	1.037	1.027	1.020	1.016	1.013

These are so close to unity that they are normally neglected. The laminar correction may be important.

To illustrate a typical use of these correction factors, the solution to Example 3.8 for nonuniform velocities at sections 1 and 2 would be given as

$$\sum \mathbf{F} = \dot{m}(\beta_2\mathbf{V}_2 - \beta_1\mathbf{V}_1) \tag{3.43d}$$

Note that the basic parameters and vector character of the result are not changed at all by this correction.

Linear Momentum Tips

The previous examples make it clear that the vector momentum equation is more difficult to handle than the scalar mass and energy equations. Here are some momentum tips to remember:

- The momentum relation is a *vector* equation. The forces and the momentum terms are directional and can have three components. A *sketch* of these vectors will be indispensable for the analysis.
- The momentum flux terms, such as $\int \mathbf{V}(\rho\mathbf{V} \cdot \mathbf{n})dA$, link *two* different sign conventions, so special care is needed. First, the vector coefficient $\mathbf{V}$ will have a sign depending on its direction. Second, the mass flow term $(\rho\mathbf{V} \cdot \mathbf{n})$ will have a sign $(+, -)$ depending on whether it is (out, in). For example, in Fig. 3.8, the x-components of $\mathbf{V}_2$ and $\mathbf{V}_1$, u_2 and u_1, are both positive; that is, they both act to the right. Meanwhile, the mass flow at (2) is positive (out) and at (1) is negative (in).
- The *one-dimensional approximation,* Eq. (3.40), is glorious, because nonuniform velocity distributions require laborious integration, as in Eq. 3.11. Thus the momentum flux correction factors β are very useful in avoiding this integration, especially for pipe flow.
- The applied forces $\Sigma\mathbf{F}$ act on *all the material in the control volume*—that is, the surfaces (pressure and shear stresses), the solid supports that are cut through, and the weight of the interior masses. Stresses on non-control-surface parts of the interior are self-canceling and should be ignored.

whi02172_ch03.qxd 25/10/02 6:43 PM Page 164 Sahuja 79:PQ240:whi02172_combined:PQ240-03:whi02172_ch03_Repro:

- If the fluid exits subsonically to an atmosphere, the fluid pressure there is *atmospheric*.
- Where possible, choose inlet and outlet surfaces *normal to the flow,* so that pressure is the dominant force and the normal velocity equals the actual velocity.

Clearly, with that many helpful tips, substantial practice is needed to achieve momentum skills.

Noninertial Reference Frame[12]

All previous derivations and examples in this section have assumed that the coordinate system is inertial—that is, at rest or moving at constant velocity. In this case the rate of change of velocity equals the absolute acceleration of the system, and Newton's law applies directly in the form of Eqs. (3.2) and (3.35).

In many cases it is convenient to use a *noninertial,* or accelerating, coordinate system. An example would be coordinates fixed to a rocket during takeoff. A second example is any flow on the earth's surface, which is accelerating relative to the fixed stars because of the rotation of the earth. Atmospheric and oceanographic flows experience the so-called *Coriolis acceleration,* outlined next. It is typically less than $10^{-5}g$, where g is the acceleration of gravity, but its accumulated effect over distances of many kilometers can be dominant in geophysical flows. By contrast, the Coriolis acceleration is negligible in small-scale problems like pipe or airfoil flows.

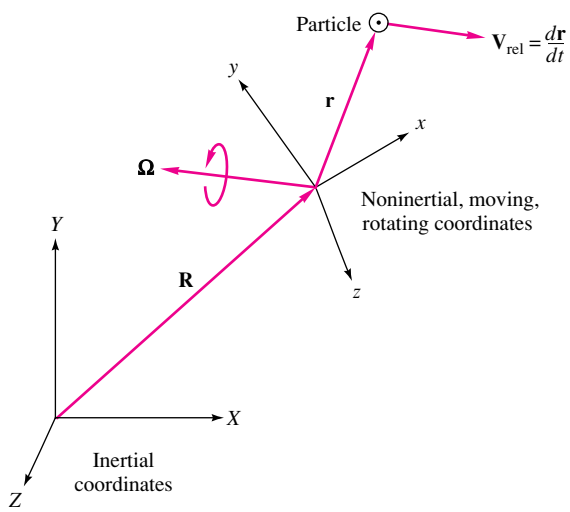

Fig. 3.12 Geometry of fixed versus accelerating coordinates.

Suppose that the fluid flow has velocity $\mathbf{V}$ relative to a noninertial xyz coordinate system, as shown in Fig. 3.12. Then $d\mathbf{V}/dt$ will represent a noninertial acceleration that must be added vectorially to a relative acceleration $\mathbf{a}_{\text{rel}}$ to give the absolute acceleration $\mathbf{a}_i$ relative to some inertial coordinate system XYZ, as in Fig. 3.12. Thus

$$\mathbf{a}_i = \frac{d\mathbf{V}}{dt} + \mathbf{a}_{\text{rel}} \tag{3.44}$$

[12]This section may be omitted without loss of continuity.

whi02172_ch03.qxd 25/10/02 6:43 PM Page 165 Sahuja 79:PQ240:whi02172_combined:PQ240-03:whi02172_ch03_Repro:

Since Newton's law applies to the absolute acceleration,

$$\sum \mathbf{F} = m\mathbf{a}_i = m\left(\frac{d\mathbf{V}}{dt} + \mathbf{a}_{\text{rel}}\right)$$

or

$$\sum \mathbf{F} - m\mathbf{a}_{\text{rel}} = m\frac{d\mathbf{V}}{dt} \tag{3.45}$$

Thus Newton's law in noninertial coordinates xyz is analogous to adding more "force" terms $-m\mathbf{a}_{\text{rel}}$ to account for noninertial effects. In the most general case, sketched in Fig. 3.12, the term $\mathbf{a}_{\text{rel}}$ contains four parts, three of which account for the angular velocity $\mathbf{\Omega}(t)$ of the inertial coordinates. By inspection of Fig. 3.12, the absolute displacement of a particle is

$$\mathbf{S}_i = \mathbf{r} + \mathbf{R} \tag{3.46}$$

Differentiation gives the absolute velocity

$$\mathbf{V}_i = \mathbf{V} + \frac{d\mathbf{R}}{dt} + \mathbf{\Omega} \times \mathbf{r} \tag{3.47}$$

A second differentiation gives the absolute acceleration:

$$\mathbf{a}_i = \frac{d\mathbf{V}}{dt} + \frac{d^2\mathbf{R}}{dt^2} + \frac{d\mathbf{\Omega}}{dt} \times \mathbf{r} + 2\mathbf{\Omega} \times \mathbf{V} + \mathbf{\Omega} \times (\mathbf{\Omega} \times \mathbf{r}) \tag{3.48}$$

By comparison with Eq. (3.44), we see that the last four terms on the right represent the additional relative acceleration:

1. $d^2\mathbf{R}/dt^2$ is the acceleration of the noninertial origin of coordinates xyz.
2. $(d\mathbf{\Omega}/dt) \times \mathbf{r}$ is the angular acceleration effect.
3. $2\mathbf{\Omega} \times \mathbf{V}$ is the Coriolis acceleration.
4. $\mathbf{\Omega} \times (\mathbf{\Omega} \times \mathbf{r})$ is the centripetal acceleration, directed from the particle normal to the axis of rotation with magnitude $\Omega^2 L$, where L is the normal distance to the axis.[13]

Equation (3.45) differs from Eq. (3.2) only in the added inertial forces on the left-hand side. Thus the control volume formulation of linear momentum in noninertial coordinates merely adds inertial terms by integrating the added relative acceleration over each differential mass in the control volume:

$$\boxed{\sum \mathbf{F} - \int_{\text{CV}} \mathbf{a}_{\text{rel}}\, dm = \frac{d}{dt}\left(\int_{\text{CV}} \mathbf{V}\rho\, d\mathcal{V}\right) + \int_{\text{CS}} \mathbf{V}\rho(\mathbf{V}_r \cdot \mathbf{n})\, dA} \tag{3.49}$$

where

$$\boxed{\mathbf{a}_{\text{rel}} = \frac{d^2\mathbf{R}}{dt^2} + \frac{d\mathbf{\Omega}}{dt} \times \mathbf{r} + 2\mathbf{\Omega} \times \mathbf{V} + \mathbf{\Omega} \times (\mathbf{\Omega} \times \mathbf{r})}$$

[13]A complete discussion of these noninertial coordinate terms is given, for example, in Ref. 4, pp. 49–51.

whi02172_ch03.qxd 25/10/02 6:44 PM Page 166 Sahuja 79:PQ240:whi02172_combined:PQ240-03:whi02172_ch03_Repro:

This is the noninertial analog of the inertial form given in Eq. (3.35). To analyze such problems, one must know the displacement **R** and angular velocity **Ω** of the noninertial coordinates.

If the control volume is fixed in a moving frame, Eq. (3.49) reduces to

$$\sum \mathbf{F} - \int_{CV} \mathbf{a}_{rel}\, dm = \frac{d}{dt}\left(\int_{CV} \mathbf{V}\rho\, d\mathcal{V}\right) + \int_{CS} \mathbf{V}\rho(\mathbf{V}\cdot\mathbf{n})\, dA \tag{3.50}$$

In other words, the right-hand side reduces to that of Eq. (3.37).

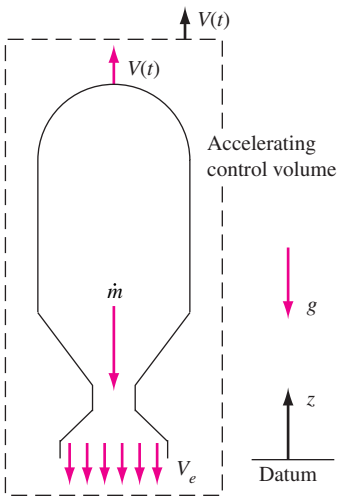

E3.12

EXAMPLE 3.12

A classic example of an accelerating control volume is a rocket moving straight up, as in Fig. E3.12. Let the initial mass be M_0, and assume a steady exhaust mass flow $\dot{m}$ and exhaust velocity V_e relative to the rocket, as shown. If the flow pattern within the rocket motor is steady and air drag is neglected, derive the differential equation of vertical rocket motion $V(t)$ and integrate using the initial condition $V = 0$ at $t = 0$.

Solution

The appropriate control volume in Fig. E3.12 encloses the rocket, cuts through the exit jet, and accelerates upward at rocket speed $V(t)$. The z-momentum equation (3.49) becomes

$$\sum F_z - \int a_{rel}\, dm = \frac{d}{dt}\left(\int_{CV} w\, d\dot{m}\right) + (\dot{m}w)_e$$

or $$-mg - m\frac{dV}{dt} = 0 + \dot{m}(-V_e) \qquad \text{with} \quad m = m(t) = M_0 - \dot{m}t$$

The term $a_{rel} = dV/dt$ of the rocket. The control volume integral vanishes because of the steady rocket flow conditions. Separate the variables and integrate, assuming $V = 0$ at $t = 0$:

$$\int_0^V dV = \dot{m}\, V_e \int_0^t \frac{dt}{M_0 - \dot{m}t} - g\int_0^t dt \quad \text{or} \quad V(t) = -V_e \ln\left(1 - \frac{\dot{m}t}{M_0}\right) - gt \qquad \textit{Ans.}$$

This is a classic approximate formula in rocket dynamics. The first term is positive and, if the fuel mass burned is a large fraction of initial mass, the final rocket velocity can exceed V_e.

3.5 The Angular Momentum Theorem[14]

A control volume analysis can be applied to the angular momentum relation, Eq. (3.3), by letting our dummy variable **B** be the angular-momentum vector **H**. However, since the system considered here is typically a group of nonrigid fluid particles of variable velocity, the concept of mass moment of inertia is of no help, and we have to calculate the instantaneous angular momentum by integration over the elemental masses dm. If O is the point about which moments are desired, the angular momentum about O is given by

$$\mathbf{H}_o = \int_{syst} (\mathbf{r} \times \mathbf{V})\, dm \tag{3.51}$$

[14]This section may be omitted without loss of continuity.

whi02172_ch03.qxd 25/10/02 6:44 PM Page 167 Sahuja 79:PQ240:whi02172_combined:PQ240-03:whi02172_ch03_Repro:

where **r** is the position vector from 0 to the elemental mass dm and **V** is the velocity of that element. The amount of angular momentum per unit mass is thus seen to be

$$\beta = \frac{d\mathbf{H}_o}{dm} = \mathbf{r} \times \mathbf{V}$$

The Reynolds transport theorem (3.16) then tells us that

$$\left.\frac{d\mathbf{H}_o}{dt}\right|_{\text{syst}} = \frac{d}{dt}\left[\int_{\text{CV}} (\mathbf{r} \times \mathbf{V})\rho \, d\mathcal{V}\right] + \int_{\text{CS}} (\mathbf{r} \times \mathbf{V})\rho(\mathbf{V}_r \cdot \mathbf{n}) \, dA \tag{3.52}$$

for the most general case of a deformable control volume. But from the angular momentum theorem (3.3), this must equal the sum of all the moments about point O applied to the control volume

$$\frac{d\mathbf{H}_o}{dt} = \sum \mathbf{M}_o = \sum (\mathbf{r} \times \mathbf{F})_o$$

Note that the total moment equals the summation of moments of all applied forces about point O. Recall, however, that this law, like Newton's law (3.2), assumes that the particle velocity **V** is relative to an *inertial* coordinate system. If not, the moments about point O of the relative acceleration terms $\mathbf{a}_{\text{rel}}$ in Eq. (3.49) must also be included:

$$\sum \mathbf{M}_o = \sum (\mathbf{r} \times \mathbf{F})_o - \int_{\text{CV}} (\mathbf{r} \times \mathbf{a}_{\text{rel}}) \, dm \tag{3.53}$$

where the four terms constituting $\mathbf{a}_{\text{rel}}$ are given in Eq. (3.49). Thus the most general case of the angular momentum theorem is for a deformable control volume associated with a noninertial coordinate system. We combine Eqs. (3.52) and (3.53) to obtain

$$\sum (\mathbf{r} \times \mathbf{F})_o - \int_{\text{CV}} (\mathbf{r} \times \mathbf{a}_{\text{rel}}) \, dm = \frac{d}{dt}\left[\int_{\text{CV}} (\mathbf{r} \times \mathbf{V})\rho \, d\mathcal{V}\right] + \int_{\text{CS}} (\mathbf{r} \times \mathbf{V})\rho(\mathbf{V}_r \cdot \mathbf{n}) \, dA \tag{3.54}$$

For a nondeformable inertial control volume, this reduces to

$$\boxed{\sum \mathbf{M}_0 = \frac{\partial}{\partial t}\left[\int_{\text{CV}} (\mathbf{r} \times \mathbf{V})\rho \, d\mathcal{V}\right] + \int_{\text{CS}} (\mathbf{r} \times \mathbf{V})\rho(\mathbf{V} \cdot \mathbf{n}) \, dA} \tag{3.55}$$

Further, if there are only one-dimensional inlets and exits, the angular momentum flux terms evaluated on the control surface become

$$\int_{\text{CS}} (\mathbf{r} \times \mathbf{V})\rho(\mathbf{V} \cdot \mathbf{n}) \, dA = \sum (\mathbf{r} \times \mathbf{V})_{\text{out}} \dot{m}_{\text{out}} - \sum (\mathbf{r} \times \mathbf{V})_{\text{in}} \dot{m}_{\text{in}} \tag{3.56}$$

Although at this stage the angular momentum theorem can be considered a supplementary topic, it has direct application to many important fluid flow problems involving torques or moments. A particularly important case is the analysis of rotating fluid flow devices, usually called *turbomachines* (Chap. 11).

whi02172_ch03.qxd 25/10/02 6:44 PM Page 168 Sahuja 79:PQ240:whi02172_combined:PQ240-03:whi02172_ch03_Repro:

EXAMPLE 3.13

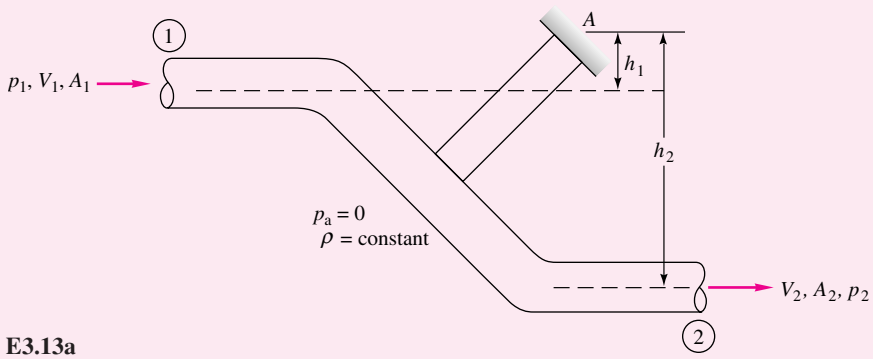

As shown in Fig. E3.13*a*, a pipe bend is supported at point A and connected to a flow system by flexible couplings at sections 1 and 2. The fluid is incompressible, and ambient pressure p_a is zero. (*a*) Find an expression for the torque T that must be resisted by the support at A, in terms of the flow properties at sections 1 and 2 and the distances h_1 and h_2. (*b*) Compute this torque if $D_1 = D_2 = 3$ in, $p_1 = 100$ lbf/in^2 gage, $p_2 = 80$ lbf/in^2 gage, $V_1 = 40$ ft/s, $h_1 = 2$ in, $h_2 = 10$ in, and $\rho = 1.94$ slugs/ft^3.

E3.13a

Solution

Part (a)

The control volume chosen in Fig. E3.13*b* cuts through sections 1 and 2 and through the support at A, where the torque T_A is desired. The flexible couplings description specifies that there is no torque at either section 1 or 2, and so the cuts there expose no moments. For the angular momentum terms $\mathbf{r} \times \mathbf{V}$, $\mathbf{r}$ should be taken from point A to sections 1 and 2. Note that the gage pressure forces p_1A_1 and p_2A_2 both have moments about A. Equation (3.55) with one-dimensional flux terms becomes

$$\sum \mathbf{M}_A = \mathbf{T}_A + \mathbf{r}_1 \times (-p_1A_1\mathbf{n}_1) + \mathbf{r}_2 \times (-p_2A_2\mathbf{n}_2)$$
$$= (\mathbf{r}_2 \times \mathbf{V}_2)(+\dot{m}_{\text{out}}) + (\mathbf{r}_1 \times \mathbf{V}_1)(-\dot{m}_{\text{in}}) \qquad (1)$$

Figure E3.13*c* shows that all the cross products are associated with either $r_1 \sin\theta_1 = h_1$ or $r_2 \sin\theta_2 = h_2$, the perpendicular distances from point A to the pipe axes at 1 and 2. Remember that $\dot{m}_{\text{in}} = \dot{m}_{\text{out}}$ from the steady flow continuity relation. In terms of counterclockwise moments, Eq. (1) then becomes

$$T_A + p_1A_1h_1 - p_2A_2h_2 = \dot{m}(h_2V_2 - h_1V_1) \qquad (2)$$

Rewriting this, we find the desired torque to be

$$T_A = h_2(p_2A_2 + \dot{m}V_2) - h_1(p_1A_1 + \dot{m}V_1) \qquad \textit{Ans. (a)} \ (3)$$

counterclockwise. The quantities p_1 and p_2 are gage pressures. Note that this result is independent of the shape of the pipe bend and varies only with the properties at sections 1 and 2 and the distances h_1 and h_2.[15]

[15]Indirectly, the pipe bend shape probably affects the pressure change from p_1 to p_2.

whi02172_ch03.qxd 25/10/02 6:44 PM Page 169 Sahuja 79:PQ240:whi02172_combined:PQ240-03:whi02172_ch03_Repro:

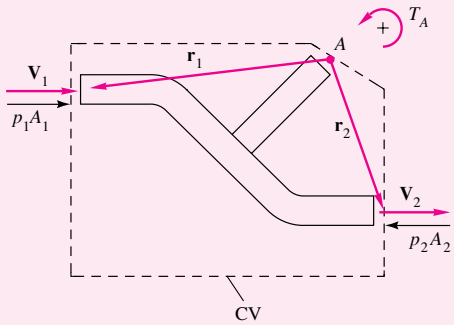

E3.13b

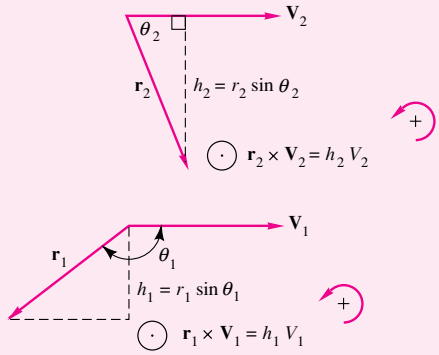

E3.13c

Part (b) For the numerical example, convert all data to BG units:

$$D_1 = D_2 = 3 \text{ in} = 0.25 \text{ ft} \quad p_1 = 100\,\frac{\text{lbf}}{\text{in}^2} = 14{,}400\,\frac{\text{lbf}}{\text{ft}^2} \quad p_2 = 80\,\frac{\text{lbf}}{\text{in}^2} = 11{,}520\,\frac{\text{lbf}}{\text{ft}^2}$$

$$h_1 = 2 \text{ in} = \frac{2}{12}\text{ ft} \quad h_2 = 10 \text{ in} = \frac{10}{12}\text{ ft} \quad \rho = 1.94\,\frac{\text{slug}}{\text{ft}^3}$$

The inlet and exit areas are the same, $A_1 = A_2 = (\pi/4)(0.25 \text{ ft})^2 = 0.0491 \text{ ft}^2$. Since the density is constant, we conclude from mass conservation, $\rho A_1 V_1 = \rho A_2 V_2$, that $V_1 = V_2 = 40$ ft/s. The mass flow is

$$\dot{m} = \rho A_1 V_1 = \left(1.94\,\frac{\text{slug}}{\text{ft}^3}\right)(0.0491 \text{ ft}^2)\left(40\,\frac{\text{ft}}{\text{s}}\right) = 3.81\,\frac{\text{slug}}{\text{s}}$$

- *Evaluation of the torque:* The data can now be substituted into Eq. (3):

$$T_A = \left(\frac{10}{12}\text{ ft}\right)\left[\left(11{,}520\,\frac{\text{lbf}}{\text{ft}^2}\right)(0.0491 \text{ ft}^2) + \left(3.81\,\frac{\text{slug}}{\text{s}}\right)\left(40\,\frac{\text{ft}}{\text{s}}\right)\right]$$
$$- \left(\frac{2}{12}\text{ ft}\right)\left[\left(14{,}400\,\frac{\text{lbf}}{\text{ft}^2}\right)(0.0491 \text{ ft}^2) + \left(3.81\,\frac{\text{slug}}{\text{s}}\right)\left(40\,\frac{\text{ft}}{\text{s}}\right)\right]$$
$$= 598 \text{ ft}\cdot\text{lbf} - 143 \text{ ft}\cdot\text{lbf} = 455 \text{ ft}\cdot\text{lbf counterclockwise} \qquad \textit{Ans. (b)}$$

- *Comments:* The use of standard BG units is crucial when combining dissimilar terms, such as pressure times area and mass flow times velocity, into proper additive units for a numerical solution.

EXAMPLE 3.14

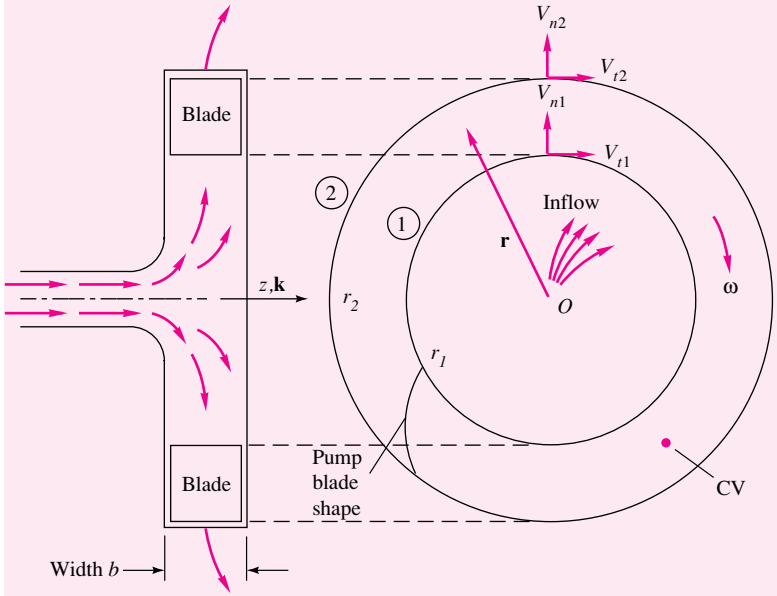

Fig. 3.13 Schematic of a simplified centrifugal pump.

Figure 3.13 shows a schematic of a centrifugal pump. The fluid enters axially and passes through the pump blades, which rotate at angular velocity ω; the velocity of the fluid is changed from V_1 to V_2 and its pressure from p_1 to p_2. (*a*) Find an expression for the torque T_o that must be applied to these blades to maintain this flow. (*b*) The power supplied to the pump would be $P = \omega T_o$. To illustrate numerically, suppose $r_1 = 0.2$ m, $r_2 = 0.5$ m, and $b = 0.15$ m. Let the pump rotate at 600 r/min and deliver water at 2.5 m^3/s with a density of 1000 kg/m^3. Compute the torque and power supplied.

whi02172_ch03.qxd 25/10/02 6:44 PM Page 170 Sahuja 79:PQ240:whi02172_combined:PQ240-03:whi02172_ch03_Repro:

Solution

Part (a)

The control volume is chosen to be the annular region between sections 1 and 2 where the flow passes through the pump blades (see Fig. 3.13). The flow is steady and assumed incompressible. The contribution of pressure to the torque about axis O is zero since the pressure forces at 1 and 2 act radially through O. Equation (3.55) becomes

$$\sum \mathbf{M}_o = \mathbf{T}_o = (\mathbf{r}_2 \times \mathbf{V}_2)\dot{m}_{\text{out}} - (\boldsymbol{r}_1 \times \boldsymbol{V}_1)\dot{m}_{\text{in}} \tag{1}$$

where steady flow continuity tells us that

$$\dot{m}_{\text{in}} = \rho V_{n1} 2\pi r_1 b = \dot{m}_{\text{out}} = \rho V_{n2} \pi r_2 b = \rho Q$$

The cross product $\mathbf{r} \times \mathbf{V}$ is found to be clockwise about O at both sections:

$$\mathbf{r}_2 \times \mathbf{V}_2 = r_2 V_{t2} \sin 90° \, \mathbf{k} = r_2 V_{t2} \boldsymbol{k} \qquad \text{clockwise}$$

$$\mathbf{r}_1 \times \mathbf{V}_1 = r_1 V_{t1} \mathbf{k} \qquad \text{clockwise}$$

Equation (1) thus becomes the desired formula for torque:

$$T_o = \rho Q (r_2 V_{t2} - r_1 V_{t1}) \boldsymbol{k} \qquad \text{clockwise} \qquad \textit{Ans. (a)} \quad (2a)$$

This relation is called *Euler's turbine formula*. In an idealized pump, the inlet and outlet tangential velocities would match the blade rotational speeds $V_{t1} = \omega r_1$ and $V_{t2} = \omega r_2$. Then the formula for torque supplied becomes

$$T_o = \rho Q \omega (r_2^2 - r_1^2) \qquad \text{clockwise} \tag{2b}$$

whi02172_ch03.qxd 25/10/02 6:44 PM Page 171 Sahuja 79:PQ240:whi02172_combined:PQ240-03:whi02172_ch03_Repro:

Part (b)

Convert ω to $600(2\pi/60) = 62.8$ rad/s. The normal velocities are not needed here but follow from the flow rate

$$V_{n1} = \frac{Q}{2\pi r_1 b} = \frac{2.5\ \text{m}^3/\text{s}}{2\pi(0.2\ \text{m})(0.15\ \text{m})} = 13.3\ \text{m/s}$$

$$V_{n2} = \frac{Q}{2\pi r_2 b} = \frac{2.5}{2\pi(0.5)(0.15)} = 5.3\ \text{m/s}$$

For the idealized inlet and outlet, tangential velocity equals tip speed:

$$V_{t1} = \omega r_1 = (62.8\ \text{rad/s})(0.2\ \text{m}) = 12.6\ \text{m/s}$$

$$V_{t2} = \omega r_2 = 62.8(0.5) = 31.4\ \text{m/s}$$

Equation (2*a*) predicts the required torque to be

$$T_o = (1000\ \text{kg/m}^3)(2.5\ \text{m}^3/\text{s})[(0.5\ \text{m})(31.4\ \text{m/s}) - (0.2\ \text{m})(12.6\ \text{m/s})]$$
$$= 33{,}000\ (\text{kg}\cdot\text{m}^2)/\text{s}^2 = 33{,}000\ \text{N}\cdot\text{m} \qquad \textit{Ans.}$$

The power required is

$$P = \omega T_o = (62.8\ \text{rad/s})(33{,}000\ \text{N}\cdot\text{m}) = 2{,}070{,}000\ (\text{N}\cdot\text{m})/\text{s}$$
$$= 2.07\ \text{MW}\ (2780\ \text{hp}) \qquad \textit{Ans.}$$

In actual practice the tangential velocities are considerably less than the impeller-tip speeds, and the design power requirements for this pump may be only 1 MW or less.

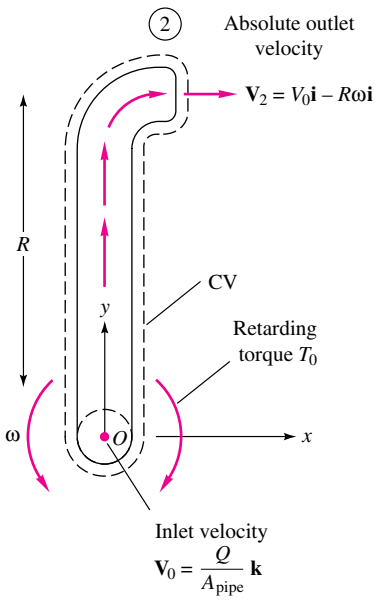

Fig. 3.14 View from above of a single arm of a rotating lawn sprinkler.

EXAMPLE 3.15

Figure 3.14 shows a lawn sprinkler arm viewed from above. The arm rotates about O at constant angular velocity ω. The volume flux entering the arm at O is Q, and the fluid is incompressible. There is a retarding torque at O, due to bearing friction, of amount $-T_o\mathbf{k}$. Find an expression for the rotation ω in terms of the arm and flow properties.

Solution

The entering velocity is $V_0\mathbf{k}$, where $V_0 = Q/A_{\text{pipe}}$. Equation (3.55) applies to the control volume sketched in Fig. 3.14 only if $\mathbf{V}$ is the absolute velocity relative to an inertial frame. Thus the exit velocity at section 2 is

$$\mathbf{V}_2 = V_0\mathbf{i} - R\omega\mathbf{i}$$

Equation (3.55) then predicts that, for steady flow,

$$\sum \mathbf{M}_o = -T_o\mathbf{k} = (\mathbf{r}_2 \times \mathbf{V}_2)\dot{m}_{\text{out}} - (\mathbf{r}_1 \times \mathbf{V}_1)\dot{m}_{\text{in}} \qquad (1)$$

where, from continuity, $\dot{m}_{\text{out}} = \dot{m}_{\text{in}} = \rho Q$. The cross products with reference to point O are

$$\mathbf{r}_2 \times \mathbf{V}_2 = R\mathbf{j} \times (V_0 - R\omega)\mathbf{i} = (R^2\omega - RV_0)\mathbf{k}$$

$$\mathbf{r}_1 \times \mathbf{V}_1 = 0\mathbf{j} \times V_0\mathbf{k} = 0$$

whi02172_ch03.qxd 25/10/02 6:44 PM Page 172 Sahuja 79:PQ240:whi02172_combined:PQ240-03:whi02172_ch03_Repro:

Equation (1) thus becomes

$$-T_o\mathbf{k} = \rho Q(R^2\omega - RV_0)\mathbf{k}$$

$$\omega = \frac{V_o}{R} - \frac{T_o}{\rho Q R^2} \qquad \textit{Ans.}$$

The result may surprise you: Even if the retarding torque T_o is negligible, the arm rotational speed is limited to the value V_0/R imposed by the outlet speed and the arm length.

3.6 The Energy Equation[16]

As our fourth and final basic law, we apply the Reynolds transport theorem (3.12) to the first law of thermodynamics, Eq. (3.5). The dummy variable B becomes energy E, and the energy per unit mass is $\beta = dE/dm = e$. Equation (3.5) can then be written for a fixed control volume as follows:[17]

$$\frac{dQ}{dt} - \frac{dW}{dt} = \frac{dE}{dt} = \frac{d}{dt}\left(\int_{\text{CV}} e\rho\, d\mathcal{V}\right) + \int_{\text{CS}} e\rho(\mathbf{V}\cdot\mathbf{n})\, dA \tag{3.57}$$

Recall that positive Q denotes heat added to the system and positive W denotes work done by the system.

The system energy per unit mass e may be of several types:

$$e = e_{\text{internal}} + e_{\text{kinetic}} + e_{\text{potential}} + e_{\text{other}}$$

where e_{other} could encompass chemical reactions, nuclear reactions, and electrostatic or magnetic field effects. We neglect e_{other} here and consider only the first three terms as discussed in Eq. (1.9), with z defined as "up":

$$e = \hat{u} + \tfrac{1}{2}V^2 + gz \tag{3.58}$$

The heat and work terms could be examined in detail. If this were a heat transfer book, dQ/dT would be broken down into conduction, convection, and radiation effects and whole chapters written on each (see, for example, Ref. 3). Here we leave the term untouched and consider it only occasionally.

Using for convenience the overdot to denote the time derivative, we divide the work term into three parts:

$$\dot{W} = \dot{W}_{\text{shaft}} + \dot{W}_{\text{press}} + \dot{W}_{\text{viscous stresses}} = \dot{W}_s + \dot{W}_p + \dot{W}_v$$

The work of gravitational forces has already been included as potential energy in Eq. (3.58). Other types of work, such as those due to electromagnetic forces, are excluded here.

The shaft work isolates the portion of the work that is deliberately done by a machine (pump impeller, fan blade, piston, or the like) protruding through the control

[16]This section should be read for information and enrichment even if you lack formal background in thermodynamics.

[17]The energy equation for a deformable control volume is rather complicated and is not discussed here. See Refs. 4 and 5 for further details.

whi02172_ch03.qxd 25/10/02 6:44 PM Page 173 Sahuja 79:PQ240:whi02172_combined:PQ240-03:whi02172_ch03_Repro:

surface into the control volume. No further specification other than $\dot{W}_s$ is desired at this point, but calculations of the work done by turbomachines will be performed in Chap. 11.

The rate of work $\dot{W}_p$ done by pressure forces occurs at the surface only; all work on internal portions of the material in the control volume is by equal and opposite forces and is self-canceling. The pressure work equals the pressure force on a small surface element dA times the normal velocity component into the control volume:

$$d\dot{W}_p = -(p\,dA)V_{n,\,\text{in}} = -p(-\mathbf{V}\cdot\mathbf{n})\,dA$$

The total pressure work is the integral over the control surface:

$$\dot{W}_p = \int_{\text{CS}} p(\mathbf{V}\cdot\mathbf{n})\,dA \tag{3.59}$$

A cautionary remark: If part of the control surface is the surface of a machine part, we prefer to delegate that portion of the pressure to the *shaft work* term $\dot{W}_s$, not to $\dot{W}_p$, which is primarily meant to isolate the fluid flow pressure work terms.

Finally, the shear work due to viscous stresses occurs at the control surface and consists of the product of each viscous stress (one normal and two tangential) and the respective velocity component:

$$d\dot{W}_\upsilon = -\boldsymbol{\tau}\cdot\mathbf{V}\,dA$$

or

$$\dot{W}_\upsilon = -\int_{\text{CS}} \boldsymbol{\tau}\cdot\mathbf{V}\,dA \tag{3.60}$$

where $\boldsymbol{\tau}$ is the stress vector on the elemental surface dA. This term may vanish or be negligible according to the particular type of surface at that part of the control volume:

Solid surface. For all parts of the control surface that are solid confining walls, $\mathbf{V} = 0$ from the viscous no-slip condition; hence $\dot{W}_\upsilon$ = zero identically.

Surface of a machine. Here the viscous work is contributed by the machine, and so we absorb this work in the term $\dot{W}_s$.

An inlet or outlet. At an inlet or outlet, the flow is approximately normal to the element dA; hence the only viscous work term comes from the normal stress $\tau_{nn}V_n\,dA$. Since viscous normal stresses are extremely small in all but rare cases, such as the interior of a shock wave, it is customary to neglect viscous work at inlets and outlets of the control volume.

Streamline surface. If the control surface is a streamline such as the upper curve in the boundary layer analysis of Fig. 3.11, the viscous work term must be evaluated and retained if shear stresses are significant along this line. In the particular case of Fig. 3.11, the streamline is outside the boundary layer, and viscous work is negligible.

The net result of this discussion is that the rate-of-work term in Eq. (3.57) consists essentially of

$$\dot{W} = \dot{W}_s + \int_{\text{CS}} p(\mathbf{V}\cdot\mathbf{n})\,dA - \int_{\text{CS}} (\boldsymbol{\tau}\cdot\mathbf{V})_{ss}\,dA \tag{3.61}$$

whi02172_ch03.qxd 25/10/02 6:44 PM Page 174 Sahuja 79:PQ240:whi02172_combined:PQ240-03:whi02172_ch03_Repro:

where the subscript *SS* stands for stream surface. When we introduce (3.61) and (3.58) into (3.57), we find that the pressure work term can be combined with the energy flux term since both involve surface integrals of $\mathbf{V} \cdot \mathbf{n}$. The control volume energy equation thus becomes

$$\dot{Q} - \dot{W}_s - \dot{W}_v = \frac{\partial}{\partial t}\left(\int_{CV} e\rho \, d\mathcal{V}\right) + \int_{CS}\left(e + \frac{p}{\rho}\right)\rho(\mathbf{V} \cdot \mathbf{n}) \, dA \tag{3.62}$$

Using e from (3.58), we see that the enthalpy $\hat{h} = \hat{u} + p/\rho$ occurs in the control surface integral. The final general form for the energy equation for a fixed control volume becomes

$$\boxed{\dot{Q} - \dot{W}_s - \dot{W}_v = \frac{\partial}{\partial t}\left[\int_{CV}\left(\hat{u} + \tfrac{1}{2}V^2 + gz\right)\rho d\mathcal{V}\right] + \int_{CS}\left(\hat{h} + \tfrac{1}{2}V^2 + gz\right)\rho(\mathbf{V} \cdot \mathbf{n}) \, dA} \tag{3.63}$$

As mentioned, the shear work term $\dot{W}_v$ is rarely important.

One-Dimensional Energy-Flux Terms

If the control volume has a series of one-dimensional inlets and outlets, as in Fig. 3.6, the surface integral in (3.63) reduces to a summation of outlet fluxes minus inlet fluxes:

$$\int_{CS} (\hat{h} + \tfrac{1}{2}V^2 + gz)\rho(\mathbf{V} \cdot \mathbf{n}) \, dA$$
$$= \sum (\hat{h} + \tfrac{1}{2}V^2 + gz)_{out}\dot{m}_{out} - \sum (\hat{h} + \tfrac{1}{2}V^2 + gz)_{in}\dot{m}_{in} \tag{3.64}$$

where the values of $\hat{h}$, $\frac{1}{2}V^2$, and gz are taken to be averages over each cross section.

EXAMPLE 3.16

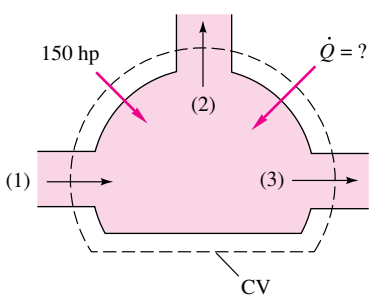

A steady flow machine (Fig. E3.16) takes in air at section 1 and discharges it at sections 2 and 3. The properties at each section are as follows:

Section	A, ft^2	Q, ft^3/s	T, °F	p, lbf/in^2 abs	z, ft
1	0.4	100	70	20	1.0
2	1.0	40	100	30	4.0
3	0.25	50	200	?	1.5

Work is provided to the machine at the rate of 150 hp. Find the pressure p_3 in lbf/in^2 absolute and the heat transfer $\dot{Q}$ in Btu/s. Assume that air is a perfect gas with $R = 1716$ and $c_p = 6003$ ft · lbf/(slug · °R).

E3.16

Solution

- *System sketch:* Figure E3.16 shows inlet 1 (negative flux) and outlets 2 and 3 (positive fluxes).

whi02172_ch03.qxd 25/10/02 6:44 PM Page 175 Sahuja 79:PQ240:whi02172_combined:PQ240-03:whi02172_ch03_Repro:

- *Assumptions:* Steady flow, one-dimensional inlets and outlets, ideal gas, negligible shear work. The flow is *not* incompressible. Note that $Q_1 \neq Q_2 + Q_3$ because the densities are different.
- *Approach:* Evaluate the velocities and densities and enthalpies and substitute into Eq. (3.63). Use BG units for all properties, including the pressures. With Q_i given, we evaluate $V_i = Q_i/A_i$:

$$V_1 = \frac{Q_1}{A_1} = \frac{100\ \text{ft}^3/\text{s}}{0.4\ \text{ft}^2} = 250\,\frac{\text{ft}}{\text{s}} \qquad V_2 = \frac{40\ \text{ft}^3/\text{s}}{1.0\ \text{ft}^2} = 40\,\frac{\text{ft}}{\text{s}} \qquad V_3 = \frac{50\ \text{ft}^3/\text{s}}{0.25\ \text{ft}^2} = 200\,\frac{\text{ft}}{\text{s}}$$

The densities at sections 1 and 2 follow from the ideal gas law:

$$\rho_1 = \frac{p_1}{RT_1} = \frac{(20 \times 144)\ \text{lbf/ft}^2}{[1716\ \text{ft} - \text{lbf/(slug°R)}][(70 + 460)°\text{R}]} = 0.00317\,\frac{\text{slug}}{\text{ft}^3}$$

$$\rho_2 = \frac{(30 \times 144)}{(1716)(100 + 460)} = 0.00450\,\frac{\text{slug}}{\text{ft}^3}$$

However, p_3 is unknown, so how do we find ρ_3? Use the steady flow continuity relation:

$$\dot{m}_1 = \dot{m}_2 + \dot{m}_3 \qquad \text{or} \qquad \rho_1 Q_1 = \rho_2 Q_2 + \rho_3 Q_3 \tag{1}$$

$$\left(0.00317\,\frac{\text{slug}}{\text{ft}^3}\right)\left(100\,\frac{\text{ft}^3}{\text{s}}\right) = 0.00450(40) + \rho_3(50) \quad \text{solve for } \rho_3 = 0.00274\,\frac{\text{slug}}{\text{ft}^3}$$

Knowing ρ_3 enables us to find p_3 from the ideal-gas law:

$$p_3 = \rho_3 R T_3 = \left(0.00274\,\frac{\text{slug}}{\text{ft}^3}\right)\left(1716\,\frac{\text{ft} - \text{lbf}}{\text{slug °R}}\right)(200 + 460°\text{R}) = 3100\,\frac{\text{lbf}}{\text{ft}^2} = 21.5\,\frac{\text{lbf}}{\text{in}^2} \quad \textit{Ans.}$$

- *Final solution steps:* For an ideal gas, simply approximate enthalpies as $h_i = c_p T_i$. The shaft work is *negative* (into the control volume) and viscous work is neglected for this solid-wall machine:

$$\dot{W}_v \approx 0 \qquad \dot{W}_s = (-150\ \text{hp})\left(550\,\frac{\text{ft} - \text{lbf}}{\text{s} - \text{hp}}\right) = -82{,}500\,\frac{\text{ft} - \text{lbf}}{\text{s}} \quad (\text{work } \textit{on} \text{ the system})$$

For steady flow, the volume integral in Eq. (3.63) vanishes, and the energy equation becomes

$$\dot{Q} - \dot{W}_s = -\dot{m}_1(c_pT_1 + \tfrac{1}{2}V_1^2 + gz_1) + \dot{m}_2(c_pT_2 + \tfrac{1}{2}V_2^2 + gz_2) + \dot{m}_3(c_pT_3 + \tfrac{1}{2}V_3^2 + gz_3) \tag{2}$$

From our continuity calculations in Eq. (1) above, the mass flows are

$$\dot{m}_1 = \rho_1 Q_1 = (0.00317)(100) = 0.317\,\frac{\text{slug}}{\text{s}} \qquad \dot{m}_2 = \rho_2 Q_2 = 0.180\,\frac{\text{slug}}{\text{s}}$$

$$\dot{m}_3 = \rho_3 Q_3 = 0.137\,\frac{\text{slug}}{\text{s}}$$

It is instructive to separate the flux terms in the energy equation (2) for examination:

$$\begin{aligned}\text{Enthalpy flux} &= c_p(-\dot{m}_1T_1 + \dot{m}_2T_2 + \dot{m}_3T_3)\\ &= (6003)[(-0.317)(530) + (0.180)(560) + (0.137)(660)]\\ &= -1{,}009{,}000 + 605{,}000 + 543{,}000 \approx +139{,}000\ \text{ft} - \text{lbf/s}\end{aligned}$$

$$\begin{aligned}\text{Kinetic} - \text{energy flux} &= \tfrac{1}{2}(-\dot{m}_1V_1^2 + \dot{m}_2V_2^2 + \dot{m}_3V_3^2)\\ &= \tfrac{1}{2}[-0.317(250)^2 + (0.180)(40)^2 + (0.137)(200)^2]\\ &= -9900 + 140 + 2740 \approx -7000\ \text{ft} - \text{lbf/s}\end{aligned}$$

whi02172_ch03.qxd 25/10/02 6:44 PM Page 176 Sahuja 79:PQ240:whi02172_combined:PQ240-03:whi02172_ch03_Repro:

$$\begin{aligned}\text{Potential} - \text{energy flux} &= g(-\dot{m}_1 z_1 + \dot{m}_2 z_2 + \dot{m}_3 z_3)\\ &= (32.2)[-0.317(1.0) + 0.180(4.0) + 0.137(1.5)]\\ &= -10 + 23 + 7 \approx +20 \text{ ft} - \text{lbf/s}\end{aligned}$$

Equation (2) may now be evaluated for the heat transfer:

$$\dot{Q} - (-82{,}500) = 139{,}000 - 7{,}000 + 20$$

or

$$\dot{Q} \approx \left(+49{,}520\,\frac{\text{ft} - \text{lbf}}{\text{s}}\right)\left(\frac{1\text{ Btu}}{778.2\text{ ft} - \text{lbf}}\right) = +64\,\frac{\text{Btu}}{\text{s}} \qquad \textit{Ans.}$$

- *Comments:* The heat transfer is positive, which means *into* the control volume. It is typical of gas flows that potential energy flux is negligible, enthalpy flux is dominant, and kinetic energy flux is small unless the velocities are very high (that is, high subsonic or supersonic).

The Steady Flow Energy Equation

For steady flow with one inlet and one outlet, both assumed one-dimensional, Eq. (3.63) reduces to a celebrated relation used in many engineering analyses. Let section 1 be the inlet and section 2 the outlet. Then

$$\dot{Q} - \dot{W}_s - \dot{W}_v = \dot{m}_1(\hat{h}_1 + \tfrac{1}{2}V_1^2 + gz_1) + \dot{m}_2(\hat{h}_2 + \tfrac{1}{2}V_2^2 + gz_2) \tag{3.65}$$

But, from continuity, $\dot{m}_1 = \dot{m}_2 = \dot{m}$, and we can rearrange (3.65) as follows:

$$\hat{h}_1 + \tfrac{1}{2}V_1^2 + gz_1 = (\hat{h}_2 + \tfrac{1}{2}V_2^2 + gz_2) - q + w_s + w_v \tag{3.66}$$

where $q = \dot{Q}/\dot{m} = dQ/dm$, the heat transferred to the fluid per unit mass. Similarly, $w_s = W_s/\dot{m} = dW_s/dm$ and $w_v = \dot{W}_v/\dot{m} = dW_v/dm$. Equation (3.66) is a general form of the *steady flow energy equation*, which states that the upstream *stagnation enthalpy* $H_1 = (h + \frac{1}{2}V^2 + gz)_1$ differs from the downstream value H_2 only if there is heat transfer, shaft work, or viscous work as the fluid passes between sections 1 and 2. Recall that q is positive if heat is added to the control volume and that w_s and w_v are positive if work is done by the fluid on the surroundings.

Each term in Eq. (3.66) has the dimensions of energy per unit mass, or velocity squared, which is a form commonly used by mechanical engineers. If we divide through by g, each term becomes a length, or head, which is a form preferred by civil engineers. The traditional symbol for head is h, which we do not wish to confuse with enthalpy. Therefore we use internal energy in rewriting the head form of the energy relation:

$$\frac{p_1}{\gamma} + \frac{\hat{u}_1}{g} + \frac{V_1^2}{2g} + z_1 = \frac{p_2}{\gamma} + \frac{\hat{u}_2}{g} + \frac{V_1^2}{2g} + z_2 - h_q + h_s + h_v \tag{3.67}$$

where $h_q = q/g$, $h_s = w_s/g$, and $h_v = w_u/g$ are the head forms of the heat added, shaft work done, and viscous work done, respectively. The term p/γ is called *pressure head* and the term $V^2/2g$ is denoted as *velocity head*.

Friction and Shaft Work in Low-Speed Flow

A common application of the steady flow energy equation is for low-speed (incompressible) flow through a pipe or duct. A pump or turbine may be included in the

whi02172_ch03.qxd 25/10/02 6:44 PM Page 177 Sahuja 79:PQ240:whi02172_combined:PQ240-03:whi02172_ch03_Repro:

pipe system. The pipe and machine walls are solid, so the viscous work is zero. Equation (3.67) may be written as

$$\left(\frac{p_1}{\gamma} + \frac{V_1^2}{2g} + z_1\right) = \left(\frac{p_2}{\gamma} + \frac{V_2^2}{2g} + z_2\right) + \frac{\hat{u}_2 - \hat{u}_1 - q}{g} \tag{3.68}$$

Every term in this equation is a length, or *head*. The terms in parentheses are the upstream (1) and downstream (2) values of the useful or *available head* or *total head* or the flow, denoted by h_0. The last term on the right is the difference $(h_{01} - h_{02})$, which can include pump head input, turbine head extraction, and the friction head loss h_f, always *positive*. Thus, in incompressible flow with one inlet and one outlet, we may write

$$\boxed{\left(\frac{p}{\gamma} + \frac{V^2}{2g} + z\right)_{\text{in}} = \left(\frac{p}{\gamma} + \frac{V^2}{2g} + z\right)_{\text{out}} + h_{\text{friction}} - h_{\text{pump}} + h_{\text{turbine}}} \tag{3.69}$$

Most of our internal flow problems will be solved with the aid of Eq. (3.69). The h terms are all positive; that is, friction loss is always positive in real (viscous) flows, a pump adds energy (increases the left-hand side), and a turbine extracts energy from the flow. If h_p and/or h_t are included, the pump and/or turbine must lie *between* points 1 and 2. In Chaps. 5 and 6 we shall develop methods of correlating h_f losses with flow parameters in pipes, valves, fittings, and other internal flow devices.

EXAMPLE 3.17

Gasoline at 20°C is pumped through a smooth 12-cm-diameter pipe 10 km long, at a flow rate of 75 m^3/h (330 gal/min). The inlet is fed by a pump at an absolute pressure of 24 atm. The exit is at standard atmospheric pressure and is 150 m higher. Estimate the frictional head loss h_f, and compare it to the velocity head of the flow $V^2/(2g)$. (These numbers are quite realistic for liquid flow through long pipelines.)

Solution

- *Property values:* From Table A.3 for gasoline at 20°C, $\rho = 680$ kg/m^3, or $\gamma = (680)(9.81) = 6670$ N/m^3.
- *Assumptions:* Steady flow. No shaft work, thus $h_p = h_t = 0$. If $z_1 = 0$, then $z_2 = 150$ m.
- *Approach:* Find the velocity and the velocity head. These are needed for comparison. Then evaluate the friction loss from Eq. (3.69).
- *Solution steps:* Since the pipe diameter is constant, the average velocity is the same everywhere:

$$V_{\text{in}} = V_{\text{out}} = \frac{Q}{A} = \frac{Q}{(\pi/4)D^2} = \frac{(75\ \text{m}^3/\text{h})/(3600\ \text{s/h})}{(\pi/4)(0.12\ \text{m})^2} \approx 1.84\ \frac{\text{m}}{\text{s}}$$

$$\text{Velocity head} = \frac{V^2}{2g} = \frac{(1.84\ \text{m/s})^2}{2(9.81\ \text{m/s}^2)} \approx 0.173\ \text{m}$$

whi02172_ch03.qxd 25/10/02 6:44 PM Page 178 Sahuja 79:PQ240:whi02172_combined:PQ240-03:whi02172_ch03_Repro:

Substitute into Eq. (3.69) and solve for the friction head loss. Use pascals for the pressures and note that the velocity heads cancel because of the constant-area pipe.

$$\frac{p_{\text{in}}}{\gamma} + \frac{V_{\text{in}}^2}{2g} + z_{\text{in}} = \frac{p_{\text{out}}}{\gamma} + \frac{V_{\text{out}}^2}{2g} + z_{\text{out}} + h_f$$

$$\frac{(24)(101{,}350\ \text{N/m}^2)}{6670\ \text{N/m}^3} + 0.173\ \text{m} + 0\ \text{m} = \frac{101{,}350\ \text{N/m}^2}{6670\ \text{N/m}^3} + 0.173\ \text{m} + 150\ \text{m} + h_f$$

or

$$h_f = 364.7 - 15.2 - 150 \approx 199\ \text{m} \qquad \textit{Ans.}$$

The friction head is larger than the elevation change Δz, and the pump must drive the flow against both changes, hence the high inlet pressure. The ratio of friction to velocity head is

$$\frac{h_f}{V^2/(2g)} \approx \frac{199\ \text{m}}{0.173\ \text{m}} \approx 1150 \qquad \textit{Ans.}$$

- *Comments:* This high ratio is typical of long pipelines. (Note that we did not make direct use of the 10,000-m pipe length, whose effect is hidden within h_f.) In Chap. 6 we can state this problem in a more direct fashion: Given the flow rate, fluid, and pipe size, what inlet pressure is needed? Our correlations for h_f will lead to the estimate $p_{\text{inlet}} \approx 24$ atm, as stated here.

EXAMPLE 3.18

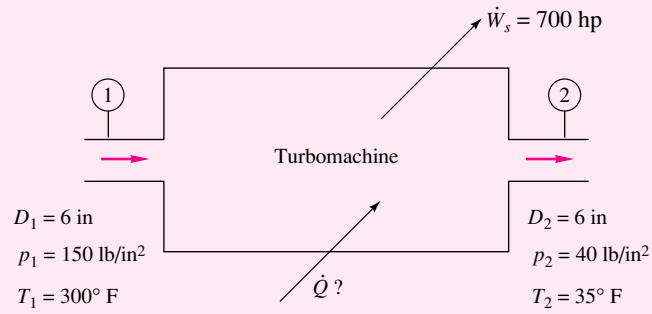

Air [$R = 1716$, $c_p = 6003$ ft · lbf/(slug · °R)] flows steadily, as shown in Fig. E3.18, through a turbine that produces 700 hp. For the inlet and exit conditions shown, estimate (*a*) the exit velocity V_2 and (*b*) the heat transferred Q in Btu/h.

E3.18

Solution

Part (a) The inlet and exit densities can be computed from the perfect-gas law:

$$\rho_1 = \frac{p_1}{RT_1} = \frac{150(144)}{1716(460 + 300)} = 0.0166\ \text{slug/ft}^3$$

$$\rho_2 = \frac{p_2}{RT_2} = \frac{40(144)}{1716(460 + 35)} = 0.00679\ \text{slug/ft}^3$$

whi02172_ch03.qxd 25/10/02 6:44 PM Page 179 Sahuja 79:PQ240:whi02172_combined:PQ240-03:whi02172_ch03_Repro:

The mass flow is determined by the inlet conditions

$$\dot{m} = \rho_1 A_1 V_1 = (0.0166)\frac{\pi}{4}\left(\frac{6}{12}\right)^2(100) = 0.325 \text{ slug/s}$$

Knowing mass flow, we compute the exit velocity

$$\dot{m} = 0.325 = \rho_2 A_2 V_2 = (0.00679)\frac{\pi}{4}\left(\frac{6}{12}\right)^2 V_2$$

or $$V_2 = 244 \text{ ft/s} \qquad \textit{Ans. (a)}$$

Part (b) The steady flow energy equation (3.65) applies with $\dot{W}v = 0$, $z_1 = z_2$, and $\hat{h} = c_pT$:

$$\dot{Q} - \dot{W}_s = \dot{m}(c_pT_2 + \tfrac{1}{2}V_2^2 - c_pT_1 - \tfrac{1}{2}V_1^2)$$

Convert the turbine work to foot-pounds-force per second with the conversion factor 1 hp = 550 ft · lbf/s. The turbine work $\dot{W}_s$ is positive

$$\begin{aligned}\dot{Q} - 700(550) &= 0.325[6003(495) + \tfrac{1}{2}(244)^2 - 6003(760) - \tfrac{1}{2}(100)^2]\\ &= -510{,}000 \text{ ft}\cdot\text{lbf/s}\end{aligned}$$

or $$\dot{Q} = -125{,}000 \text{ ft}\cdot\text{lbf/s}$$

Convert this to British thermal units as follows:

$$\begin{aligned}\dot{Q} &= (-125{,}000 \text{ ft}\cdot\text{lbf/s})\frac{3600 \text{ s/h}}{778.2 \text{ ft}\cdot\text{lbf/Btu}}\\ &= -578{,}000 \text{ Btu/h} \qquad \textit{Ans. (b)}\end{aligned}$$

The negative sign indicates that this heat transfer is a *loss* from the control volume.

Kinetic Energy Correction Factor

Often the flow entering or leaving a port is not strictly one-dimensional. In particular, the velocity may vary over the cross section, as in Fig. E3.4. In this case the kinetic energy term in Eq. (3.64) for a given port should be modified by a dimensionless correction factor α so that the integral can be proportional to the square of the average velocity through the port:

$$\int_{\text{port}} (\tfrac{1}{2}V^2)\rho(\mathbf{V}\cdot\mathbf{n})\,dA \equiv \alpha(\tfrac{1}{2}V_{\text{av}}^2)\dot{m}$$

where $$V_{\text{av}} = \frac{1}{A}\int u\,dA \qquad \text{for incompressible flow}$$

If the density is also variable, the integration is very cumbersome; we shall not treat this complication. By letting u be the velocity normal to the port, the first equation above becomes, for incompressible flow,

$$\tfrac{1}{2}\rho\int u^3 dA = \tfrac{1}{2}\rho\alpha V_{\text{av}}^3 A$$

or $$\alpha = \frac{1}{A}\int\left(\frac{u}{V_{\text{av}}}\right)^3 dA \tag{3.70}$$

whi02172_ch03.qxd 25/10/02 6:44 PM Page 180 Sahuja 79:PQ240:whi02172_combined:PQ240-03:whi02172_ch03_Repro:

The term α is the kinetic energy correction factor, having a value of about 2.0 for fully developed laminar pipe flow and from 1.04 to 1.11 for turbulent pipe flow. The complete incompressible steady flow energy equation (3.69), including pumps, turbines, and losses, would generalize to

$$\boxed{\left(\frac{p}{\rho g} + \frac{\alpha}{2g}V^2 + z\right)_{\text{in}} = \left(\frac{p}{\rho g} + \frac{\alpha}{2g}V^2 + z\right)_{\text{out}} + h_{\text{turbine}} - h_{\text{pump}} + h_{\text{friction}}} \tag{3.71}$$

where the head terms on the right (h_t, h_p, h_f) are all numerically positive. All additive terms in Eq. (3.71) have dimensions of length $\{L\}$. In problems involving turbulent pipe flow, it is common to assume that $\alpha \approx 1.0$. To compute numerical values, we can use these approximations to be discussed in Chap. 6:

Laminar flow: $$u = U_0\left[1 - \left(\frac{r}{R}\right)^2\right]$$

from which $$V_{\text{av}} = 0.5U_0$$

and $$\alpha = 2.0 \tag{3.72}$$

Turbulent flow: $$u \approx U_0\left(1 - \frac{r}{R}\right)^m \qquad m \approx \frac{1}{7}$$

from which, in Example 3.4,

$$V_{\text{av}} = \frac{2U_0}{(1 + m)(2 + m)}$$

Substituting into Eq. (3.70) gives

$$\alpha = \frac{(1 + m)^3(2 + m)^3}{4(1 + 3m)(2 + 3m)} \tag{3.73}$$

and numerical values are as follows:

Turbulent flow:

m	$\frac{1}{5}$	$\frac{1}{6}$	$\frac{1}{7}$	$\frac{1}{8}$	$\frac{1}{9}$
α	1.106	1.077	1.058	1.046	1.037

These values are only slightly different from unity and are often neglected in elementary turbulent flow analyses. However, α should never be neglected in laminar flow.

EXAMPLE 3.19

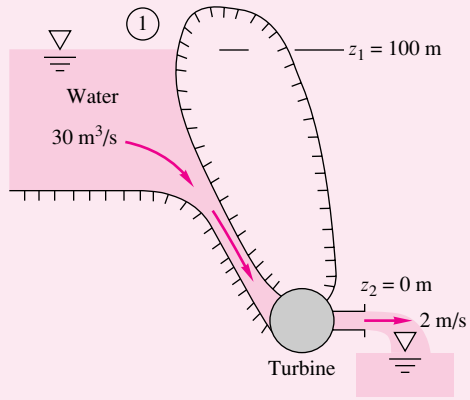

A hydroelectric power plant (Fig. E3.19) takes in 30 m^3/s of water through its turbine and discharges it to the atmosphere at $V_2 = 2$ m/s. The head loss in the turbine and penstock system is $h_f = 20$ m. Assuming turbulent flow, $\alpha \approx 1.06$, estimate the power in MW extracted by the turbine.

Solution

We neglect viscous work and heat transfer and take section 1 at the reservoir surface (Fig. E3.19), where $V_1 \approx 0$, $p_1 = p_{\text{atm}}$, and $z_1 = 100$ m. Section 2 is at the turbine outlet.

whi02172_ch03.qxd 25/10/02 6:44 PM Page 181 Sahuja 79:PQ240:whi02172_combined:PQ240-03:whi02172_ch03_Repro:

E3.19

The steady flow energy equation (3.71) becomes, in head form,

$$\frac{p_1}{\gamma} + \frac{\alpha_1 V_1^2}{2g} + z_1 = \frac{p_2}{\gamma} + \frac{\alpha_2 V_2^2}{2g} + z_2 + h_t + h_f$$

$$\frac{p_a}{\gamma} + \frac{1.06(0)^2}{2(9.81)} + 100\text{ m} = \frac{p_a}{\gamma} + \frac{1.06(2.0\text{ m/s})^2}{2(9.81\text{ m/s}^2)} + 0\text{ m} + h_t + 20\text{ m}$$

The pressure terms cancel, and we may solve for the turbine head (which is positive):

$$h_t = 100 - 20 - 0.2 \approx 79.8\text{ m}$$

The turbine extracts about 79.8 percent of the 100-m head available from the dam. The total power extracted may be evaluated from the water mass flow:

$$P = \dot{m}w_s = (\rho Q)(gh_t) = (998\text{ kg/m}^3)(30\text{ m}^3/\text{s})(9.81\text{ m/s}^2)(79.8\text{ m})$$
$$= 23.4\text{ E6 kg}\cdot\text{m}^2/\text{s}^3 = 23.4\text{ E6 N}\cdot\text{m/s} = 23.4\text{ MW} \qquad \textit{Ans.}$$

The turbine drives an electric generator that probably has losses of about 15 percent, so the net power generated by this hydroelectric plant is about 20 MW.

EXAMPLE 3.20

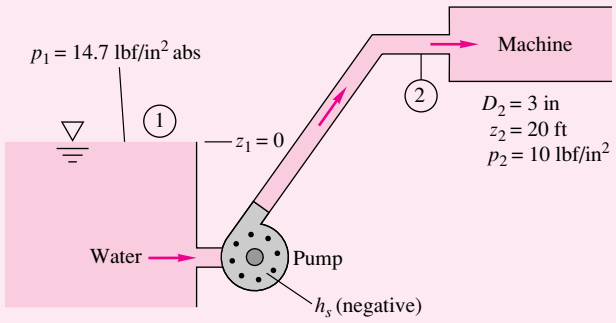

The pump in Fig. E3.20 delivers water (62.4 lbf/ft^3) at 1.5 ft^3/s to a machine at section 2, which is 20 ft higher than the reservoir surface. The losses between 1 and 2 are given by

E3.20

whi02172_ch03.qxd 25/10/02 6:44 PM Page 182 Sahuja 79:PQ240:whi02172_combined:PQ240-03:whi02172_ch03_Repro:

$h_f = KV_2^2/(2g)$, where $K \approx 7.5$ is a dimensionless loss coefficient (see Sec. 6.7). Take $\alpha \approx 1.07$. Find the horsepower required for the pump if it is 80 percent efficient.

Solution

- *System sketch:* Figure E3.20 shows the proper selection for sections 1 and 2.
- *Assumptions:* Steady flow, negligible viscous work, large reservoir ($V_1 \approx 0$).
- *Approach:* First find the velocity V_2 at the exit, then apply the steady flow energy equation.
- *Solution steps:* Use BG units, $p_1 = 14.7(144) = 2117$ lbf/ft^2 and $p_2 = 10(144) = 1440$ lbf/ft^2. Find V_2 from the known flow rate and the pipe diameter:

$$V_2 = \frac{Q}{A_2} = \frac{1.5 \text{ ft}^3/\text{s}}{(\pi/4)(3/12 \text{ ft})^2} = 30.6 \text{ ft/s}$$

The steady flow energy equation (3.71), with a pump (no turbine) plus $z_1 \approx 0$ and $V_1 \approx 0$, becomes

$$\frac{p_1}{\gamma} + \cancel{\frac{\alpha_1 V_1^2}{2g}} + \cancel{z_1} = \frac{p_2}{\gamma} + \frac{\alpha_2 V_2^2}{2g} + z_2 - h_p + h_f, \quad h_f = K\frac{V_2^2}{2g}$$

or

$$h_p = \frac{p_2 - p_1}{\gamma} + z_2 + (\alpha_2 + K)\frac{V_2^2}{2g}$$

- *Comment:* The pump must balance four different effects: the pressure change, the elevation change, the exit jet kinetic energy, and the friction losses.
- *Final solution:* For the given data, we can evaluate the required pump head:

$$h_p = \frac{(1440 - 2117)\text{ lbf/ft}^2}{62.4 \text{ lbf/ft}^3} + 20 + (1.07 + 7.5)\frac{(30.6 \text{ ft/s})^2}{2(32.2 \text{ ft/s}^2)} = -11 + 20 + 124 = 133 \text{ ft}$$

With the pump head known, the delivered pump power is computed similar to the turbine in Example 3.19:

$$P_{\text{pump}} = \dot{m}w_s = \gamma Q h_p = \left(62.4 \frac{\text{lbf}}{\text{ft}^3}\right)\left(1.5 \frac{\text{ft}^3}{\text{s}}\right)(133 \text{ ft})$$

$$= 12450 \frac{\text{ft} - \text{lbf}}{\text{s}} = \frac{12{,}450 \text{ ft} - \text{lbf/s}}{550 \text{ ft} - \text{lbf/(s} - \text{hp)}} = 22.6 \text{ hp}$$

If the pump is 80 percent efficient, then we divide by the efficiency to find the input power required:

$$P_{\text{input}} = \frac{P_{\text{pump}}}{\text{efficiency}} = \frac{22.6 \text{ hp}}{0.80} = 28.3 \text{ hp} \qquad \textit{Ans.}$$

- *Comment:* The inclusion of the kinetic energy correction factor α in this case made a difference of about 1 percent in the result. The friction loss, not the exit jet, was the dominant parameter.

3.7 Frictionless Flow: The Bernoulli Equation

Closely related to the steady flow energy equation is a relation between pressure, velocity, and elevation in a frictionless flow, now called the *Bernoulli equation*. It was stated (vaguely) in words in 1738 in a textbook by Daniel Bernoulli. A complete

whi02172_ch03.qxd 25/10/02 6:44 PM Page 183 Sahuja 79:PQ240:whi02172_combined:PQ240-03:whi02172_ch03_Repro:

derivation of the equation was given in 1755 by Leonhard Euler. The Bernoulli equation is very famous and very widely used, but one should be wary of its restrictions—all fluids are viscous and thus all flows have friction to some extent. To use the Bernoulli equation correctly, one must confine it to regions of the flow that are nearly frictionless. This section (and, in more detail, Chap. 8) will address the proper use of the Bernoulli relation.

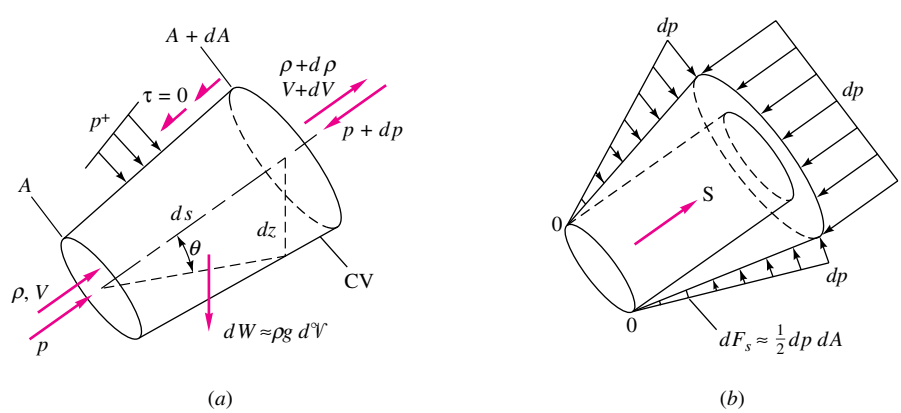

Consider Fig. 3.15, which is an elemental fixed streamtube control volume of variable area $A(s)$ and length ds, where s is the streamline direction. The properties (ρ, V, p) may vary with s and time but are assumed to be uniform over the cross section A. The streamtube orientation θ is arbitrary, with an elevation change $dz = ds \sin \theta$. Friction on the streamtube walls is shown and then neglected—a very restrictive assumption.

Conservation of mass [Eq. (3.20)] for this elemental control volume yields

$$\frac{d}{dt}\left(\int_{\text{CV}} \rho \, d\mathcal{V}\right) + \dot{m}_{\text{out}} - \dot{m}_{\text{in}} = 0 \approx \frac{\partial \rho}{\partial t} d\mathcal{V} + d\dot{m}$$

where $\dot{m} = \rho A V$ and $d\mathcal{V} \approx A \, ds$. Then our desired form of mass conservation is

$$d\dot{m} = d(\rho A V) = -\frac{\partial \rho}{\partial t} A \, ds \tag{3.74}$$

This relation does not require an assumption of frictionless flow.

Now write the linear momentum relation [Eq. (3.37)] in the streamwise direction:

$$\sum dF_s = \frac{d}{dt}\left(\int_{\text{CV}} V \rho \, d\mathcal{V}\right) + (\dot{m}V)_{\text{out}} - (\dot{m}V)_{\text{in}} \approx \frac{\partial}{\partial t}(\rho V) A \, ds + d(\dot{m}V)$$

where $V_s = V$ itself because s is the streamline direction. If we neglect the shear force on the walls (frictionless flow), the forces are due to pressure and gravity. The streamwise gravity force is due to the weight component of the fluid within the control volume:

$$dF_{s,\text{grav}} = -dW \sin \theta = -\gamma A \, ds \sin \theta = -\gamma A \, dz$$

Fig. 3.15 The Bernoulli equation for frictionless flow along a streamline: (*a*) forces and fluxes; (*b*) net pressure force after uniform subtraction of p.

whi02172_ch03.qxd 25/10/02 6:44 PM Page 184 Sahuja 79:PQ240:whi02172_combined:PQ240-03:whi02172_ch03_Repro:

The pressure force is more easily visualized, in Fig. 3.15*b*, by first subtracting a uniform value p from all surfaces, remembering from Fig. 3.7 that the net force is not changed. The pressure along the slanted side of the streamtube has a streamwise component that acts not on A itself but on the outer ring of area increase dA. The net pressure force is thus

$$dF_{s,\text{press}} = \tfrac{1}{2}\,dp\,dA - dp(A + dA) \approx -A\,dp$$

to first order. Substitute these two force terms into the linear momentum relation:

$$\sum dF_s = -\gamma A\,dz - A\,dp = \frac{\partial}{\partial t}(\rho V)\,A\,ds + d(\dot{m}V)$$

$$= \frac{\partial \rho}{\partial t} VA\,ds + \frac{\partial V}{\partial t}\rho A\,ds + \dot{m}\,dV + V\,d\dot{m}$$

The first and last terms on the right cancel by virtue of the continuity relation [Eq. (3.74)]. Divide what remains by ρA and rearrange into the final desired relation:

$$\frac{\partial V}{\partial t}ds + \frac{dp}{\rho} + V\,dV + g\,dz = 0 \tag{3.75}$$

This is Bernoulli's equation for *unsteady frictionless flow along a streamline*. It is in differential form and can be integrated between any two points 1 and 2 on the streamline:

$$\boxed{\int_1^2 \frac{\partial V}{\partial t}ds + \int_1^2 \frac{dp}{\rho} + \frac{1}{2}(V_2^2 - V_1^2) + g(z_2 - z_1) = 0} \tag{3.76}$$

Steady Incompressible Flow

To evaluate the two remaining integrals, one must estimate the unsteady effect $\partial V/\partial t$ and the variation of density with pressure. At this time we consider only steady ($\partial V/\partial t = 0$) incompressible (constant-density) flow, for which Eq. (3.76) becomes

$$\frac{p_2 - p_1}{\rho} + \frac{1}{2}(V_2^2 - V_1^2) + g(z_2 - z_1) = 0$$

or

$$\frac{p_1}{\rho} + \frac{1}{2}V_1^2 + gz_1 = \frac{p_2}{\rho} + \frac{1}{2}V_2^2 + gz_2 = \text{const} \tag{3.77}$$

This is the Bernoulli equation for steady frictionless incompressible flow along a streamline.

Relation between the Bernoulli and Steady Flow Energy Equations

Equation (3.77) is a widely used form of the Bernoulli equation for incompressible steady frictionless streamline flow. It is clearly related to the steady flow energy equation for a streamtube (flow with one inlet and one outlet), from Eq. (3.66), which we state as follows:

$$\frac{p_1}{\rho} + \frac{\alpha_1 V_1^2}{2} + gz_1 = \frac{p_2}{\rho} + \frac{\alpha_2 V_2^2}{2} + gz_2 + (\hat{u}_2 - \hat{u}_1 - q) + w_s + w_v \tag{3.78}$$

whi02172_ch03.qxd 25/10/02 6:44 PM Page 185 Sahuja 79:PQ240:whi02172_combined:PQ240-03:whi02172_ch03_Repro:

This relation is much more general than the Bernoulli equation because it allows for (1) friction, (2) heat transfer, (3) shaft work, and (4) viscous work (another frictional effect).

If we compare the Bernoulli equation (3.77) with the energy equation (3.78), we see that the Bernoulli equation contains even more restrictions than might first be realized. The complete list of assumptions for Eq. (3.77) is as follows:

1. *Steady flow:* a common assumption applicable to many flows.
2. *Incompressible flow:* acceptable if the flow Mach number is less than 0.3.
3. *Frictionless flow:* very restrictive—solid walls introduce friction effects.
4. *Flow along a single streamline:* different streamlines may have different "Bernoulli constants" $w_0 = p/\rho + V^2/2 + gz$, depending on flow conditions.
5. *No shaft work between 1 and 2:* no pumps or turbines on the streamline.
6. *No heat transfer between 1 and 2:* either added or removed.

Thus our warning: Be wary of misuse of the Bernoulli equation. Only a certain limited set of flows satisfies all six assumptions. The usual momentum or "mechanical force" derivation of the Bernoulli equation does not even reveal items 5 and 6, which are thermodynamic limitations. The basic reason for restrictions 5 and 6 is that heat transfer and work transfer, in real fluids, are married to frictional effects, which therefore invalidate our assumption of frictionless flow.

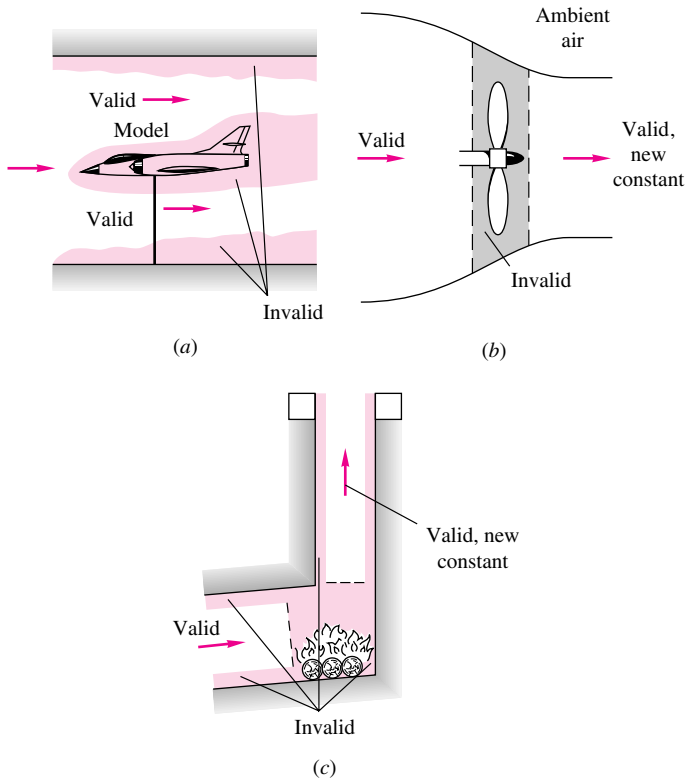

Fig. 3.16 Illustration of regions of validity and invalidity of the Bernoulli equation: (*a*) tunnel model, (*b*) propeller, (*c*) chimney.

Figure 3.16 illustrates some practical limitations on the use of Bernoulli's equation (3.77). For the wind tunnel model test of Fig. 3.16*a*, the Bernoulli equation is valid in the core flow of the tunnel but not in the tunnel wall boundary layers, the model surface boundary layers, or the wake of the model, all of which are regions with high friction.

In the propeller flow of Fig. 3.16*b*, Bernoulli's equation is valid both upstream and downstream, but with a different constant $w_0 = p/\rho + V^2/2 + gz$, caused by the work addition of the propeller. The Bernoulli relation (3.77) is not valid near the propeller blades or in the helical vortices (not shown, see Fig. 1.12*a*) shed downstream of the blade edges. Also, the Bernoulli constants are higher in the flowing "slipstream" than in the ambient atmosphere because of the slipstream kinetic energy.

For the chimney flow of Fig. 3.16*c*, Eq. (3.77) is valid before and after the fire, but with a change in Bernoulli constant that is caused by heat addition. The Bernoulli equation is not valid within the fire itself or in the chimney wall boundary layers.

The moral is to apply Eq. (3.77) only when all six restrictions can be satisfied: steady incompressible flow along a streamline with no friction losses, no heat transfer, and no shaft work between sections 1 and 2.

Hydraulic and Energy Grade Lines

A useful visual interpretation of Bernoulli's equation is to sketch two grade lines of a flow. The *energy grade line* (EGL) shows the height of the total Bernoulli constant $h_0 = z + p/\gamma + V^2/(2g)$. In frictionless flow with no work or heat transfer [Eq. (3.77)] the EGL has constant height. The *hydraulic grade line* (HGL) shows the height corresponding to elevation and pressure head $z + p/\gamma$—that is, the EGL minus the

whi02172_ch03.qxd 25/10/02 6:44 PM Page 186 Sahuja 79:PQ240:whi02172_combined:PQ240-03:whi02172_ch03_Repro:

velocity head $V^2/(2g)$. The HGL is the height to which liquid would rise in a piezometer tube (see Prob. 2.11) attached to the flow. In an open-channel flow the HGL is identical to the free surface of the water.

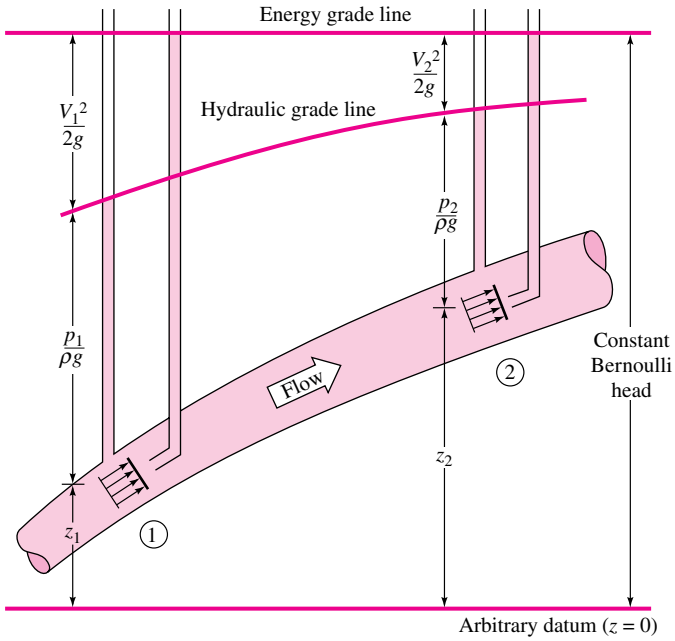

Fig. 3.17 Hydraulic and energy grade lines for frictionless flow in a duct.

Figure 3.17 illustrates the EGL and HGL for frictionless flow at sections 1 and 2 of a duct. The piezometer tubes measure the static pressure head $z + p/\gamma$ and thus outline the HGL. The pitot stagnation-velocity tubes measure the total head $z + p/\gamma + V^2/(2g)$, which corresponds to the EGL. In this particular case the EGL is constant, and the HGL rises due to a drop in velocity.

In more general flow conditions, the EGL will drop slowly due to friction losses and will drop sharply due to a substantial loss (a valve or obstruction) or due to work extraction (to a turbine). The EGL can rise only if there is work addition (as from a pump or propeller). The HGL generally follows the behavior of the EGL with respect to losses or work transfer, and it rises and/or falls if the velocity decreases and/or increases.

As mentioned before, no conversion factors are needed in computations with the Bernoulli equation if consistent SI or BG units are used, as the following examples will show.

In all Bernoulli-type problems in this text, we consistently take point 1 upstream and point 2 downstream.

whi02172_ch03.qxd 25/10/02 6:44 PM Page 187 Sahuja 79:PQ240:whi02172_combined:PQ240-03:whi02172_ch03_Repro:

EXAMPLE 3.21

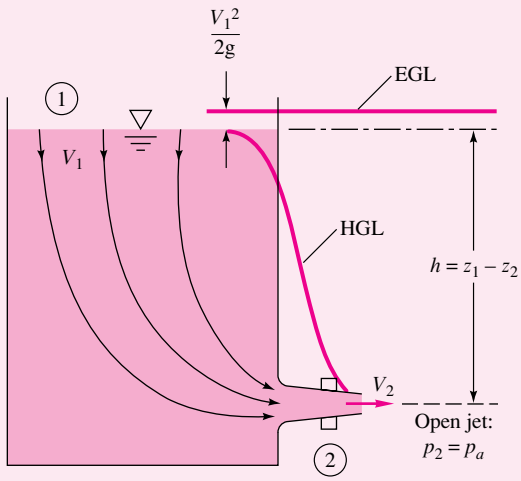

Find a relation between nozzle discharge velocity V^2 and tank free surface height h as in Fig. E3.21. Assume steady frictionless flow.

E3.21

Solution

As mentioned, we always choose point 1 upstream and point 2 downstream. Try to choose points 1 and 2 where maximum information is known or desired. Here we select

whi02172_ch03.qxd 25/10/02 6:44 PM Page 188 Sahuja 79:PQ240:whi02172_combined:PQ240-03:whi02172_ch03_Repro:

point 1 as the tank free surface, where elevation and pressure are known, and point 2 as the nozzle exit, where again pressure and elevation are known. The two unknowns are V_1 and V_2.

Mass conservation is usually a vital part of Bernoulli analyses. If A_1 is the tank cross section and A_2 the nozzle area, this is approximately a one-dimensional flow with constant density, Eq. (3.30):

$$A_1V_1 = A_2V_2 \tag{1}$$

Bernoulli's equation (3.77) gives

$$\frac{p_1}{\rho} + \tfrac{1}{2}V_1^2 + gz_1 = \frac{p_2}{\rho} + \tfrac{1}{2}V_2^2 + gz_2$$

But since sections 1 and 2 are both exposed to atmospheric pressure $p_1 = p_2 = p_a$, the pressure terms cancel, leaving

$$V_2^2 - V_1^2 = 2g(z_1 - z_2) = 2gh \tag{2}$$

Eliminating V_1 between Eqs. (1) and (2), we obtain the desired result:

$$V_2^2 = \frac{2gh}{1 - A_2^2/A_1^2} \qquad \textit{Ans.}\ (3)$$

Generally the nozzle area A_2 is very much smaller than the tank area A_1, so that the ratio A_2^2/A_1^2 is doubly negligible, and an accurate approximation for the outlet velocity is

$$V_2 \approx (2gh)^{1/2} \qquad \textit{Ans.}\ (4)$$

This formula, discovered by Evangelista Torricelli in 1644, states that the discharge velocity equals the speed that a frictionless particle would attain if it fell freely from point 1 to point 2. In other words, the potential energy of the surface fluid is entirely converted to kinetic energy of efflux, which is consistent with the neglect of friction and the fact that no net pressure work is done. Note that Eq. (4) is independent of the fluid density, a characteristic of gravity-driven flows.

Except for the wall boundary layers, the streamlines from 1 to 2 all behave in the same way, and we can assume that the Bernoulli constant h_0 is the same for all the core flow. However, the outlet flow is likely to be nonuniform, not one-dimensional, so that the average velocity is only approximately equal to Torricelli's result. The engineer will then adjust the formula to include a dimensionless *discharge coefficient* c_d:

$$(V_2)_{\text{av}} = \frac{Q}{A_2} = c_d(2gh)^{1/2} \tag{5}$$

As discussed in Sec. 6.12, the discharge coefficient of a nozzle varies from about 0.6 to 1.0 as a function of (dimensionless) flow conditions and nozzle shape.

Before proceeding with more examples, we should note carefully that a solution by Bernoulli's equation (3.77) does *not* require a control volume analysis, only a selection of two points 1 and 2 along a given streamline. The control volume was used to derive the differential relation (3.75), but the integrated form (3.77) is valid all along the streamline for frictionless flow with no heat transfer or shaft work, and a control volume is not necessary.

whi02172_ch03.qxd 25/10/02 6:44 PM Page 189 Sahuja 79:PQ240:whi02172_combined:PQ240-03:whi02172_ch03_Repro:

EXAMPLE 3.22

Use the Bernoulli result from Example 3.21 to make an ideal flow *quasi-steady* analysis of the time Δt required for the initial tank level h_0 to drop to $h_0/2$.

Solution

- *System sketch:* The system, a tank draining through a small hole, is shown in Fig. E3.21.
- *Assumptions:* Frictionless, one-dimensional, incompressible flow, with discharge coefficient $c_d \approx 1.0$. The term "quasi-steady" means that steady flow formulas are assumed valid when the parameters vary with time, and that the unsteady integral term $\int(\partial V/\partial t)ds$ is negligible.
- *Approach:* Relate the exit volume flow Q to the decrease in tank level. At the tank exit, section 2, we assume that the Torricelli formula for exit velocity in Example 3.21 is valid throughout draining. For incompressible one-dimensional flow, Q is the same at both sections; that is, $A_1V_1 = A_2V_2$:

$$V_2(t) = \sqrt{2gh(t)} \quad \text{or} \quad Q(t) = A_2V_2(t) = A_2\sqrt{2gh(t)} = A_1V_1(t)$$

- *Solution steps:* Note that the free surface velocity equals the time rate of decrease in tank level h:

$$V_1 = \frac{dh}{dt} \quad \text{or} \quad A_1V_1 = -A_1\frac{dh}{dt} = A_2\sqrt{2gh}$$

Separate the variables (h, t) and integrate from initial water level to half that level:

$$\int_{h_0}^{h_0/2} \frac{dh}{\sqrt{h}} = -\frac{A_2}{A_1}\sqrt{2g}\int_0^{\Delta t} dt \quad \text{or} \quad 2(\sqrt{h_0/2} - \sqrt{h_0}) = -\frac{A_2}{A_1}\sqrt{2g}\,\Delta t$$

Solve for Δt and clean up the algebra to obtain the desired result:

$$\Delta t = \left(1 - \frac{1}{\sqrt{2}}\right)\frac{A_1}{A_2}\sqrt{\frac{2h_0}{g}} \qquad \textit{Ans.}$$

- *Comments:* Verify that the dimensions of the right-hand side are indeed time, $\{T\}$. The prediction makes sense; that is, the draining time should increase with tank area and initial depth and should decrease with hole area and the acceleration of gravity. *Note:* Follow these steps through by including the experimental discharge coefficient, Eq. (5) of Example 3.21, and you will find that a more realistic Δt_{actual} is equal to the ideal result here divided by c_d.

EXAMPLE 3.23

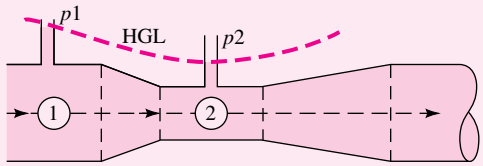

A constriction in a pipe will cause the velocity to rise and the pressure to fall at section 2 in the throat. The pressure difference is a measure of the flow rate through the pipe. The smoothly necked-down system shown in Fig. E3.23 is called a *venturi tube*. Find an expression for the mass flux in the tube as a function of the pressure change.

Solution

Bernoulli's equation is assumed to hold along the center streamline:

$$\frac{p_1}{\rho} + \tfrac{1}{2}V_1^2 + gz_1 = \frac{p_2}{\rho} + \tfrac{1}{2}V_2^2 + gz_2$$

whi02172_ch03.qxd 25/10/02 6:44 PM Page 190 Sahuja 79:PQ240:whi02172_combined:PQ240-03:whi02172_ch03_Repro:

E3.23

If the tube is horizontal, $z_1 = z_2$ and we can solve for V_2:

$$V_2^2 - V_1^2 = \frac{2\,\Delta p}{\rho} \qquad \Delta p = p_1 - p_2 \tag{1}$$

We relate the velocities from the incompressible continuity relation:

$$A_1 V_1 = A_2 V_2$$

or

$$V_1 = \beta^2 V_2 \qquad \beta = \frac{D_2}{D_1} \tag{2}$$

Combining (1) and (2), we obtain a formula for the velocity in the throat:

$$V_2 = \left[\frac{2\,\Delta p}{\rho(1 - \beta^4)}\right]^{1/2} \tag{3}$$

The mass flux is given by

$$\dot{m} = \rho A_2 V_2 = A_2\left(\frac{2\rho\,\Delta p}{1 - \beta^4}\right)^{1/2} \tag{4}$$

This is the ideal frictionless mass flux. In practice, we measure $\dot{m}_{\text{actual}} = c_d \dot{m}_{\text{ideal}}$ and correlate the discharge coefficient c_d.

EXAMPLE 3.24

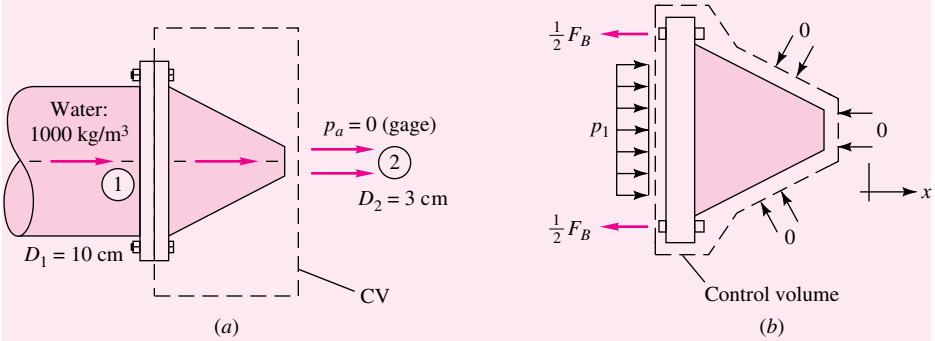

A 10-cm fire hose with a 3-cm nozzle discharges 1.5 m^3/min to the atmosphere. Assuming frictionless flow, find the force F_B exerted by the flange bolts to hold the nozzle on the hose.

Solution

We use Bernoulli's equation and continuity to find the pressure p_1 upstream of the nozzle, and then we use a control volume momentum analysis to compute the bolt force, as in Fig. E3.24.

The flow from 1 to 2 is a constriction exactly similar in effect to the venturi in Example 3.23, for which Eq. (1) gave

$$p_1 = p_2 + \tfrac{1}{2}\rho(V_2^2 - V_1^2) \tag{1}$$

The velocities are found from the known flow rate $Q = 1.5$ m^3/min or 0.025 m^3/s:

$$V_2 = \frac{Q}{A_2} = \frac{0.025\ \text{m}^3/\text{s}}{(\pi/4)(0.03\ \text{m})^2} = 35.4\ \text{m/s}$$

$$V_1 = \frac{Q}{A_1} = \frac{0.025\ \text{m}^3/\text{s}}{(\pi/4)(0.1\ \text{m})^2} = 3.2\ \text{m/s}$$

whi02172_ch03.qxd 25/10/02 6:44 PM Page 191 Sahuja 79:PQ240:whi02172_combined:PQ240-03:whi02172_ch03_Repro:

E3.24

We are given $p_2 = p_a = 0$ gage pressure. Then Eq. (1) becomes

$$p_1 = \tfrac{1}{2}(1000\ \text{kg/m}^3)[(35.4^2 - 3.2^2)\text{m}^2/\text{s}^2]$$
$$= 620{,}000\ \text{kg/(m}\cdot\text{s}^2) = 620{,}000\ \text{Pa gage}$$

The control volume force balance is shown in Fig. E3.24*b*:

$$\sum F_x = -F_B + p_1A_1$$

and the zero gage pressure on all other surfaces contributes no force. The x-momentum flux is $+\dot{m}V_2$ at the outlet and $-\dot{m}V_1$ at the inlet. The steady flow momentum relation (3.40) thus gives

$$-F_B + p_1A_1 = \dot{m}(V_2 - V_1)$$

or

$$F_B = p_1A_1 - \dot{m}(V_2 - V_1) \qquad (2)$$

Substituting the given numerical values, we find

$$\dot{m} = \rho Q = (1000\ \text{kg/m}^3)(0.025\ \text{m}^3/\text{s}) = 25\ \text{kg/s}$$

$$A_1 = \frac{\pi}{4}D_1^2 = \frac{\pi}{4}(0.1\ \text{m})^2 = 0.00785\ \text{m}^2$$

$$F_B = (620{,}000\ \text{N/m}^2)(0.00785\ \text{m}^2) - (25\ \text{kg/s})[(35.4 - 3.2)\text{m/s}]$$
$$= 4872\ \text{N} - 805\ (\text{kg}\cdot\text{m})/\text{s}^2 = 4067\ \text{N (915 lbf)} \qquad \textit{Ans.}$$

Notice from these examples that the solution of a typical problem involving Bernoulli's equation almost always leads to a consideration of the continuity equation as an equal partner in the analysis. The only exception is when the complete velocity distribution is already known from a previous or given analysis, but that means the continuity relation has already been used to obtain the given information. The point is that the continuity relation is always an important element in a flow analysis.

Summary

This chapter has analyzed the four basic equations of fluid mechanics: conservation of (1) mass, (2) linear momentum, (3) angular momentum, and (4) energy. The equations were attacked "in the large"—that is, applied to whole regions of a flow. As such, the typical analysis will involve an approximation of the flow field within the region, giving somewhat crude but always instructive quantitative results. However,

whi02172_ch03.qxd 25/10/02 6:44 PM Page 192 Sahuja 79:PQ240:whi02172_combined:PQ240-03:whi02172_ch03_Repro:

the basic control volume relations are rigorous and correct and will give exact results if applied to the exact flow field.

There are two main points to a control volume analysis. The first is the selection of a proper, clever, workable control volume. There is no substitute for experience, but the following guidelines apply. The control volume should cut through the place where the information or solution is desired. It should cut through places where maximum information is already known. If the momentum equation is to be used, it should *not* cut through solid walls unless absolutely necessary, since this will expose possible unknown stresses and forces and moments that make the solution for the desired force difficult or impossible. Finally, every attempt should be made to place the control volume in a frame of reference where the flow is steady or quasi-steady, since the steady formulation is much simpler to evaluate.

The second main point to a control volume analysis is the reduction of the analysis to a case that applies to the problem at hand. The 24 examples in this chapter give only an introduction to the search for appropriate simplifying assumptions. You will need to solve 24 or 124 more examples to become truly experienced in simplifying the problem just enough and no more. In the meantime, it would be wise for the beginner to adopt a very general form of the control volume conservation laws and then make a series of simplifications to achieve the final analysis. Starting with the general form, one can ask a series of questions:

1. Is the control volume nondeforming or nonaccelerating?
2. Is the flow field steady? Can we change to a steady flow frame?
3. Can friction be neglected?
4. Is the fluid incompressible? If not, is the perfect-gas law applicable?
5. Are gravity or other body forces negligible?
6. Is there heat transfer, shaft work, or viscous work?
7. Are the inlet and outlet flows approximately one-dimensional?
8. Is atmospheric pressure important to the analysis? Is the pressure hydrostatic on any portions of the control surface?
9. Are there reservoir conditions that change so slowly that the velocity and time rates of change can be neglected?

In this way, by approving or rejecting a list of basic simplifications like these, one can avoid pulling Bernoulli's equation off the shelf when it does not apply.

Problems

Most of the problems herein are fairly straightforward. More difficult or open-ended assignments are labeled with an asterisk. Problems labeled with an EES icon (for example, Prob. P3.5) will benefit from the use of the Engineering Equation Solver (EES), while figures labeled with a computer disk may require the use of a computer. The standard end-of-chapter problems P3.1 to P3.185 (categorized in the problem list here) are followed by word problems W3.1 to W3.7, fundamentals of engineering (FE) exam problems FE3.1 to FE3.10, comprehensive problems C3.1 to C3.5, and design project D3.1.

Problem Distribution

Section	Topic	Problems
3.1	Basic physical laws; volume flow	P3.1–P3.7
3.2	The Reynolds transport theorem	P3.8–P3.11
3.3	Conservation of mass	P3.12–P3.38
3.4	The linear momentum equation	P3.39–P3.109
3.5	The angular momentum theorem	P3.110–P3.125
3.6	The energy equation	P3.126–P3.146
3.7	The Bernoulli equation	P3.147–P3.185

whi02172_ch03.qxd 25/10/02 6:44 PM Page 193 Sahuja 79:PQ240:whi02172_combined:PQ240-03:whi02172_ch03_Repro:

P3.1 Discuss Newton's second law (the linear momentum relation) in these three forms:

$$\sum \mathbf{F} = m\mathbf{a} \qquad \sum \mathbf{F} = \frac{d}{dt}(m\mathbf{V})$$

$$\sum \mathbf{F} = \frac{d}{dt}\left(\int_{\text{system}} \mathbf{V}\rho\, d\mathcal{V}\right)$$

Are they all equally valid? Are they equivalent? Are some forms better for fluid mechanics as opposed to solid mechanics?

P3.2 Consider the angular momentum relation in the form

$$\sum \mathbf{M}_O = \frac{d}{dt}\left[\int_{\text{system}} (\mathbf{r} \times \mathbf{V})\rho\, d\mathcal{V}\right]$$

What does **r** mean in this relation? Is this relation valid in both solid and fluid mechanics? Is it related to the *linear* momentum equation (Prob. 3.1)? In what manner?

P3.3 For steady low-Reynolds-number (laminar) flow through a long tube (see Prob. 1.12), the axial velocity distribution is given by $u = C(R^2 - r^2)$, where R is the tube radius and $r \le R$. Integrate $u(r)$ to find the total volume flow Q through the tube.

P3.4 Discuss whether the following flows are steady or unsteady: (*a*) flow near an automobile moving at 55 mi/h, (*b*) flow of the wind past a water tower, (*c*) flow in a pipe as the downstream valve is opened at a uniform rate, (*d*) river flow over the spillway of a dam, and (*e*) flow in the ocean beneath a series of uniform propagating surface waves. Elaborate if these questions seem ambiguous.

***P3.5** A theory proposed by S. I. Pai in 1953 gives the following velocity values $u(r)$ for turbulent (high-Reynolds-number) airflow in a 4-cm-diameter tube:

r, cm	0	0.25	0.5	0.75	1.0	1.25	1.5	1.75	2.0
u, m/s	6.00	5.97	5.88	5.72	5.51	5.23	4.89	4.43	0.00

Comment on these data vis-à-vis laminar flow, Prob. P3.3. Estimate, as best you can, the total volume flow Q through the tube, in m^3/s.

P3.6 When a gravity-driven liquid jet issues from a slot in a tank, as in Fig. P3.6, an approximation for the exit velocity distribution is $u \approx \sqrt{2g(h - z)}$, where h is the depth of the jet centerline. Near the slot, the jet is horizontal, two-dimensional, and of thickness $2L$, as shown. Find a general expression for the total volume flow Q issuing from the slot; then take the limit of your result if $L \ll h$.

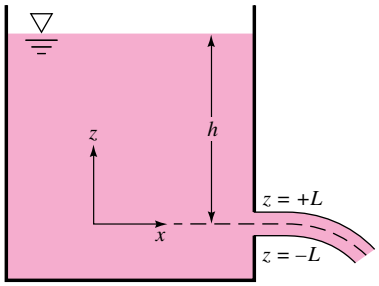

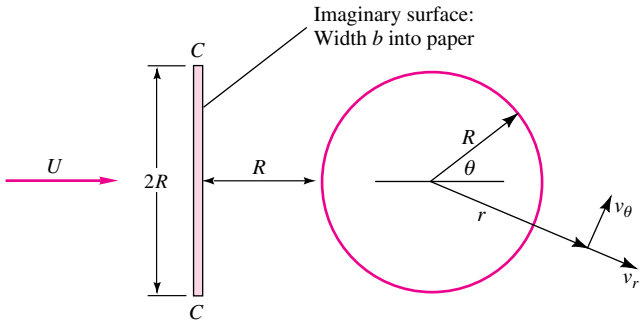

P3.7 Consider flow of a uniform stream U toward a circular cylinder of radius R, as in Fig. P3.7. An approximate

P3.6

theory for the velocity distribution near the cylinder is developed in Chap. 8, in polar coordinates, for $r \ge R$:

$$v_r = U\cos\theta\left(1 - \frac{R^2}{r^2}\right) \qquad v_\theta = -U\sin\theta\left(1 + \frac{R^2}{r^2}\right)$$

where the positive directions for radial (v_r) and circumferential (v_θ) velocities are shown in Fig. P3.7. Compute the volume flow Q passing through the (imaginary) surface CC in the figure. (*Comment*: If CC were far upstream of the cylinder, the flow would be $Q = 2URb$.)

P3.7

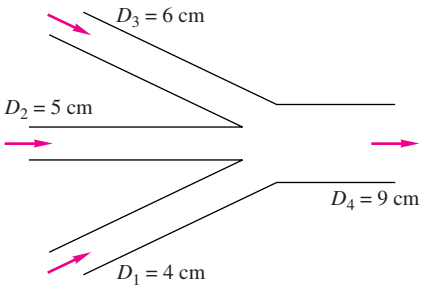

P3.8 Three pipes steadily deliver water at 20°C to a large exit pipe in Fig. P3.8. The velocity $V_2 = 5$ m/s, and the exit flow rate $Q_4 = 120\ m^3/h$. Find (*a*) V_1, (*b*) V_3, and (*c*) V_4 if it is known that increasing Q_3 by 20 percent would increase Q_4 by 10 percent.

P3.8

whi02172_ch03.qxd 25/10/02 6:44 PM Page 194 Sahuja 79:PQ240:whi02172_combined:PQ240-03:whi02172_ch03_Repro:

P3.9 A laboratory test tank contains seawater of salinity S and density ρ. Water enters the tank at conditions (S_1, ρ_1, A_1, V_1) and is assumed to mix immediately in the tank. Tank water leaves through an outlet A_2 at velocity V_2. If salt is a "conservative" property (neither created nor destroyed), use the Reynolds transport theorem to find an expression for the rate of change of salt mass M_{salt} within the tank.

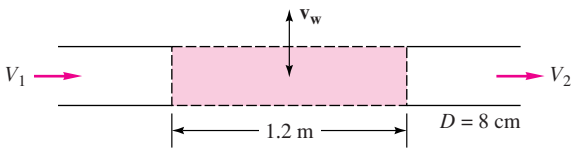

P3.10 Water flowing through an 8-cm-diameter pipe enters a porous section, as in Fig. P3.10, which allows a uniform radial velocity v_w through the wall surfaces for a distance of 1.2 m. If the entrance average velocity V_1 is 12 m/s, find the exit velocity V_2 if (*a*) $v_w = 15$ cm/s out of the pipe walls or (*b*) $v_w = 10$ cm/s into the pipe. (*c*) What value of v_w will make $V_2 = 9$ m/s?

P3.10

P3.11 A room contains dust of uniform concentration $C = \rho_{dust}/\rho$. It is to be cleaned up by introducing fresh air at velocity V_i through a duct of area A_i on one wall and exhausting the room air at velocity V_o through a duct A_o on the opposite wall. Find an expression for the instantaneous rate of change of dust mass within the room.

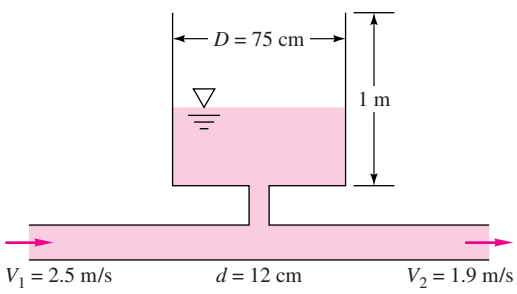

P3.12 The pipe flow in Fig. P3.12 fills a cylindrical tank as shown. At time $t = 0$, the water depth in the tank is 30 cm. Estimate the time required to fill the remainder of the tank.

P3.12

P3.13 Water at 20°C flows steadily at 40 kg/s through the nozzle in Fig. P3.13. If $D_1 = 18$ cm and $D_2 = 5$ cm, compute the average velocity, in m/s, at (*a*) section 1 and (*b*) section 2.

P3.14 The open tank in Fig. P3.14 contains water at 20°C and is being filled through section 1. Assume incompressible flow. First derive an analytic expression for the water-level

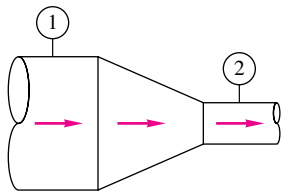

P3.13

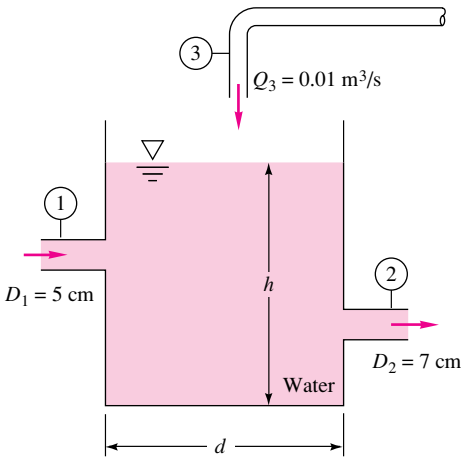

P3.14

change dh/dt in terms of arbitrary volume flows (Q_1, Q_2, Q_3) and tank diameter d. Then, if the water level h is constant, determine the exit velocity V_2 for the given data $V_1 = 3$ m/s and $Q_3 = 0.01$ m³/s.

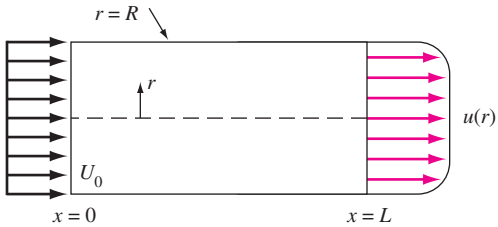

P3.15 Water, assumed incompressible, flows steadily through the round pipe in Fig. P3.15. The entrance velocity is constant, $u = U_0$, and the exit velocity approximates turbulent flow, $u = u_{max}(1 - r/R)^{1/7}$. Determine the ratio U_0/u_{max} for this flow.

P3.15

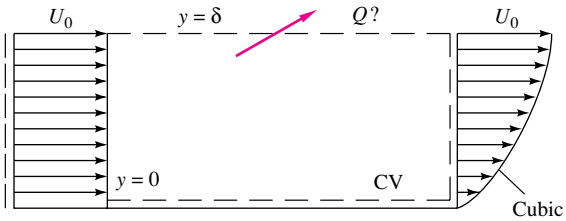

P3.16 An incompressible fluid flows past an impermeable flat plate, as in Fig. P3.16, with a uniform inlet profile $u = U_0$ and a cubic polynomial exit profile

$$u \approx U_0\left(\frac{3\eta - \eta^3}{2}\right) \quad \text{where } \eta = \frac{y}{\delta}$$

whi02172_ch03.qxd 25/10/02 6:44 PM Page 195 Sahuja 79:PQ240:whi02172_combined:PQ240-03:whi02172_ch03_Repro:

Solid plate, width b into paper

P3.16

Compute the volume flow Q across the top surface of the control volume.

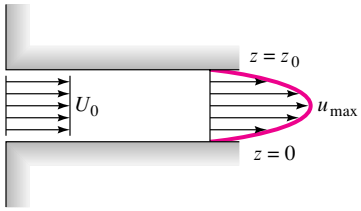

P3.17 Incompressible steady flow in the inlet between parallel plates in Fig. P3.17 is uniform, $u = U_0 = 8$ cm/s, while downstream the flow develops into the parabolic laminar profile $u = az(z_0 - z)$, where a is a constant. If $z_0 = 4$ cm and the fluid is SAE 30 oil at 20°C, what is the value of u_{max} in cm/s?

P3.17

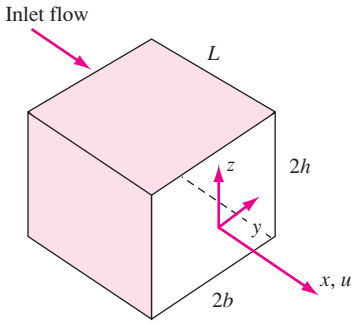

P3.18 An incompressible fluid flows steadily through the rectangular duct in Fig. P3.18. The exit velocity profile is given approximately by

$$u = u_{max}\left(1 - \frac{y^2}{b^2}\right)\left(1 - \frac{z^2}{h^2}\right)$$

(*a*) Does this profile satisfy the correct boundary conditions for viscous fluid flow? (*b*) Find an analytical expression for the volume flow Q at the exit. (*c*) If the inlet flow is 300 ft^3/min, estimate u_{max} in m/s for $b = h = 10$ cm.

P3.18

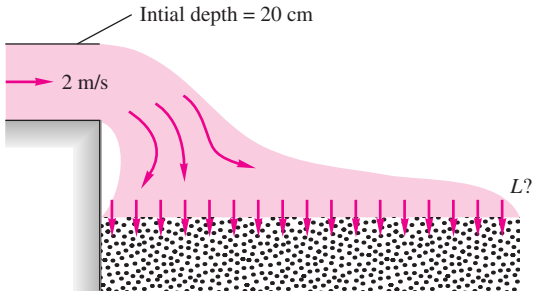

P3.19 Water from a storm drain flows over an outfall onto a porous bed that absorbs the water at a uniform vertical velocity of 8 mm/s, as shown in Fig. P3.19. The system is 5 m deep into the paper. Find the length L of the bed that will completely absorb the storm water.

P3.19

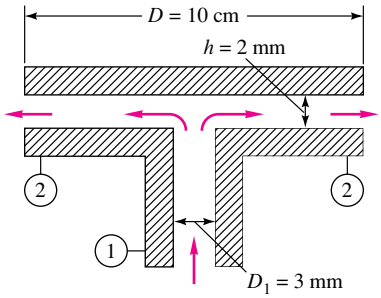

P3.20 Oil (SG = 0.89) enters at section 1 in Fig. P3.20 at a weight flow of 250 N/h to lubricate a thrust bearing. The steady oil flow exits radially through the narrow clearance between thrust plates. Compute (*a*) the outlet volume flux in mL/s and (*b*) the average outlet velocity in cm/s.

P3.20

P3.21 A dehumidifier brings in saturated wet air (100 percent relative humidity) at 30°C and 1 atm, through an inlet of 8-cm diameter and average velocity 3 m/s. After some of the water vapor condenses and is drained off at the bottom, the somewhat drier air leaves at approximately 30°C, 1 atm, and 50 percent relative humidity. For steady operation, estimate the amount of water drained off in kg/h. (This problem is idealized from a real dehumidifier.)

P3.22 The converging–diverging nozzle shown in Fig. P3.22 expands and accelerates dry air to supersonic speeds at the exit, where $p_2 = 8$ kPa and $T_2 = 240$ K. At the throat, $p_1 = 284$ kPa, $T_1 = 665$ K, and $V_1 = 517$ m/s. For steady compressible flow of an ideal gas, estimate (*a*) the mass flow in kg/h, (*b*) the velocity V_2, and (*c*) the Mach number Ma_2.

P3.23 The hypodermic needle in Fig. P3.23 contains a liquid serum (SG = 1.05). If the serum is to be injected steadily at 6 cm^3/s, how fast in in/s should the plunger be

whi02172_ch03.qxd 25/10/02 6:44 PM Page 196 Sahuja 79:PQ240:whi02172_combined:PQ240-03:whi02172_ch03_Repro:

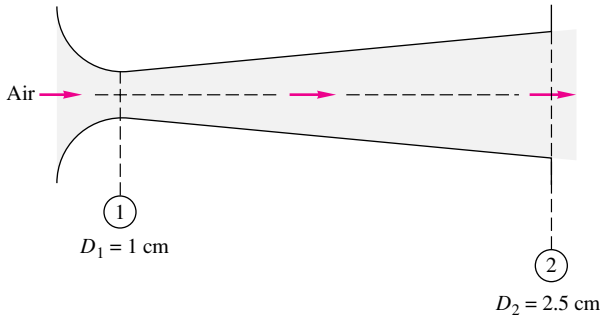

P3.22

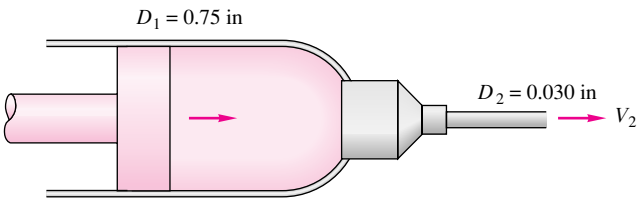

P3.23

advanced (*a*) if leakage in the plunger clearance is neglected and (*b*) if leakage is 10 percent of the needle flow?

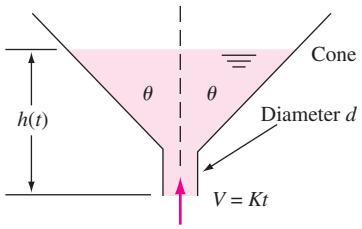

***P3.24** Water enters the bottom of the cone in Fig. P3.24 at a uniformly increasing average velocity $V = Kt$. If d is very small, derive an analytic formula for the water surface rise $h(t)$ for the condition $h = 0$ at $t = 0$. Assume incompressible flow.

P3.24

P3.25 As will be discussed in Chaps. 7 and 8, the flow of a stream U_0 past a blunt flat plate creates a broad low-velocity *wake* behind the plate. A simple model is given in Fig. P3.25, with only half of the flow shown due to symmetry. The velocity profile behind the plate is idealized as "dead air" (near-zero velocity) behind the plate, plus a higher velocity, decaying vertically above the wake according to the variation $u \approx U_0 + \Delta U\, e^{-z/L}$, where L is the plate height and $z = 0$ is the top of the wake. Find ΔU as a function of stream speed U_0.

P3.26 A thin layer of liquid, draining from an inclined plane, as in Fig. P3.26, will have a laminar velocity profile $u \approx U_0(2y/h - y^2/h^2)$, where U_0 is the surface velocity. If the

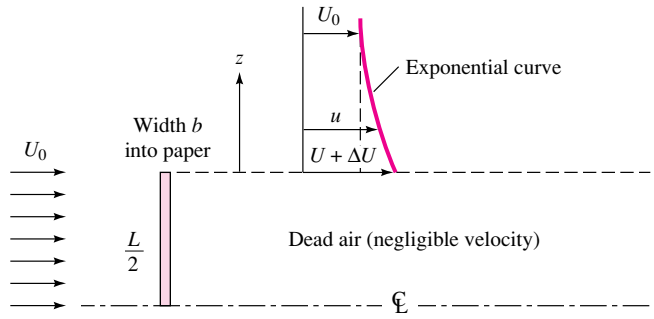

P3.25

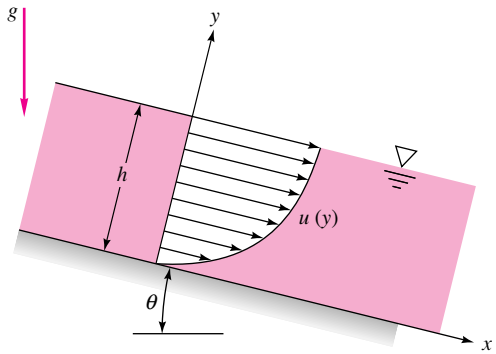

P3.26

plane has width b into the paper, determine the volume rate of flow in the film. Suppose that $h = 0.5$ in and the flow rate per foot of channel width is 1.25 gal/min. Estimate U_0 in ft/s.

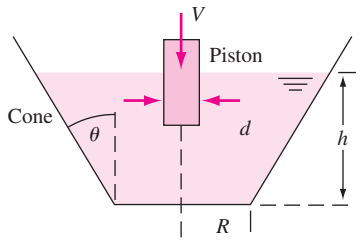

***P3.27** The cone frustum in Fig. P3.27 contains incompressible liquid to depth h. A solid piston of diameter d penetrates the surface at velocity V. Derive an analytic expression for the rate of rise dh/dt of the liquid surface.

P3.27

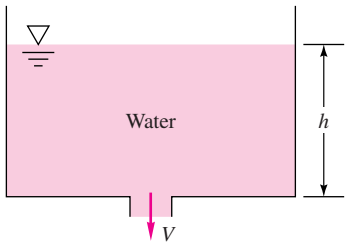

P3.28 According to Torricelli's theorem, the velocity of a fluid draining from a hole in a tank is $V \approx (2gh)^{1/2}$, where h is the depth of water above the hole, as in Fig. P3.28. Let the hole have area A_o and the cylindrical tank have cross-section area $A_b \gg A_o$. Derive a formula for the time to drain the tank completely from an initial depth h_o.

whi02172_ch03.qxd 25/10/02 6:44 PM Page 197 Sahuja 79:PQ240:whi02172_combined:PQ240-03:whi02172_ch03_Repro:

P3.28

P3.29 In elementary compressible flow theory (Chap. 9), compressed air will exhaust from a small hole in a tank at the mass flow rate $\dot{m} \approx C\rho$, where ρ is the air density in the tank and C is a constant. If ρ_0 is the initial density in a tank of volume $\mathcal{V}$, derive a formula for the density change $\rho(t)$ after the hole is opened. Apply your formula to the following case: a spherical tank of diameter 50 cm, with initial pressure 300 kPa and temperature 100°C, and a hole whose initial exhaust rate is 0.01 kg/s. Find the time required for the tank density to drop by 50 percent.

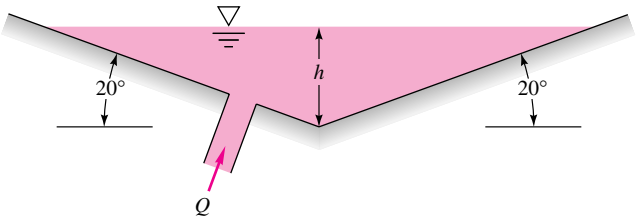

***P3.30** The V-shaped tank in Fig. P3.30 has width b into the paper and is filled from the inlet pipe at volume flow Q. Derive expressions for (*a*) the rate of change dh/dt and (*b*) the time required for the surface to rise from h_1 to h_2.

P3.30

P3.31 A bellows may be modeled as a deforming wedge-shaped volume as in Fig. P3.31. The check valve on the left (pleated) end is closed during the stroke. If b is the bellows width into the paper, derive an expression for outlet mass flow $\dot{m}_0$ as a function of stroke $\theta(t)$.

P3.32 Water at 20°C flows steadily through the piping junction in Fig. P3.32, entering section 1 at 20 gal/min. The average velocity at section 2 is 2.5 m/s. A portion of the flow is diverted through the showerhead, which contains 100 holes of 1-mm diameter. Assuming uniform shower flow, estimate the exit velocity from the showerhead jets.

P3.33 In some wind tunnels the test section is perforated to suck out fluid and provide a thin viscous boundary layer. The test section wall in Fig. P3.33 contains 1200 holes of 5-mm diameter each per square meter of wall area. The suction velocity through each hole is $V_s = 8$ m/s, and the test-section entrance velocity is $V_1 = 35$ m/s. Assuming incompressible steady flow of air at 20°C, compute (*a*) V_0, (*b*) V_2, and (*c*) V_f, in m/s.

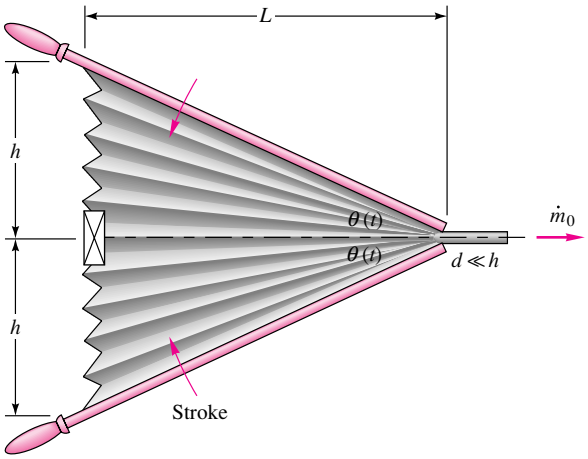

P3.31

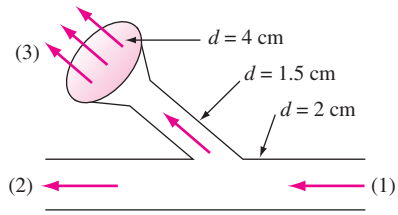

P3.32

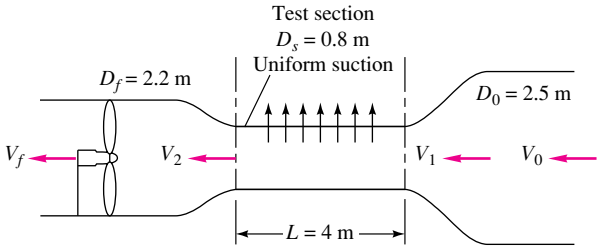

P3.33

P3.34 A rocket motor is operating steadily, as shown in Fig. P3.34. The products of combustion flowing out the exhaust nozzle approximate a perfect gas with a molecular weight of 28. For the given conditions calculate V_2 in ft/s.

P3.35 In contrast to the liquid rocket in Fig. P3.34, the solid-propellant rocket in Fig. P3.35 is self-contained and has no entrance ducts. Using a control volume analysis for the conditions shown in Fig. P3.35, compute the rate of mass loss of the propellant, assuming that the exit gas has a molecular weight of 28.

whi02172_ch03.qxd 25/10/02 6:44 PM Page 198 Sahuja 79:PQ240:whi02172_combined:PQ240-03:whi02172_ch03_Repro:

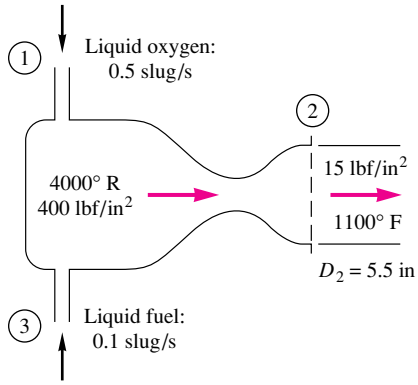

P3.34

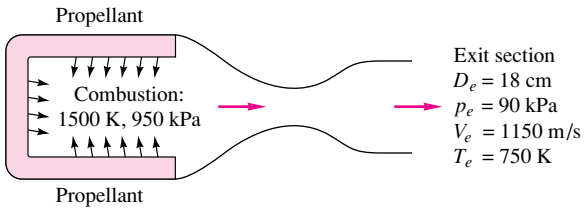

P3.35

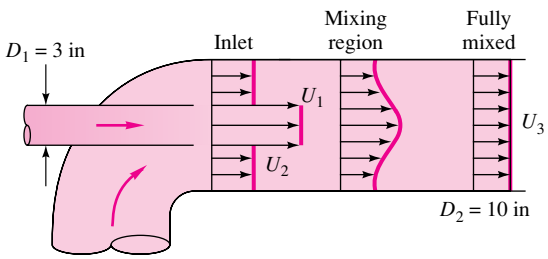

P3.36 The jet pump in Fig. P3.36 injects water at $U_1 = 40$ m/s through a 3-in-pipe and entrains a secondary flow of water $U_2 = 3$ m/s in the annular region around the small pipe. The two flows become fully mixed downstream, where U_3 is approximately constant. For steady incompressible flow, compute U_3 in m/s.

P3.36

P3.37 A solid steel cylinder, 4.5 cm in diameter and 12 cm long, with a mass of 1500 g, falls concentrically through a 5-cm-diameter vertical container filled with oil (SG = 0.89). Assuming the oil is incompressible, estimate the oil average velocity in the annular clearance between cylinder and container (*a*) relative to the container and (*b*) relative to the cylinder.

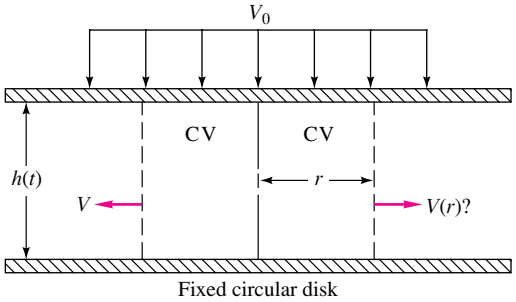

P3.38 An incompressible fluid in Fig. P3.38 is being squeezed outward between two large circular disks by the uniform downward motion V_0 of the upper disk. Assuming one-dimensional radial outflow, use the control volume shown to derive an expression for $V(r)$.

P3.38

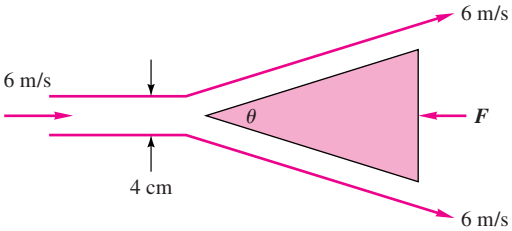

P3.39 A wedge splits a sheet of 20°C water, as shown in Fig. P3.39. Both wedge and sheet are very long into the paper. If the force required to hold the wedge stationary is $F = 124$ N per meter of depth into the paper, what is the angle θ of the wedge?

P3.39

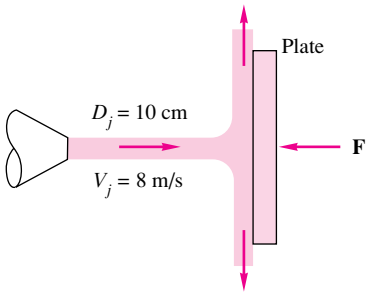

P3.40 The water jet in Fig. P3.40 strikes normal to a fixed plate. Neglect gravity and friction, and compute the force F in newtons required to hold the plate fixed.

P3.40

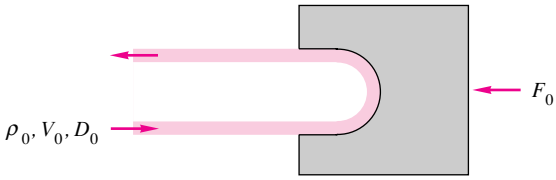

P3.41 In Fig. P3.41 the vane turns the water jet completely around. Find an expression for the maximum jet velocity V_0 if the maximum possible support force is F_0.

whi02172_ch03.qxd 25/10/02 6:44 PM Page 199 Sahuja 79:PQ240:whi02172_combined:PQ240-03:whi02172_ch03_Repro:

P3.41

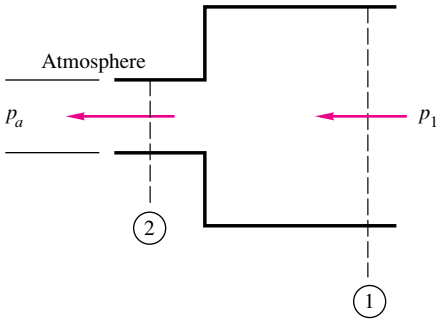

P3.42 A liquid of density ρ flows through the sudden contraction in Fig. P3.42 and exits to the atmosphere. Assume uniform conditions (p_1, V_1, D_1) at section 1 and (p_2, V_2, D_2) at section 2. Find an expression for the force F exerted by the fluid on the contraction.

P3.42

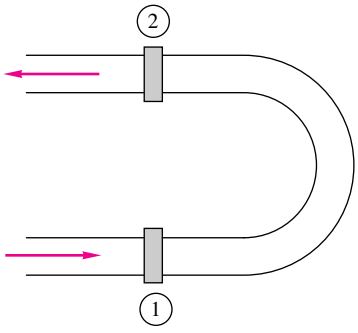

P3.43 Water at 20°C flows through a 5-cm-diameter pipe that has a 180° vertical bend, as in Fig. P3.43. The total length of pipe between flanges 1 and 2 is 75 cm. When the weight flow rate is 230 N/s, p_1 = 165 kPa and p_2 = 134 kPa. Neglecting pipe weight, determine the total force that the flanges must withstand for this flow.

P3.43

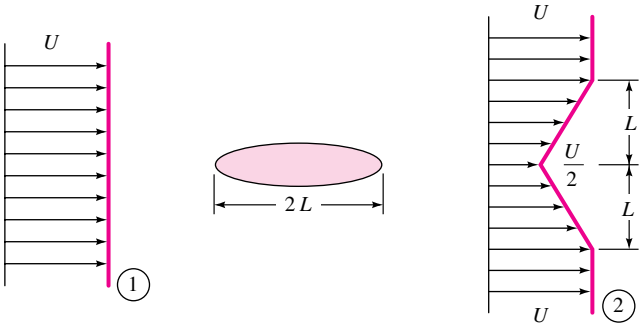

***P3.44** When a uniform stream flows past an immersed thick cylinder, a broad low-velocity wake is created downstream, idealized as a V shape in Fig. P3.44. Pressures p_1 and p_2 are approximately equal. If the flow is two-dimensional and incompressible, with width b into the paper, derive a formula for the drag force F on the cylinder. Rewrite your result in the form of a dimensionless *drag coefficient* based on body length $C_D = F/(\rho U^2 bL)$.

P3.44

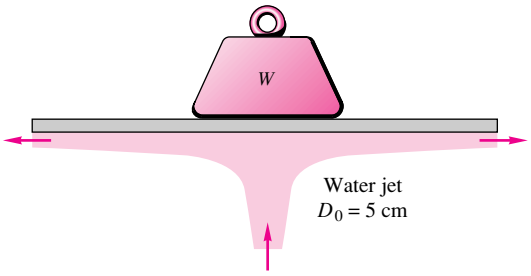

P3.45 In Fig. P3.45 a perfectly balanced weight and platform are supported by a steady water jet. If the total weight supported is 700 N, what is the proper jet velocity?

P3.45

P3.46 When a jet strikes an inclined fixed plate, as in Fig. P3.46, it breaks into two jets at 2 and 3 of equal velocity $V = V_{jet}$ but unequal fluxes αQ at 2 and $(1 - \alpha)Q$ at section 3, α being a fraction. The reason is that for frictionless flow the fluid can exert no tangential force F_t on the plate. The condition $F_t = 0$ enables us to solve for α. Perform this analysis, and find α as a function of the plate angle θ. Why doesn't the answer depend on the properties of the jet?

P3.47 A liquid jet of velocity V_j and diameter D_j strikes a fixed hollow cone, as in Fig. P3.47, and deflects back as a conical sheet at the same velocity. Find the cone angle θ for which the restraining force $F = \frac{3}{2}\rho A_j V_j^2$.

P3.48 The small boat in Fig. P3.48 is driven at a steady speed V_0 by a jet of compressed air issuing from a 3-cm-diameter hole at V_e = 343 m/s. Jet exit conditions are p_e = 1 atm and T_e = 30°C. Air drag is negligible, and the hull drag is kV_0^2, where $k \approx 19\ \text{N} \cdot \text{s}^2/\text{m}^2$. Estimate the boat speed V_0 in m/s.

whi02172_ch03.qxd 25/10/02 6:44 PM Page 200 Sahuja 79:PQ240:whi02172_combined:PQ240-03:whi02172_ch03_Repro:

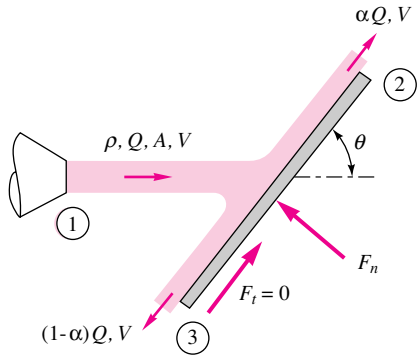

P3.46

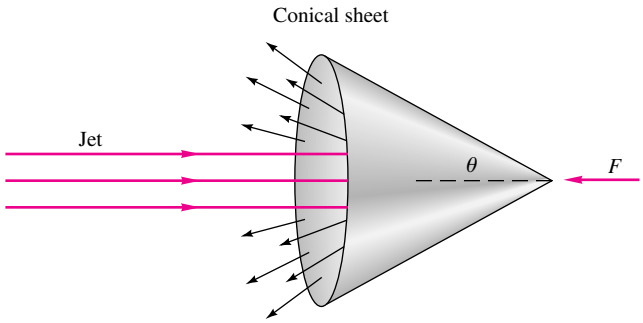

P3.47

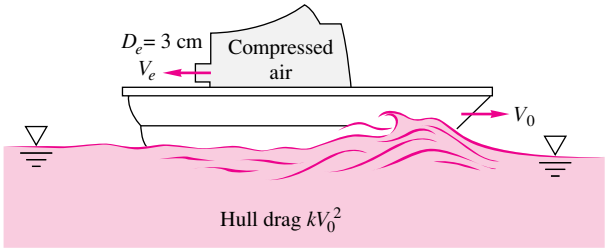

P3.48

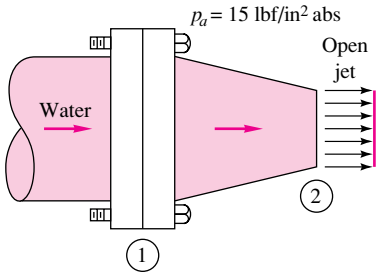

P3.49

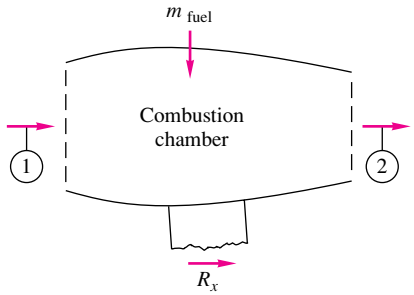

P3.50

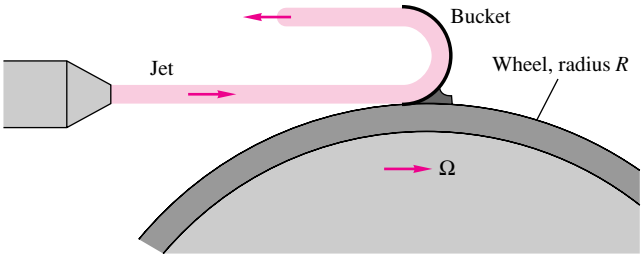

P3.51

P3.49 The horizontal nozzle in Fig. P3.49 has $D_1 = 12$ in and $D_2 = 6$ in, with inlet pressure $p_1 = 38$ lbf/in^{2}absolute and $V_2 = 56$ ft/s. For water at 20°C, compute the horizontal force provided by the flange bolts to hold the nozzle fixed.

P3.50 The jet engine on a test stand in Fig. P3.50 admits air at 20°C and 1 atm at section 1, where $A_1 = 0.5$ m^2 and $V_1 = 250$ m/s. The fuel-to-air ratio is 1:30. The air leaves section 2 at atmospheric pressure and higher temperature, where $V_2 = 900$ m/s and $A_2 = 0.4$ m^2. Compute the horizontal test stand reaction R_x needed to hold this engine fixed.

P3.51 A liquid jet of velocity V_j and area A_j strikes a single 180° bucket on a turbine wheel rotating at angular velocity Ω, as in Fig. P3.51. Derive an expression for the power P delivered to this wheel at this instant as a function of the system parameters. At what angular velocity is the maximum power delivered? How would your analysis differ if there were many, many buckets on the wheel, so that the jet was continually striking at least one bucket?

P3.52 The vertical gate in a water channel is partially open, as in Fig. P3.52. Assuming no change in water level and a hydrostatic pressure distribution, derive an expression for the streamwise force F_x on one-half of the gate as a function of $(\rho, h, w, \theta, V_1)$. Apply your result to the case of water at 20°C, $V_1 = 0.8$ m/s, $h = 2$ m, $w = 1.5$ m, and $\theta = 50°$.

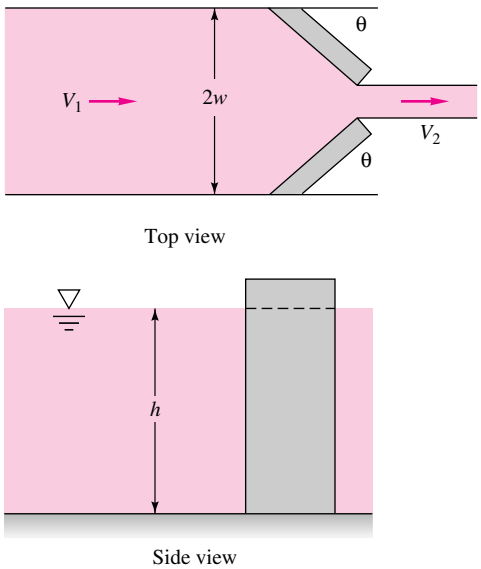

P3.53 Consider incompressible flow in the entrance of a circular tube, as in Fig. P3.53. The inlet flow is uniform, $u_1 = U_0$. The flow at section 2 is developed pipe flow.

whi02172_ch03.qxd 25/10/02 6:44 PM Page 201 Sahuja 79:PQ240:whi02172_combined:PQ240-03:whi02172_ch03_Repro:

P3.52

Find the wall drag force F as a function of (p_1, p_2, ρ, U_0, R) if the flow at section 2 is

(*a*) Laminar: $u_2 = u_{\max}\left(1 - \dfrac{r^2}{R^2}\right)$

(*b*) Turbulent: $u_2 \approx u_{\max}\left(1 - \dfrac{r}{R}\right)^{1/7}$

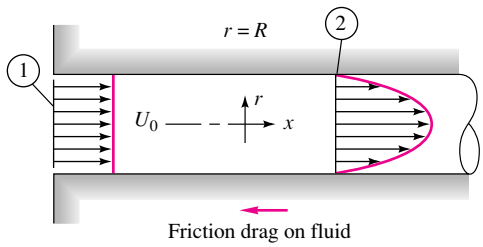

P3.53

P3.54 For the pipe-flow-reducing section of Fig. P3.54, $D_1 = 8$ cm, $D_2 = 5$ cm, and $p_2 = 1$ atm. All fluids are at 20°C. If $V_1 = 5$ m/s and the manometer reading is $h = 58$ cm, estimate the total force resisted by the flange bolts.

P3.55 In Fig. P3.55 the jet strikes a vane that moves to the right at constant velocity V_c on a frictionless cart. Compute (*a*) the force F_x required to restrain the cart and (*b*) the power P delivered to the cart. Also find the cart velocity for which (*c*) the force F_x is a maximum and (*d*) the power P is a maximum.

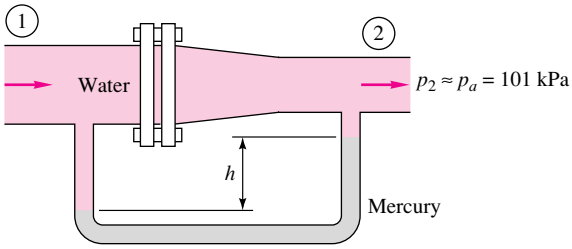

P3.54

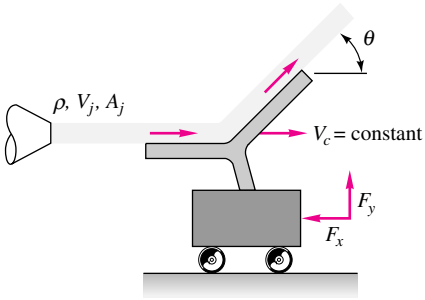

P3.55

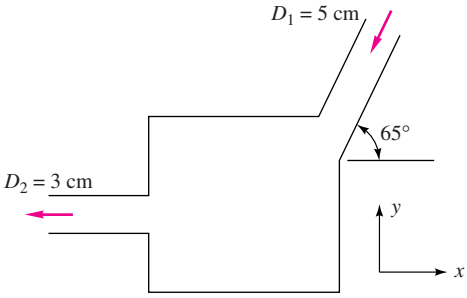

P3.56 Water at 20°C flows steadily through the box in Fig. P3.56, entering station (1) at 2 m/s. Calculate the (*a*) horizontal and (*b*) vertical forces required to hold the box stationary against the flow momentum.

P3.56

P3.57 Water flows through the duct in Fig. P3.57, which is 50 cm wide and 1 m deep into the paper. Gate *BC* completely closes the duct when $\beta = 90°$. Assuming one-dimensional flow, for what angle β will the force of the exit jet on the plate be 3 kN?

P3.58 The water tank in Fig. P3.58 stands on a frictionless cart and feeds a jet of diameter 4 cm and velocity 8 m/s, which is deflected 60° by a vane. Compute the tension in the supporting cable.

P3.59 When a pipe flow suddenly expands from A_1 to A_2, as in Fig. P3.59, low-speed, low-friction eddies appear in the corners and the flow gradually expands to A_2 downstream. Using the suggested control volume for incompressible

whi02172_ch03.qxd 25/10/02 6:44 PM Page 202 Sahuja 79:PQ240:whi02172_combined:PQ240-03:whi02172_ch03_Repro:

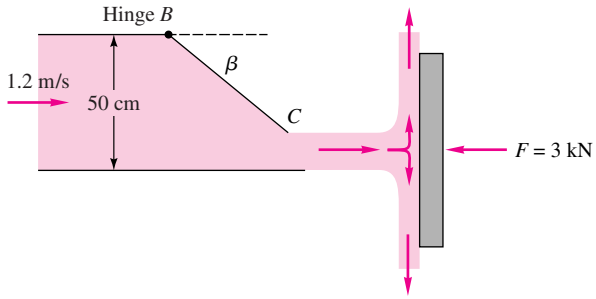

P3.57

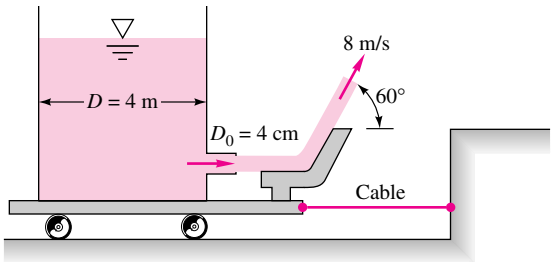

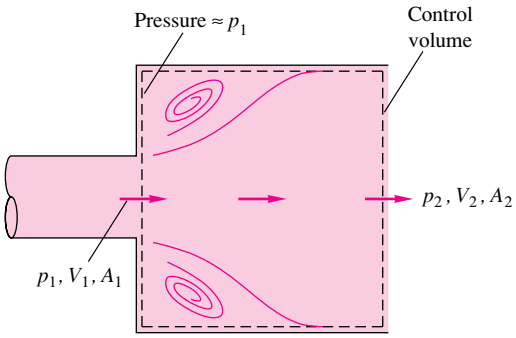

P3.58

steady flow and assuming that $p \approx p_1$ on the corner annular ring as shown, show that the downstream pressure is given by

$$p_2 = p_1 + \rho V_1^2 \frac{A_1}{A_2}\left(1 - \frac{A_1}{A_2}\right)$$

Neglect wall friction.

P3.59

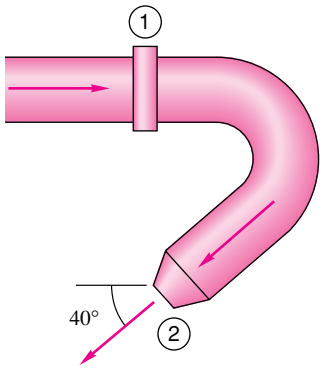

P3.60 Water at 20°C flows through the elbow in Fig. P3.60 and exits to the atmosphere. The pipe diameter is $D_1 = 10$ cm, while $D_2 = 3$ cm. At a weight flow rate of 150 N/s, the pressure $p_1 = 2.3$ atm (gage). Neglecting the weight of water and elbow, estimate the force on the flange bolts at section 1.

P3.60

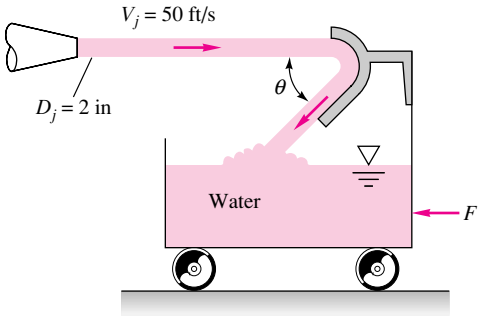

P3.61 A 20°C water jet strikes a vane mounted on a tank with frictionless wheels, as in Fig. P3.61. The jet turns and falls into the tank without spilling out. If $\theta = 30°$, evaluate the horizontal force F required to hold the tank stationary.

P3.61

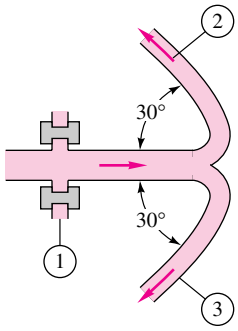

P3.62 Water at 20°C exits to the standard sea-level atmosphere through the split nozzle in Fig. P3.62. Duct areas are $A_1 = 0.02$ m^2 and $A_2 = A_3 = 0.008$ m^2. If $p_1 = 135$ kPa (absolute) and the flow rate is $Q_2 = Q_3 = 275$ m^3/h, compute the force on the flange bolts at section 1.

P3.62

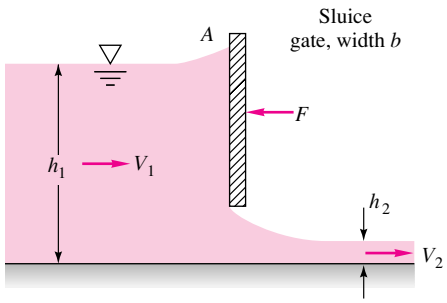

***P3.63** The sluice gate in Fig. P3.63 can control and measure flow in open channels. At sections 1 and 2, the flow is

whi02172_ch03.qxd 25/10/02 6:44 PM Page 203 Sahuja 79:PQ240:whi02172_combined:PQ240-03:whi02172_ch03_Repro:

uniform and the pressure is hydrostatic. The channel width is b into the paper. Neglecting bottom friction, derive an expression for the force F required to hold the gate. For what condition h_2/h_1 is the force largest? For very low velocity $V_1^2 \ll gh_1$, for what value of h_2/h_1 will the force be one-half of the maximum?

P3.63

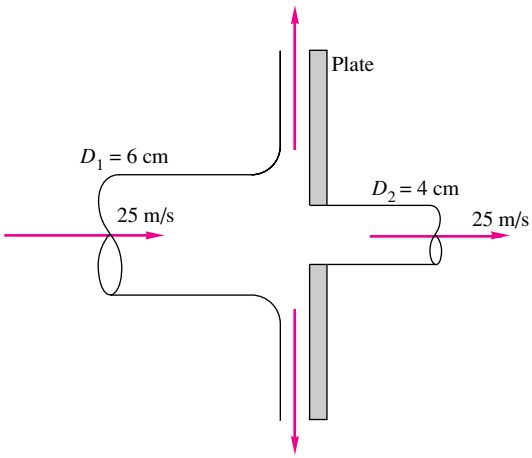

P3.64 The 6-cm-diameter 20°C water jet in Fig. P3.64 strikes a plate containing a hole of 4-cm diameter. Part of the jet passes through the hole, and part is deflected. Determine the horizontal force required to hold the plate.

P3.64

P3.65 The box in Fig. P3.65 has three 0.5-in holes on the right side. The volume flows of 20°C water shown are steady, but the details of the interior are not known. Compute the force, if any, that this water flow causes on the box.

P3.66 The tank in Fig. P3.66 weighs 500 N empty and contains 600 L of water at 20°C. Pipes 1 and 2 have equal diameters of 6 cm and equal steady volume flows of 300 m^3/h. What should the scale reading W be in N?

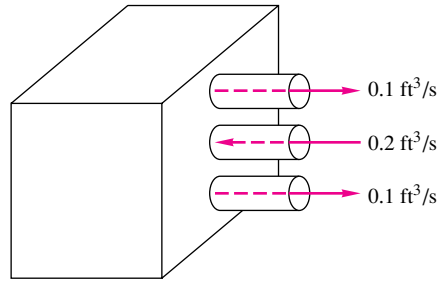

P3.65

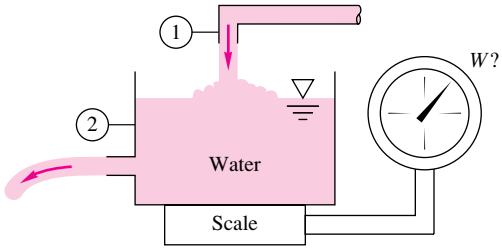

P3.66

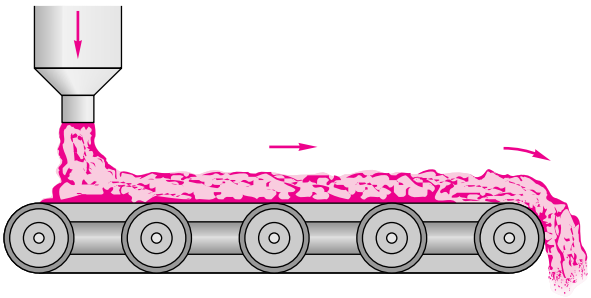

P3.67 Gravel is dumped from a hopper, at a rate of 650 N/s, onto a moving belt, as in Fig. P3.67. The gravel then passes off the end of the belt. The drive wheels are 80 cm in diameter and rotate clockwise at 150 r/min. Neglecting system friction and air drag, estimate the power required to drive this belt.

P3.67

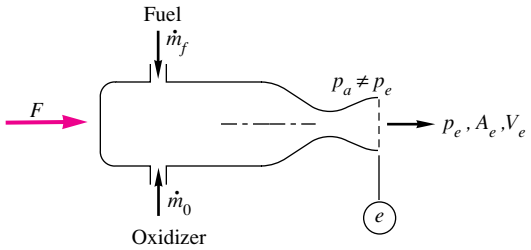

P3.68 The rocket in Fig. P3.68 has a supersonic exhaust, and the exit pressure p_e is not necessarily equal to p_a. Show that the force F required to hold this rocket on the test stand is $F = \rho_e A_e V_e^2 + A_e(p_e - p_a)$. Is this force F what we term the *thrust* of the rocket?

P3.69 A uniform rectangular plate, 40 cm long and 30 cm deep into the paper, hangs in air from a hinge at its top (the 30-cm side). It is struck in its center by a horizontal 3-cm-diameter jet of water moving at 8 m/s. If the gate has a mass of 16 kg, estimate the angle at which the plate will hang from the vertical.

whi02172_ch03.qxd 25/10/02 6:44 PM Page 204 Sahuja 79:PQ240:whi02172_combined:PQ240-03:whi02172_ch03_Repro:

P3.68

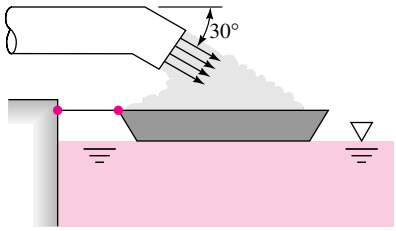

P3.70 The dredger in Fig. P3.70 is loading sand (SG = 2.6) onto a barge. The sand leaves the dredger pipe at 4 ft/s with a weight flux of 850 lbf/s. Estimate the tension on the mooring line caused by this loading process.

P3.70

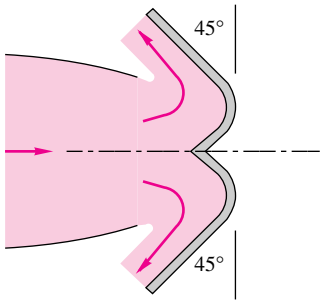

P3.71 Suppose that a deflector is deployed at the exit of the jet engine of Prob. P3.50, as shown in Fig. P3.71. What will the reaction R_x on the test stand be now? Is this reaction sufficient to serve as a braking force during airplane landing?

P3.71

***P3.72** When immersed in a uniform stream, a thick elliptical cylinder creates a broad downstream wake, as idealized in Fig. P3.72. The pressure at the upstream and downstream sections are approximately equal, and the fluid is water at 20°C. If $U_0 = 4$ m/s and $L = 80$ cm, estimate the drag force on the cylinder per unit width into the paper. Also compute the dimensionless drag coefficient $C_D = 2F/(\rho U_0^2 bL)$.

P3.73 A pump in a tank of water at 20°C directs a jet at 45 ft/s and 200 gal/min against a vane, as shown in Fig. P3.73.

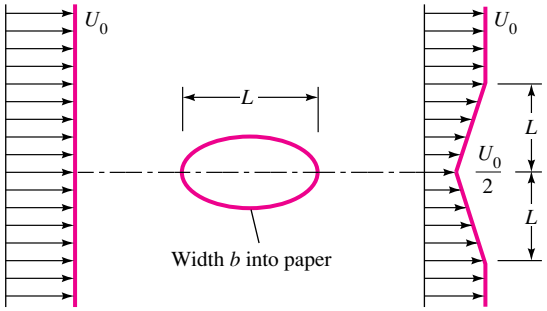

P3.72

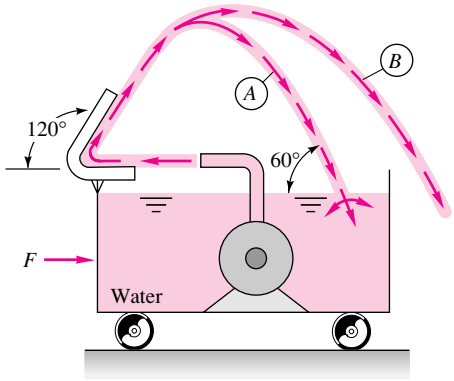

P3.73

Compute the force F to hold the cart stationary if the jet follows (*a*) path *A* or (*b*) path *B*. The tank holds 550 gal of water at this instant.

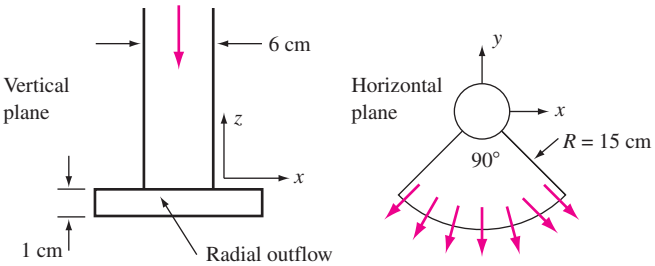

P3.74 Water at 20°C flows down through a vertical, 6-cm-diameter tube at 300 gal/min, as in Fig. P3.74. The flow then turns horizontally and exits through a 90° radial duct segment 1 cm thick, as shown. If the radial outflow is uniform and steady, estimate the forces (F_x, F_y, F_z) required to support this system against fluid momentum changes.

P3.74

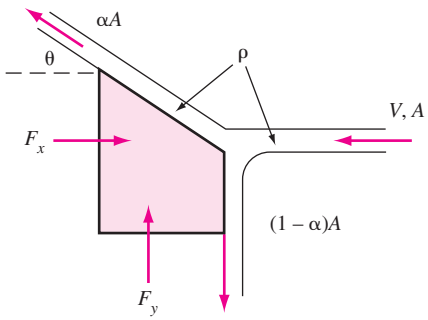

***P3.75** A jet of liquid of density ρ and area A strikes a block and splits into two jets, as in Fig. P3.75. Assume the

whi02172_ch03.qxd 25/10/02 6:44 PM Page 205 Sahuja 79:PQ240:whi02172_combined:PQ240-03:whi02172_ch03_Repro:

same velocity V for all three jets. The upper jet exits at an angle θ and area αA. The lower jet is turned 90° downward. Neglecting fluid weight, (*a*) derive a formula for the forces (F_x, F_y) required to support the block against fluid momentum changes. (*b*) Show that $F_y = 0$ only if $\alpha \geq 0.5$. (*c*) Find the values of α and θ for which both F_x and F_y are zero.

P3.75

P3.76 A two-dimensional sheet of water, 10 cm thick and moving at 7 m/s, strikes a fixed wall inclined at 20° with respect to the jet direction. Assuming frictionless flow, find (*a*) the normal force on the wall per meter of depth, and find the widths of the sheet deflected (*b*) upstream and (*c*) downstream along the wall.

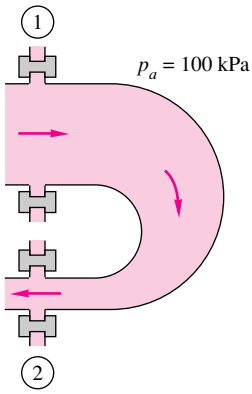

P3.77 Water at 20°C flows steadily through a reducing pipe bend, as in Fig. P3.77. Known conditions are $p_1 = 350$ kPa, $D_1 = 25$ cm, $V_1 = 2.2$ m/s, $p_2 = 120$ kPa, and $D_2 = 8$ cm. Neglecting bend and water weight, estimate the total force that must be resisted by the flange bolts.

P3.77

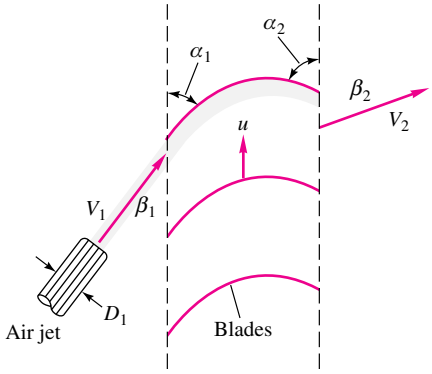

P3.78 A fluid jet of diameter D_1 enters a cascade of moving blades at absolute velocity V_1 and angle β_1, and it leaves at absolute velocity V_1 and angle β_2, as in Fig. P3.78. The blades move at velocity u. Derive a formula for the power P delivered to the blades as a function of these parameters.

P3.78

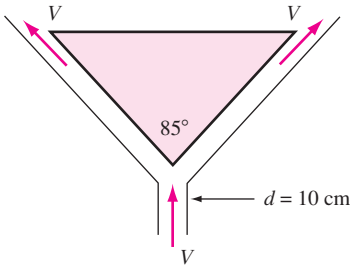

P3.79 Air at 20°C and 1 atm enters the bottom of an 85° conical flowmeter duct at a mass flow of 0.3 kg/s, as shown in Fig. P3.79. It is able to support a centered conical body by steady annular flow around the cone, as shown. The air velocity at the upper edge of the body equals the entering velocity. Estimate the weight of the body, in newtons.

P3.79

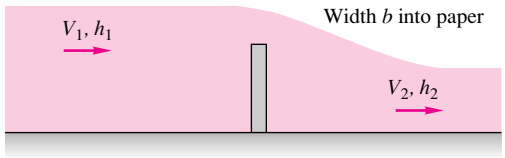

P3.80 A river of width b and depth h_1 passes over a submerged obstacle, or "drowned weir," in Fig. P3.80, emerging at a new flow condition (V_2, h_2). Neglect atmospheric pressure, and assume that the water pressure is hydrostatic at both sections 1 and 2. Derive an expression for the force exerted by the river on the obstacle in terms of V_1, h_1, h_2, b, ρ, and g. Neglect water friction on the river bottom.

P3.80

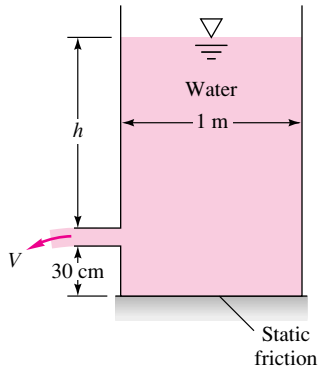

P3.81 Torricelli's idealization of efflux from a hole in the side of a tank is $V = \sqrt{2gh}$, as shown in Fig. P3.81. The cylindrical tank weighs 150 N when empty and contains water at 20°C. The tank bottom is on very smooth ice (static friction coefficient $\zeta \approx 0.01$). The hole diameter

whi02172_ch03.qxd 25/10/02 6:44 PM Page 206 Sahuja 79:PQ240:whi02172_combined:PQ240-03:whi02172_ch03_Repro:

is 9 cm. For what water depth h will the tank just begin to move to the right?

P3.81

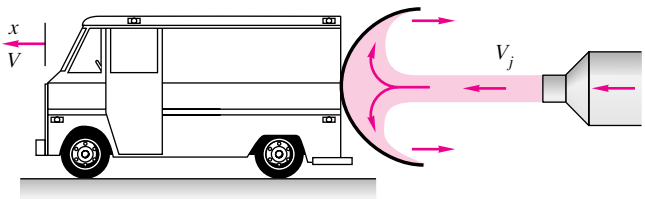

***P3.82** The model car in Fig. P3.82 weighs 17 N and is to be accelerated from rest by a 1-cm-diameter water jet moving at 75 m/s. Neglecting air drag and wheel friction, estimate the velocity of the car after it has moved forward 1 m.

P3.82

P3.83 Gasoline at 20°C is flowing at $V_1 = 12$ m/s in a 5-cm-diameter pipe when it encounters a 1-m length of uniform radial wall suction. At the end of this suction region, the average fluid velocity has dropped to $V_2 = 10$ m/s. If $p_1 = 120$ kPa, estimate p_2 if the wall friction losses are neglected.

P3.84 Air at 20°C and 1 atm flows in a 25-cm-diameter duct at 15 m/s, as in Fig. P3.84. The exit is choked by a 90° cone, as shown. Estimate the force of the airflow on the cone.

P3.85 The thin-plate orifice in Fig. P3.85 causes a large pressure drop. For 20°C water flow at 500 gal/min, with pipe $D = 10$ cm and orifice $d = 6$ cm, $p_1 - p_2 \approx 145$ kPa. If the wall friction is negligible, estimate the force of the water on the orifice plate.

P3.86 For the water jet pump of Prob. P3.36, add the following data: $p_1 = p_2 = 25$ lbf/in^2, and the distance between sections 1 and 3 is 80 in. If the average wall shear stress between sections 1 and 3 is 7 lbf/ft^2, estimate the pressure p_3. Why is it higher than p_1?

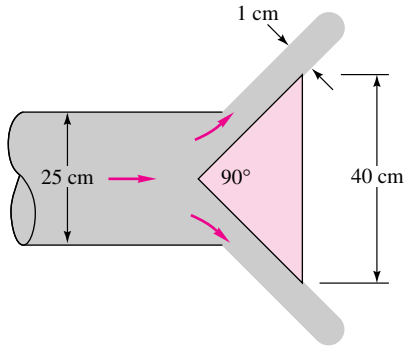

P3.84

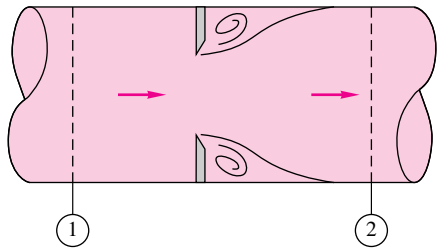

P3.85

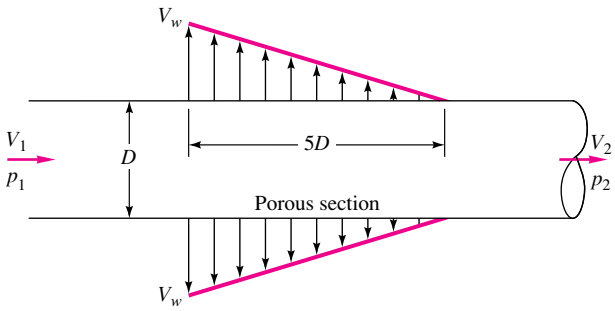

P3.87 Figure P3.87 simulates a *manifold* flow, with fluid removed from a porous wall or perforated section of pipe. Assume incompressible flow with negligible wall friction and small suction $V_w \ll V_1$. If (p_1, V_1, V_w, ρ, D) are known, derive expressions for (*a*) V_2 and (*b*) p_2.

P3.87

P3.88 The boat in Fig. P3.88 is jet-propelled by a pump that develops a volume flow rate Q and ejects water out the stern at velocity V_j. If the boat drag force is $F = kV^2$, where k is a constant, develop a formula for the steady forward speed V of the boat.

P3.89 Consider Fig. P3.36 as a general problem for analysis of a mixing ejector pump. If all conditions (p, ρ, V) are

whi02172_ch03.qxd 25/10/02 6:44 PM Page 207 Sahuja 79:PQ240:whi02172_combined:PQ240-03:whi02172_ch03_Repro:

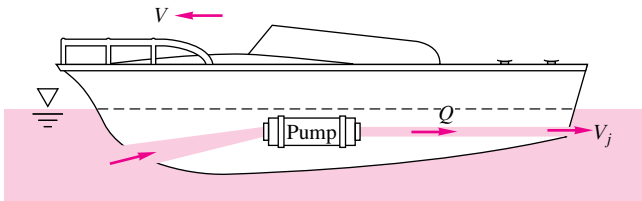

P3.88

known at sections 1 and 2 and if the wall friction is negligible, derive formulas for estimating (*a*) V_3 and (*b*) p_3.

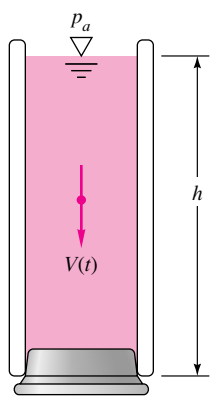

P3.90 As shown in Fig. P3.90, a liquid column of height h is confined in a vertical tube of cross-sectional area A by a stopper. At $t = 0$ the stopper is suddenly removed, exposing the bottom of the liquid to atmospheric pressure. Using a control volume analysis of mass and vertical momentum, derive the differential equation for the downward motion $V(t)$ of the liquid. Assume one-dimensional, incompressible, frictionless flow.

P3.90

P3.91 Extend Prob. P3.90 to include a linear (laminar) average wall shear stress resistance of the form $\tau \approx cV$, where c is a constant. Find the differential equation for dV/dt and then solve for $V(t)$, assuming for simplicity that the wall area remains constant.

***P3.92** A more involved version of Prob. P3.90 is the elbow-shaped tube in Fig. P3.92, with constant cross-sectional area A and diameter $D \ll h, L$. Assume incompressible flow, neglect friction, and derive a differential equation for dV/dt when the stopper is opened. *Hint:* Combine two control volumes, one for each leg of the tube.

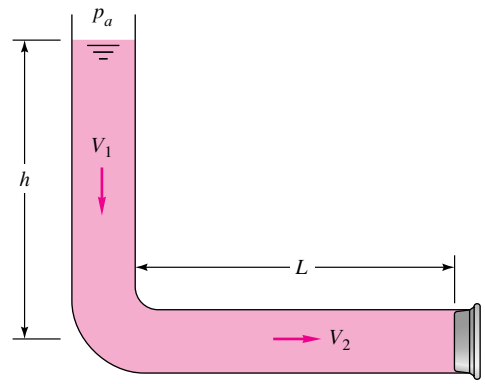

P3.93 Extend Prob. P3.92 to include a linear (laminar) average wall shear stress resistance of the form $\tau \approx cV$, where c is a constant. Find the differential equation for dV/dt and then solve for $V(t)$, assuming for simplicity that the wall area remains constant.

P3.92

P3.94 Attempt a numerical solution of Prob. P3.93 for SAE 30 oil at 20°C. Let $h = 20$ cm, $L = 15$ cm, and $D = 4$ mm. Use the laminar shear approximation from Sec. 6.4: $\tau \approx 8\mu V/D$, where μ is the fluid viscosity. Account for the decrease in wall area wetted by the fluid. Solve for the time required to empty (*a*) the vertical leg and (*b*) the horizontal leg.

P3.95 Attempt a numerical solution of Prob. P3.93 for mercury at 20°C. Let $h = 20$ cm, $L = 15$ cm, and $D = 4$ mm. For mercury the flow will be *turbulent*, with the wall shear stress estimated from Sec. 6.6: $\tau \approx 0.005\rho V^2$, where ρ is the fluid density. Account for the decrease in wall area wetted by the fluid. Solve for the time required to empty (*a*) the vertical leg and (*b*) the horizontal leg. Compare with a frictionless flow solution.

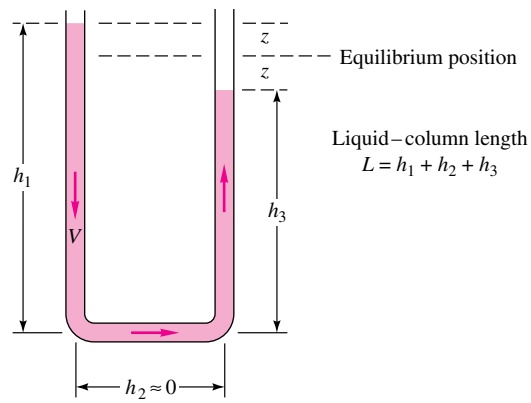

P3.96 Extend Prob. P3.90 to the case of the liquid motion in a frictionless U-tube whose liquid column is displaced a distance Z upward and then released, as in Fig. P3.96. Neglect the short horizontal leg, and combine control volume analyses for the left and right legs to derive a single differential equation for $V(t)$ of the liquid column.

P3.96

whi02172_ch03.qxd 25/10/02 6:44 PM Page 208 Sahuja 79:PQ240:whi02172_combined:PQ240-03:whi02172_ch03_Repro:

***P3.97** Extend Prob. P3.96 to include a linear (laminar) average wall shear stress resistance of the form $\tau \approx 8\mu V/D$, where μ is the fluid viscosity. Find the differential equation for dV/dt and then solve for $V(t)$, assuming an initial displacement $z = z_0$, $V = 0$ at $t = 0$. The result should be a damped oscillation tending toward $z = 0$.

***P3.98** As an extension of Example 3.10, let the plate and its cart (see Fig. 3.10*a*) be unrestrained horizontally, with frictionless wheels. Derive (*a*) the equation of motion for cart velocity $V_c(t)$ and (*b*) a formula for the time required for the cart to accelerate from rest to 90 percent of the jet velocity (assuming the jet continues to strike the plate horizontally). (*c*) Compute numerical values for part (*b*) using the conditions of Example 3.10 and a cart mass of 2 kg.

P3.99 Let the rocket of Fig. E3.12 start at $z = 0$, with constant exit velocity and exit mass flow, and rise vertically with zero drag. (*a*) Show that, as long as fuel burning continues, the vertical height $S(t)$ reached is given by

$$S = \frac{V_e M_o}{\dot{m}}[\zeta \ln\zeta - \zeta + 1], \text{ where } \zeta = 1 - \frac{\dot{m}t}{M_o}$$

(*b*) Apply this to the case $V_e = 1500$ m/s and $M_o = 1000$ kg to find the height reached after a burn of 30 seconds, when the final rocket mass is 400 kg.

P3.100 Suppose that the solid-propellant rocket of Prob. P3.35 is built into a missile of diameter 70 cm and length 4 m. The system weighs 1800 N, which includes 700 N of propellant. Neglect air drag. If the missile is fired vertically from rest at sea level, estimate (*a*) its velocity and height at fuel burnout and (*b*) the maximum height it will attain.

P3.101 Modify Prob. P3.100 by accounting for air drag on the missile $F \approx C\rho D^2 V^2$, where $C \approx 0.02$, ρ is the air density, D is the missile diameter, and V is the missile velocity. Solve numerically for (*a*) the velocity and altitude at burnout and (*b*) the maximum altitude attained.

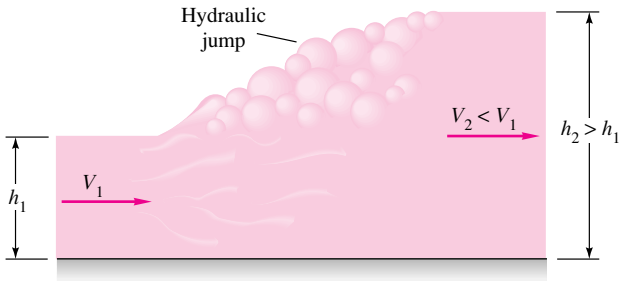

P3.102 As can often be seen in a kitchen sink when the faucet is running, a high-speed channel flow (V_1, h_1) may "jump" to a low-speed, low-energy condition (V_2, h_2) as in Fig. P3.102. The pressure at sections 1 and 2 is approximately hydrostatic, and wall friction is negligible. Use the continuity and momentum relations to find h_2 and V_2 in terms of (h_1, V_1).

***P3.103** Suppose that the solid-propellant rocket of Prob. P3.35 is mounted on a 1000-kg car to propel it up a long slope of 15°. The rocket motor weighs 900 N, which includes 500 N of propellant. If the car starts from rest when the rocket is fired, and if air drag and wheel friction are neglected, estimate the maximum distance that the car will travel up the hill.

P3.102

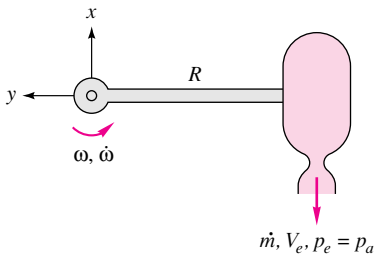

P3.104 A rocket is attached to a rigid horizontal rod hinged at the origin as in Fig. P3.104. Its initial mass is M_0, and its exit properties are $\dot{m}$ and V_e relative to the rocket. Set up the differential equation for rocket motion, and solve for the angular velocity $\omega(t)$ of the rod. Neglect gravity, air drag, and the rod mass.

P3.104

P3.105 Extend Prob. P3.104 to the case where the rocket has a linear air drag force $F = cV$, where c is a constant. Assuming no burnout, solve for $\omega(t)$ and find the *terminal* angular velocity—that is, the final motion when the angular acceleration is zero. Apply to the case $M_0 = 6$ kg, $R = 3$ m, $\dot{m} = 0.05$ kg/s, $V_e = 1100$ m/s, and $c = 0.075$ N · s/m to find the angular velocity after 12 s of burning.

P3.106 Extend Prob. P3.104 to the case where the rocket has a quadratic air drag force $F = kV^2$, where k is a constant. Assuming no burnout, solve for $\omega(t)$ and find the *terminal* angular velocity—that is, the final motion when the angular acceleration is zero. Apply to the case $M_0 = 6$ kg, $R = 3$ m, $m = 0.05$ kg/s, $V_e = 1100$ m/s, and $k = 0.0011$ N · s^2/m^2 to find the angular velocity after 12 s of burning.

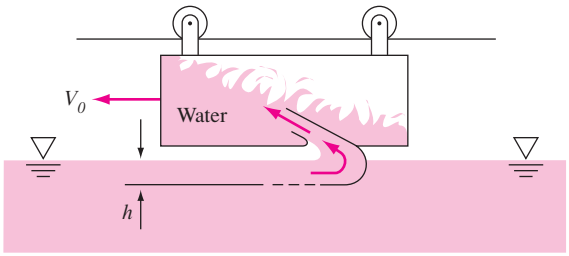

P3.107 The cart in Fig. P3.107 moves at constant velocity $V_0 = 12$ m/s and takes on water with a scoop 80 cm wide that dips $h = 2.5$ cm into a pond. Neglect air drag and wheel friction. Estimate the force required to keep the cart moving.

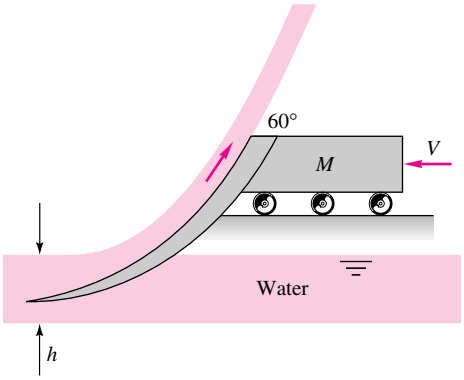

***P3.108** A rocket sled of mass M is to be decelerated by a scoop, as in Fig. P3.108, which has width b into the paper and

whi02172_ch03.qxd 25/10/02 6:44 PM Page 209 Sahuja 79:PQ240:whi02172_combined:PQ240-03:whi02172_ch03_Repro:

P3.107

dips into the water a depth h, creating an upward jet at 60°. The rocket thrust is T to the left. Let the initial velocity be V_0, and neglect air drag and wheel friction. Find an expression for $V(t)$ of the sled for (*a*) $T = 0$ and (*b*) finite $T \neq 0$.

P3.108

P3.109 Apply Prob. P3.108 to the following case: $M_{\text{total}} = 900$ kg, $b = 60$ cm, $h = 2$ cm, and $V_0 = 120$ m/s, with the rocket of Prob. P3.35 attached and burning. Estimate V after 3 s.

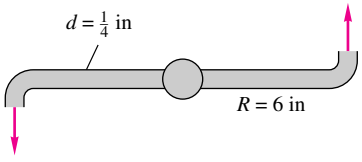

P3.110 The horizontal lawn sprinkler in Fig. P3.110 has a water flow rate of 4.0 gal/min introduced vertically through the center. Estimate (*a*) the retarding torque required to keep the arms from rotating and (*b*) the rotation rate (r/min) if there is no retarding torque.

P3.110

P3.111 In Prob. P3.60 find the torque caused around flange 1 if the center point of exit 2 is 1.2 m directly below the flange center.

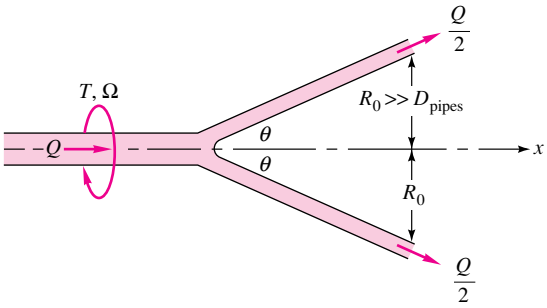

P3.112 The wye joint in Fig. P3.112 splits the pipe flow into equal amounts $Q/2$, which exit, as shown, a distance R_0 from the axis. Neglect gravity and friction. Find an expression for the torque T about the x axis required to keep the system rotating at angular velocity Ω.

P3.112

P3.113 Modify Example 3.14 so that the arm starts from rest and spins up to its final rotation speed. The moment of inertia of the arm about O is I_0. Neglecting air drag, find $d\omega/dt$ and integrate to determine the angular velocity $\omega(t)$, assuming $\omega = 0$ at $t = 0$.

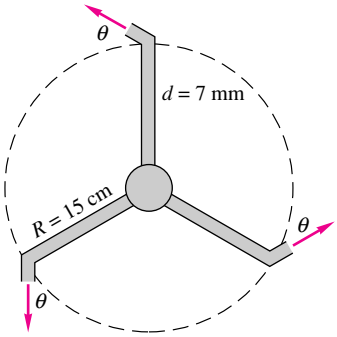

P3.114 The three-arm lawn sprinkler of Fig. P3.114 receives 20°C water through the center at 2.7 m^3/h. If collar friction is negligible, what is the steady rotation rate in r/min for (*a*) $\theta = 0°$ and (*b*) $\theta = 40°$?

P3.114

P3.115 Water at 20°C flows at 30 gal/min through the 0.75-in-diameter double pipe bend of Fig. P3.115. The pressures are $p_1 = 30$ lbf/in^2 and $p_2 = 24$ lbf/in^2. Compute the torque T at point B necessary to keep the pipe from rotating.

P3.116 The centrifugal pump of Fig. P3.116 has a flow rate Q and exits the impeller at an angle θ_2 relative to the blades, as shown. The fluid enters axially at section 1. Assuming incompressible flow at shaft angular velocity ω, derive a formula for the power P required to drive the impeller.

whi02172_ch03.qxd 25/10/02 6:44 PM Page 210 Sahuja 79:PQ240:whi02172_combined:PQ240-03:whi02172_ch03_Repro:

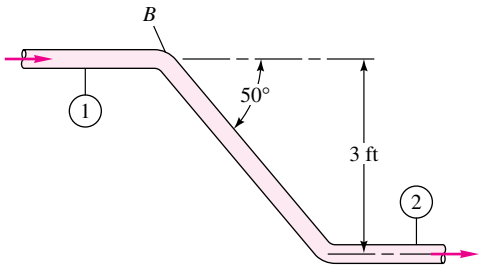

P3.115

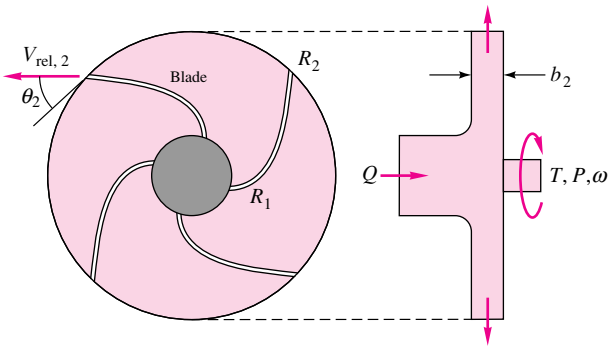

P3.116

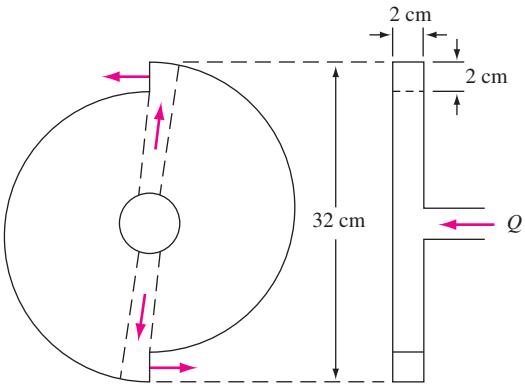

P3.117 A simple turbomachine is constructed from a disk with two internal ducts that exit tangentially through square holes, as in Fig. P3.117. Water at 20°C enters normal to the disk at the center, as shown. The disk must drive, at 250 r/min, a small device whose retarding torque is 1.5 N · m. What is the proper mass flow of water, in kg/s?

P3.117

P3.118 Reverse the flow in Fig. P3.116, so that the system operates as a radial-inflow *turbine*. Assuming that the outflow into section 1 has no tangential velocity, derive an expression for the power P extracted by the turbine.

P3.119 Revisit the turbine cascade system of Prob. P3.78, and derive a formula for the power P delivered, using the *angular* momentum theorem of Eq. (3.55).

P3.120 A centrifugal pump impeller delivers 4000 gal/min of water at 20°C with a shaft rotation rate of 1750 r/min. Neglect losses. If $r_1 = 6$ in, $r_2 = 14$ in, $b_1 = b_2 = 1.75$ in, $V_{t1} = 10$ ft/s, and $V_{t2} = 110$ ft/s, compute the absolute velocities (*a*) V_1 and (*b*) V_2 and (*c*) the horsepower required. (*d*) Compare with the ideal horsepower required.

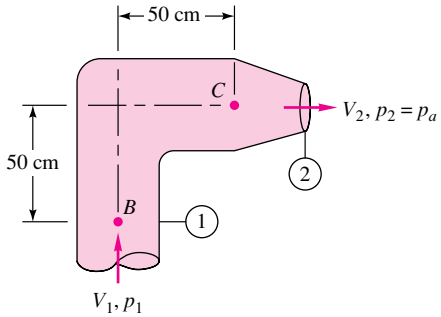

P3.121 The pipe bend of Fig. P3.121 has $D_1 = 27$ cm and $D_2 = 13$ cm. When water at 20°C flows through the pipe at 4000 gal/min, $p_1 = 194$ kPa (gage). Compute the torque required at point B to hold the bend stationary.

P3.121

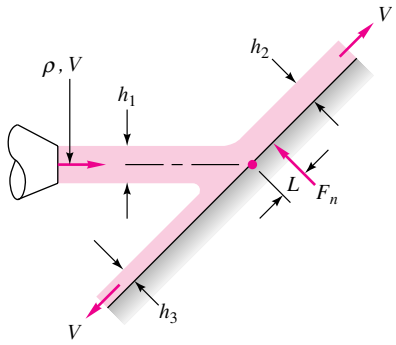

***P3.122** Extend Prob. P3.46 to the problem of computing the center of pressure L of the normal face F_n, as in Fig. P3.122. (At the center of pressure, no moments are required to hold the plate at rest.) Neglect friction. Express your result in terms of the sheet thickness h_1 and the angle θ between the plate and the oncoming jet 1.

P3.122

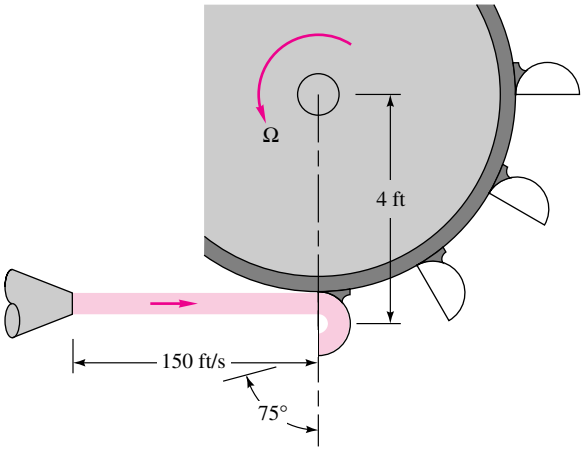

P3.123 The waterwheel in Fig. P3.123 is being driven at 200 r/min by a 150-ft/s jet of water at 20°C. The jet diameter is 2.5 in. Assuming no losses, what is the

whi02172_ch03.qxd 25/10/02 6:44 PM Page 211 Sahuja 79:PQ240:whi02172_combined:PQ240-03:whi02172_ch03_Repro:

horsepower developed by the wheel? For what speed Ω r/min will the horsepower developed be a maximum? Assume that there are many buckets on the waterwheel.

P3.123

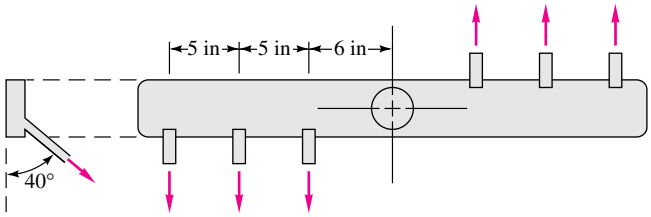

P3.124 A rotating dishwasher arm delivers at 60°C to six nozzles, as in Fig. P3.124. The total flow rate is 3.0 gal/min. Each nozzle has a diameter of $\frac{3}{16}$ in. If the nozzle flows are equal and friction is neglected, estimate the steady rotation rate of the arm, in r/min.

P3.124

***P3.125** A liquid of density ρ flows through a 90° bend as shown in Fig. P3.125 and issues vertically from a uniformly porous section of length L. Neglecting pipe and liquid weight, derive an expression for the torque M at point 0 required to hold the pipe stationary.

P3.126 There is a steady isothermal flow of water at 20°C through the device in Fig. P3.126. Heat-transfer, gravity, and temperature effects are negligible. Known data are $D_1 = 9$ cm, $Q_1 = 220$ m^3/h, $p_1 = 150$ kPa, $D_2 = 7$ cm, $Q_2 = 100$ m^3/h, $p_2 = 225$ kPa, $D_3 = 4$ cm, and $p_3 = 265$ kPa. Compute the rate of shaft work done for this device and its direction.

P3.127 A power plant on a river, as in Fig. P3.127, must eliminate 55 MW of waste heat to the river. The river conditions upstream are $Q_i = 2.5$ m^3/s and $T_i = 18$°C. The river is 45 m wide and 2.7 m deep. If heat losses to the atmosphere and ground are negligible, estimate the downstream river conditions (Q_0, T_0).

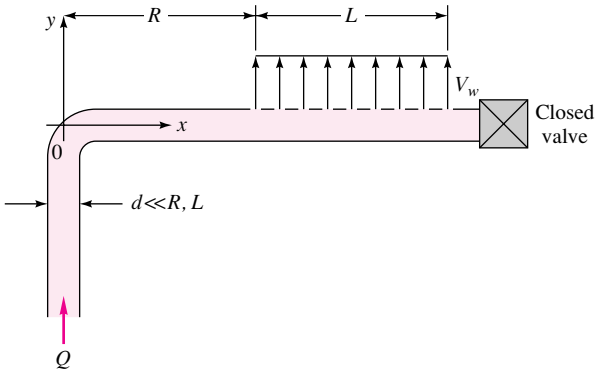

P3.125

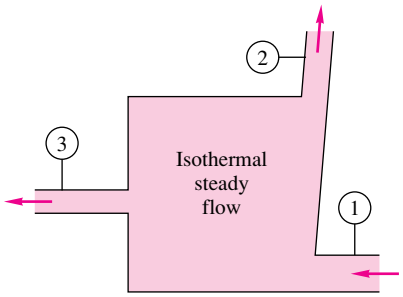

P3.126

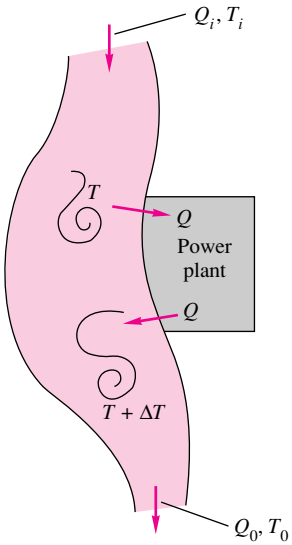

P3.127

whi02172_ch03.qxd 25/10/02 6:44 PM Page 212 Sahuja 79:PQ240:whi02172_combined:PQ240-03:whi02172_ch03_Repro:

P3.128 For the conditions of Prob. P3.127, if the power plant is to heat the nearby river water by no more than 12°C, what should be the minimum flow rate Q, in m^3/s, through the plant heat exchanger? How will the value of Q affect the downstream conditions (Q_0, T_0)?

P3.129 Multnomah Falls in the Columbia River Gorge has a sheer drop of 543 ft. Using the steady flow energy equation, estimate the water temperature change in °F caused by this drop.

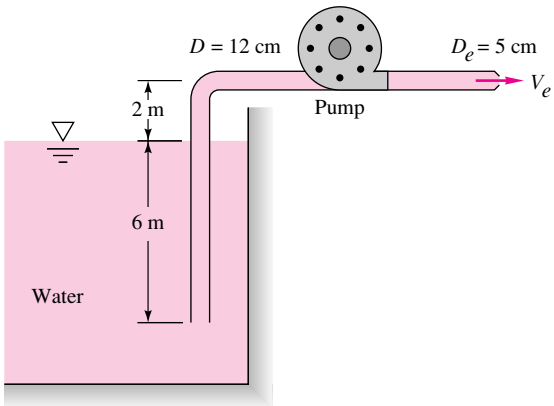

P3.130 When the pump in Fig. P3.130 draws 220 m^3/h of water at 20°C from the reservoir, the total friction head loss is 5 m. The flow discharges through a nozzle to the atmosphere. Estimate the pump power in kW delivered to the water.

P3.130

P3.131 When the pump in Fig. P3.130 delivers 25 kW of power to the water, the friction head loss is 4 m. Estimate (*a*) the exit velocity V_e and (*b*) the flow rate Q.

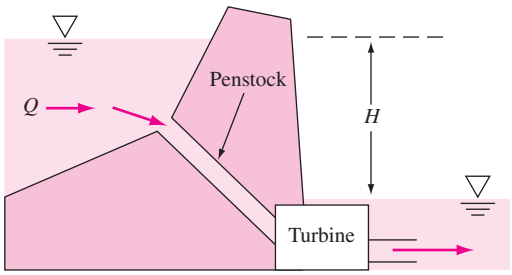

P3.132 Consider a turbine extracting energy from a penstock in a dam, as in Fig. P3.132. For turbulent pipe flow (Chap. 6), the friction head loss is approximately $h_f = CQ^2$, where the constant C depends on penstock dimensions and the properties of water. Show that, for a given penstock geometry and variable river flow Q, the maximum turbine power possible in this case is $P_{max} = 2\rho gHQ/3$ and occurs when the flow rate is $Q = \sqrt{H/(3C)}$.

P3.132

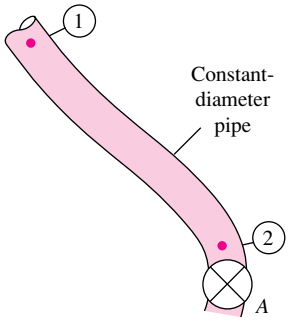

P3.133 The long pipe in Fig. P3.133 is filled with water at 20°C. When valve A is closed, $p_1 - p_2 = 75$ kPa. When the valve is open and water flows at 500 m^3/h, $p_1 - p_2 = 160$ kPa. What is the friction head loss between 1 and 2, in m, for the flowing condition?

P3.133

P3.134 A 36-in-diameter pipeline carries oil (SG = 0.89) at 1 million barrels per day (bbl/day) (1 bbl = 42 U.S. gal). The friction head loss is 13 ft/1000 ft of pipe. It is planned to place pumping stations every 10 mi along the pipe. Estimate the horsepower that must be delivered to the oil by each pump.

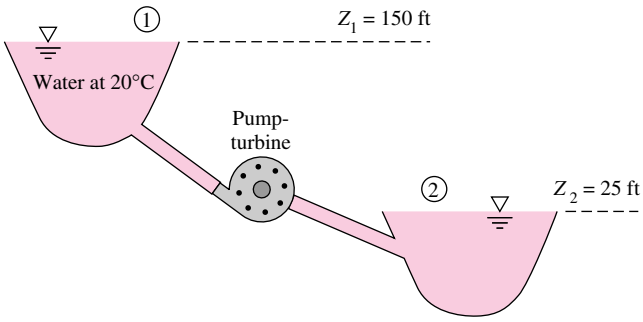

P3.135 The *pump-turbine* system in Fig. P3.135 draws water from the upper reservoir in the daytime to produce power for a city. At night, it pumps water from lower to upper reservoirs to restore the situation. For a design flow rate of 15,000 gal/min in either direction, the friction head loss is 17 ft. Estimate the power in kW (*a*) extracted by the turbine and (*b*) delivered by the pump.

P3.135

P3.136 Water at 20°C is delivered from one reservoir to another through a long 8-cm-diameter pipe. The lower reservoir has a surface elevation $z_2 = 80$ m. The friction loss in the pipe is correlated by the formula $h_{loss} \approx 17.5(V^2/2g)$, where V is the average velocity in the pipe. If the steady flow rate through the pipe is 500 gallons per minute, estimate the surface elevation of the higher reservoir.

whi02172_ch03.qxd 25/10/02 6:44 PM Page 213 Sahuja 79:PQ240:whi02172_combined:PQ240-03:whi02172_ch03_Repro:

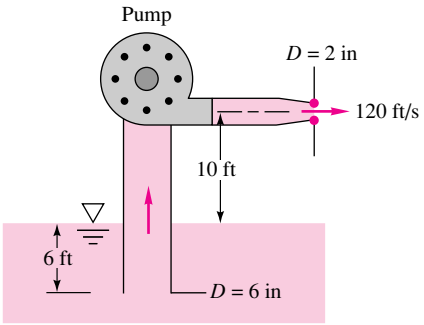

P3.137 A fireboat draws seawater (SG = 1.025) from a submerged pipe and discharges it through a nozzle, as in Fig. P3.137. The total head loss is 6.5 ft. If the pump efficiency is 75 percent, what horsepower motor is required to drive it?

P3.137

***P3.138** Students in the fluid mechanics laboratory at Penn State use a very simple device to measure the viscosity of water as a function of temperature. The viscometer, shown in Fig. P3.138, consists of a tank, a long vertical capillary tube, a graduated cylinder, a thermometer, and a stopwatch. Because the tube has such a small diameter, the flow remains laminar. Because the tube is so long, entrance losses are negligible. It will be shown in Chap. 6 that the laminar head loss through a long pipe is given by $h_{f\text{-laminar}} = (32\mu LV)/(\rho g d^2)$, where V is the average speed through the pipe. (*a*) In a given experiment, diameter d, length L, and water level height H are known, and volume flow rate Q is measured with the stopwatch and graduated cylinder. The temperature of the water is also measured. The water density at this temperature is obtained by weighing a known volume of water. Write an expression for the viscosity of the water as a function of these variables. (*b*) Here are some actual data from an experiment: $T = 16.5°C$, $\rho = 998.7$ kg/m^3, $d = 0.041$ in, $Q = 0.310$ mL/s, $L = 36.1$ in, and $H = 0.153$ m. Calculate the viscosity of the water in kg/(m · s) based on these experimental data. (*c*) Compare the experimental result with the published value of μ at this temperature, and report a percentage error. (*d*) Compute the percentage error in the calculation of μ that would occur if a student forgot to include the kinetic energy flux correction factor in part (*b*) (compare results with and without inclusion of kinetic energy flux correction factor). Explain the importance (or lack of importance) of kinetic energy flux correction factor in a problem such as this.

P3.139 The horizontal pump in Fig. P3.139 discharges 20°C water at 57 m^3/h. Neglecting losses, what power in kW is delivered to the water by the pump?

P3.140 Steam enters a horizontal turbine at 350 lbf/in^2 absolute, 580°C, and 12 ft/s and is discharged at 110 ft/s and 25°C saturated conditions. The mass flow is 2.5 lbm/s, and the heat losses are 7 Btu/lb of steam. If head losses are negligible, how much horsepower does the turbine develop?

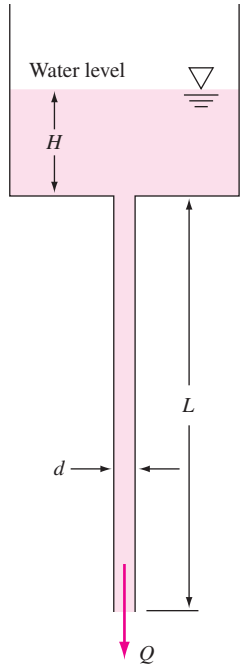

P3.138

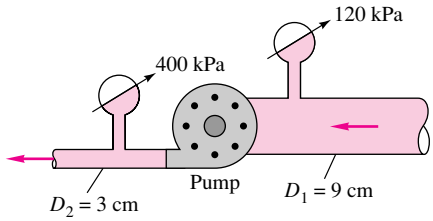

P3.139

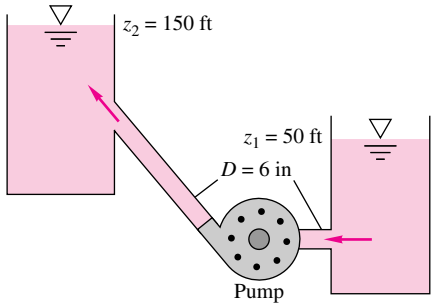

P3.141 Water at 20°C is pumped at 1500 gal/min from the lower to the upper reservoir, as in Fig. P3.141. Pipe friction losses are approximated by $h_f \approx 27V^2/(2g)$, where V is the average velocity in the pipe. If the pump is 75 percent efficient, what horsepower is needed to drive it?

P3.141

whi02172_ch03.qxd 25/10/02 6:44 PM Page 214 Sahuja 79:PQ240:whi02172_combined:PQ240-03:whi02172_ch03_Repro:

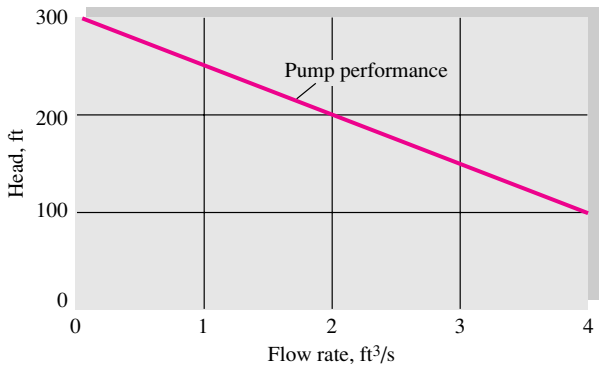

P3.142 A typical pump has a head that, for a given shaft rotation rate, varies with the flow rate, resulting in a *pump performance curve* as in Fig. P3.142. Suppose that this pump is 75 percent efficient and is used for the system in Prob. 3.141. Estimate (*a*) the flow rate, in gal/min, and (*b*) the horsepower needed to drive the pump.

P3.142

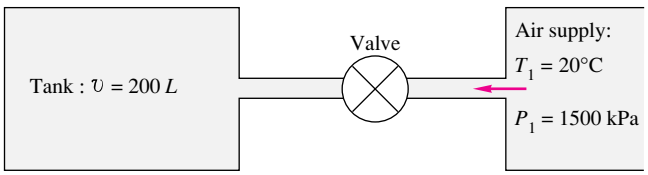

P3.143 The insulated tank in Fig. P3.143 is to be filled from a high-pressure air supply. Initial conditions in the tank are $T = 20°C$ and $p = 200$ kPa. When the valve is opened, the initial mass flow rate into the tank is 0.013 kg/s. Assuming an ideal gas, estimate the initial rate of temperature rise of the air in the tank.

P3.143

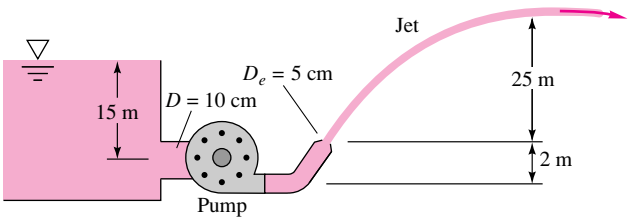

P3.144 The pump in Fig. P3.144 creates a 20°C water jet oriented to travel a maximum horizontal distance. System friction head losses are 6.5 m. The jet may be approximated by the trajectory of frictionless particles. What power must be delivered by the pump?

P3.144

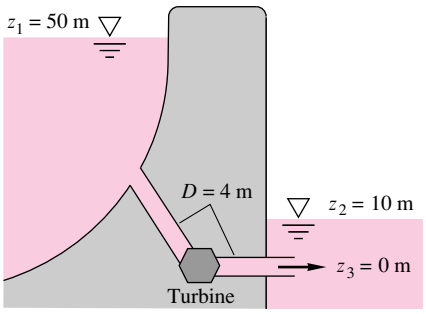

P3.145 The large turbine in Fig. P3.145 diverts the river flow under a dam as shown. System friction losses are $h_f = 3.5V^2/(2g)$, where V is the average velocity in the supply pipe. For what river flow rate in m³/s will the power extracted be 25 MW? Which of the *two* possible solutions has a better "conversion efficiency"?

P3.145

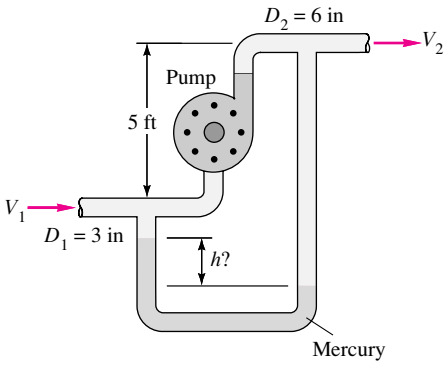

P3.146 Kerosine at 20°C flows through the pump in Fig. P3.146 at 2.3 ft³/s. Head losses between 1 and 2 are 8 ft, and the pump delivers 8 hp to the flow. What should the mercury manometer reading h ft be?

P3.146

P3.147 Repeat Prob. P3.49 by assuming that p_1 is unknown and using Bernoulli's equation with no losses. Compute the new bolt force for this assumption. What is the head loss between 1 and 2 for the data of Prob. P3.49?

P3.148 Reanalyze Prob. P3.54 to estimate the manometer reading h if Bernoulli's equation is valid with zero losses. For the reading $h \approx 58$ cm in Prob. P3.54, what is the head loss between sections 1 and 2?

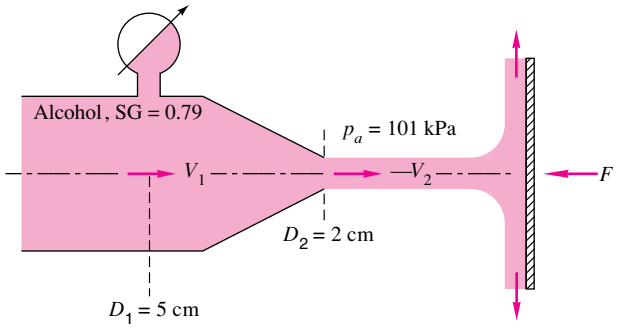

P3.149 A jet of alcohol strikes the vertical plate in Fig. P3.149. A force $F \approx 425$ N is required to hold the plate stationary. Assuming there are no losses in the nozzle, estimate (*a*) the mass flow rate of alcohol and (*b*) the absolute pressure at section 1.

whi02172_ch03.qxd 25/10/02 6:44 PM Page 215 Sahuja 79:PQ240:whi02172_combined:PQ240-03:whi02172_ch03_Repro:

P3.149

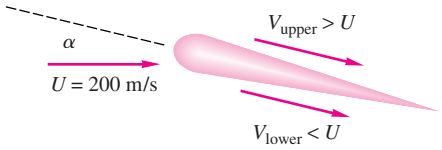

P3.150 An airfoil at an angle of attack α, as in Fig. P3.150, provides lift by a Bernoulli effect, because the lower surface slows the flow (high pressure) and the upper surface speeds up the flow (low pressure). If the foil is 1.5 m long and 18 m wide into the paper, and the ambient air is 5000 m standard atmosphere, estimate the total lift if the average velocities on upper and lower surfaces are 215 m/s and 185 m/s, respectively. Neglect gravity. *Note:* For this case, the angle α is approximately 3°.

P3.150

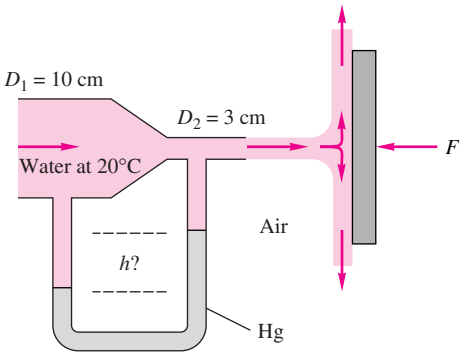

P3.151 Water flows through a circular nozzle, exits into the air as a jet, and strikes a plate, as shown in Fig. P3.151. The force required to hold the plate steady is 70 N. Assuming steady, frictionless, one-dimensional flow, estimate (*a*) the velocities at sections (1) and (2) and (*b*) the mercury manometer reading *h*.

P3.151

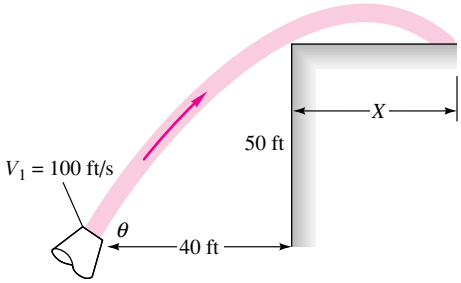

P3.152 A free liquid jet, as in Fig. P3.152, has constant ambient pressure and small losses; hence from Bernoulli's equation $z + V^2/(2g)$ is constant along the jet. For the fire nozzle in the figure, what are (*a*) the minimum and (*b*) the maximum values of θ for which the water jet will clear the corner of the building? For which case will the jet velocity be higher when it strikes the roof of the building?

P3.152

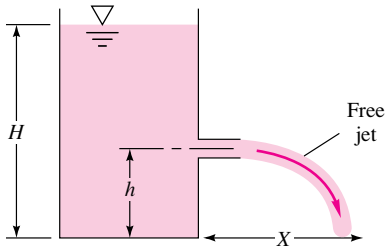

P3.153 For the container of Fig. P3.153 use Bernoulli's equation to derive a formula for the distance X where the free jet leaving horizontally will strike the floor, as a function of h and H. For what ratio h/H will X be maximum? Sketch the three trajectories for h/H = 0.4, 0.5, and 0.6.

P3.153

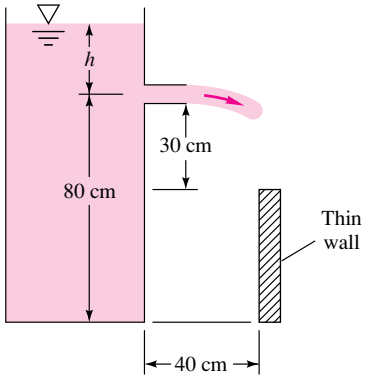

P3.154 In Fig. P3.154 the exit nozzle is horizontal. If losses are negligible, what should the water level h cm be for the free jet to just clear the wall?

P3.154

whi02172_ch03.qxd 25/10/02 6:44 PM Page 216 Sahuja 79:PQ240:whi02172_combined:PQ240-03:whi02172_ch03_Repro:

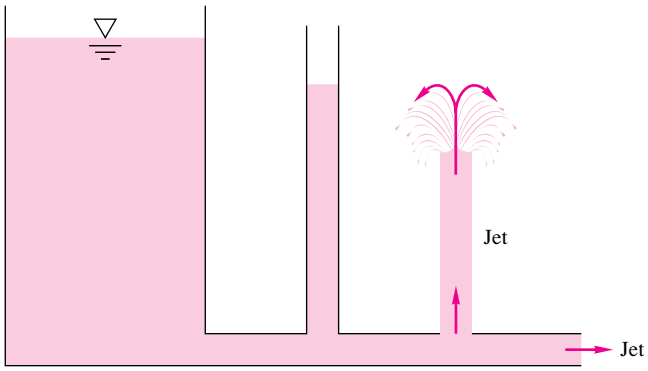

P3.155 Bernoulli's 1738 treatise *Hydrodynamica* contains many excellent sketches of flow patterns related to his frictionless relation. One, however, redrawn here as Fig. P3.155, seems physically misleading. Can you explain what might be wrong with the figure?

P3.155

P3.156 A blimp cruises at 75 mi/h through sea-level standard air. A differential pressure transducer connected between the nose and the side of the blimp registers 950 Pa. Estimate (*a*) the absolute pressure at the nose and (*b*) the absolute velocity of the air near the blimp side.

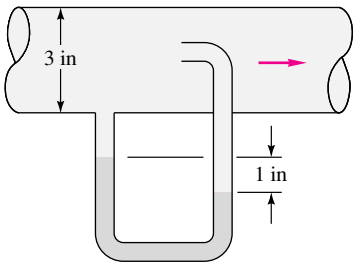

P3.157 The manometer fluid in Fig. P3.157 is mercury. Estimate the volume flow in the tube if the flowing fluid is (*a*) gasoline and (*b*) nitrogen, at 20°C and 1 atm.

P3.157

P3.158 In Fig. P3.158 the flowing fluid is CO_2 at 20°C. Neglect losses. If $p_1 = 170$ kPa and the manometer fluid is Meriam red oil (SG = 0.827), estimate (*a*) p_2 and (*b*) the gas flow rate in m^3/h.

P3.159 Our 0.625-in-diameter hose is too short, and it is 125 ft from the 0.375-in-diameter nozzle exit to the garden. If losses are neglected, what is the minimum gage pressure required, inside the hose, to reach the garden?

P3.160 The air-cushion vehicle in Fig. P3.160 brings in sea-level standard air through a fan and discharges it at high velocity through an annular skirt of 3-cm clearance. If the vehicle weighs 50 kN, estimate (*a*) the required airflow rate and (*b*) the fan power in kW.

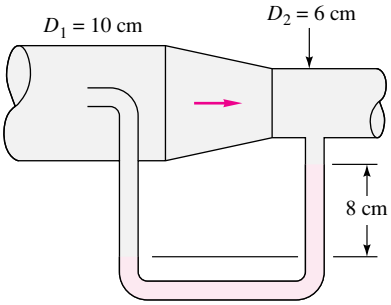

P3.158

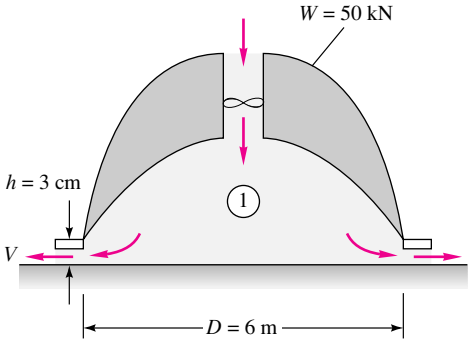

P3.160

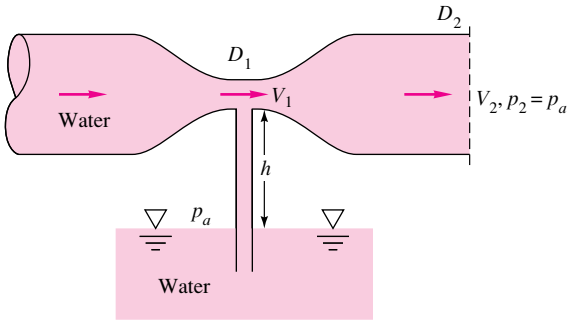

P3.161 A necked-down section in a pipe flow, called a *venturi,* develops a low throat pressure that can aspirate fluid upward from a reservoir, as in Fig. P3.161. Using Bernoulli's equation with no losses, derive an expression for the velocity V_1 that is just sufficient to bring reservoir fluid into the throat.

P3.161

P3.162 Suppose you are designing an air hockey table. The table is 3.0 × 6.0 ft in area, with $\frac{1}{16}$-in-diameter holes spaced every inch in a rectangular grid pattern (2592 holes total). The required jet speed from each hole is estimated to be 50 ft/s. Your job is to select an appropriate blower that will meet the requirements. Estimate

whi02172_ch03.qxd 25/10/02 6:44 PM Page 217 Sahuja 79:PQ240:whi02172_combined:PQ240-03:whi02172_ch03_Repro:

the volumetric flow rate (in ft^3/min) and pressure rise (in lb/in^2) required of the blower. *Hint:* Assume that the air is stagnant in the large volume of the manifold under the table surface, and neglect any frictional losses.

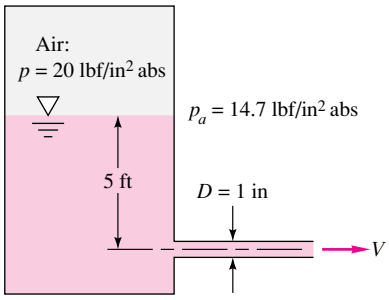

P3.163 The liquid in Fig. P3.163 is kerosene at 20°C. Estimate the flow rate from the tank for (*a*) no losses and (*b*) pipe losses $h_f \approx 4.5V^2/(2g)$.

P3.163

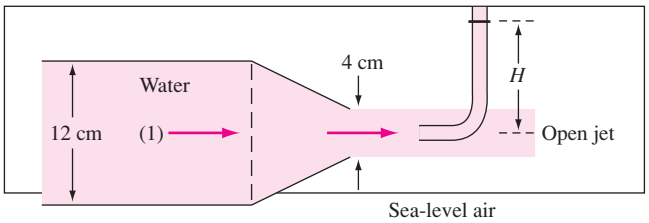

P3.164 In Fig. P3.164 the open jet of water at 20°C exits a nozzle into sea-level air and strikes a stagnation tube as shown. If the pressure at the centerline at section 1 is 110 kPa, and losses are neglected, estimate (*a*) the mass flow in kg/s and (*b*) the height H of the fluid in the stagnation tube.

P3.164

P3.165 A *venturi meter*, shown in Fig. P3.165, is a carefully designed constriction whose pressure difference is a measure of the flow rate in a pipe. Using Bernoulli's equation for steady incompressible flow with no losses, show that the flow rate Q is related to the manometer reading h by

$$Q = \frac{A_2}{\sqrt{1 - (D_2/D_1)^4}}\sqrt{\frac{2gh(\rho_M - \rho)}{\rho}}$$

where ρ_M is the density of the manometer fluid.

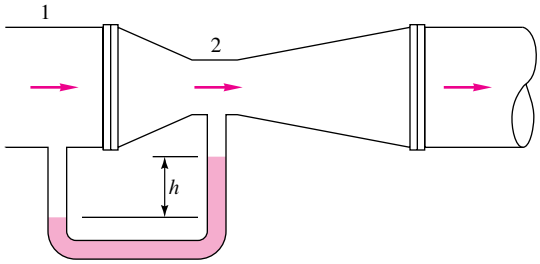

P3.166 An open-circuit wind tunnel draws in sea-level standard air and accelerates it through a contraction into a 1-m by 1-m test section. A differential transducer mounted in the test section wall measures a pressure difference of 45 mm of water between the inside and outside. Estimate (*a*) the test section velocity in mi/h and (*b*) the absolute pressure on the front nose of a small model mounted in the test section.

P3.165

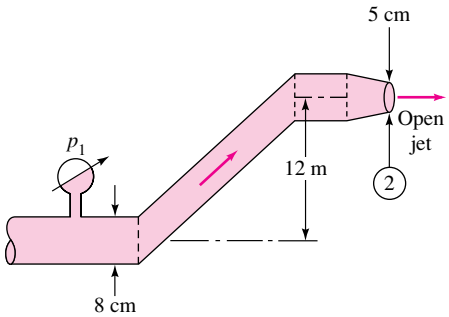

P3.167 In Fig. P3.167 the fluid is gasoline at 20°C at a weight flux of 120 N/s. Assuming no losses, estimate the gage pressure at section 1.

P3.167

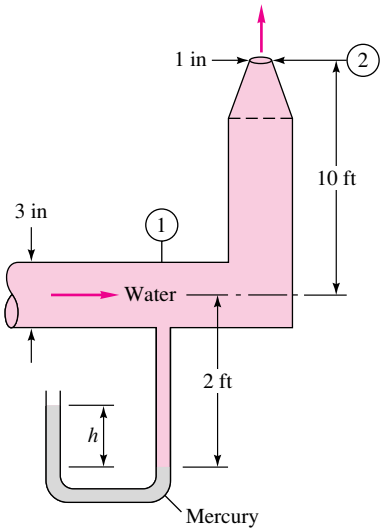

P3.168 In Fig. P3.168 both fluids are at 20°C. If $V_1 = 1.7$ ft/s and losses are neglected, what should the manometer reading h ft be?

P3.168

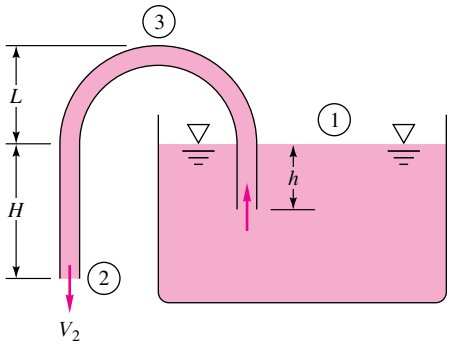

P3.169 Once it has been started by sufficient suction, the *siphon* in Fig. P3.169 will run continuously as long as reservoir

whi02172_ch03.qxd 25/10/02 6:44 PM Page 218 Sahuja 79:PQ240:whi02172_combined:PQ240-03:whi02172_ch03_Repro:

fluid is available. Using Bernoulli's equation with no losses, show (*a*) that the exit velocity V_2 depends only on gravity and the distance H and (*b*) that the lowest (vacuum) pressure occurs at point 3 and depends on the distance $L + H$.

P3.169

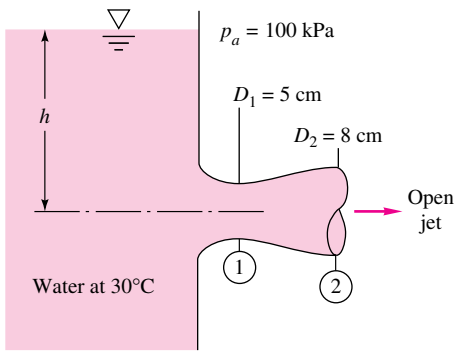

P3.170 If losses are neglected in Fig. P3.170, for what water level h will the flow begin to form vapor cavities at the throat of the nozzle?

P3.170

***P3.171** For the 40°C water flow in Fig. P3.171, estimate the volume flow through the pipe, assuming no losses; then explain what is wrong with this seemingly innocent question. If the actual flow rate is $Q = 40$ m^3/h, compute (*a*) the head loss in ft and (*b*) the constriction diameter D that causes cavitation, assuming that the throat divides the head loss equally and that changing the constriction causes no additional losses.

P3.172 The 35°C water flow of Fig. P3.172 discharges to sea-level standard atmosphere. Neglecting losses, for what nozzle diameter D will cavitation begin to occur? To avoid cavitation, should you increase or decrease D from this critical value?

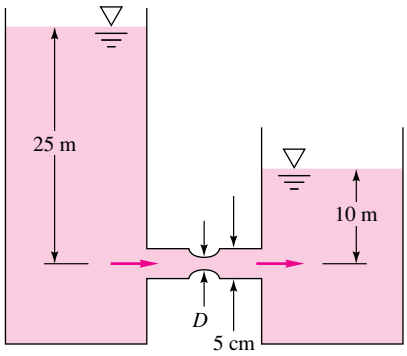

P3.171

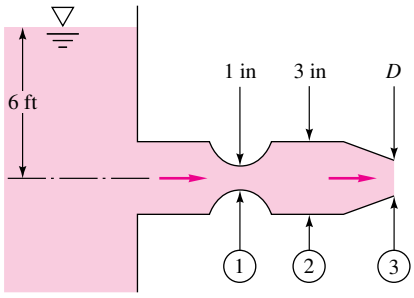

P3.172

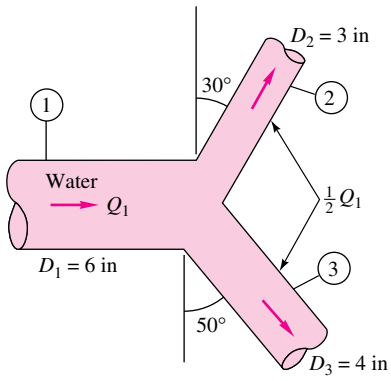

P3.173 The horizontal wye fitting in Fig. P3.173 splits the 20°C water flow rate equally. If $Q_1 = 5$ ft^3/s and $p_1 = 25$ lbf/in^2 (gage) and losses are neglected, estimate (*a*) p_2, (*b*) p_3, and (*c*) the vector force required to keep the wye in place.

P3.173

P3.174 In Fig. P3.174 the piston drives water at 20°C. Neglecting losses, estimate the exit velocity V_2 ft/s. If D_2 is further constricted, what is the maximum possible value of V_2?

P3.175 If the approach velocity is not too high, a hump in the bottom of a water channel causes a dip Δh in the water level, which can serve as a flow measurement. If, as

whi02172_ch03.qxd 25/10/02 6:44 PM Page 219 Sahuja 79:PQ240:whi02172_combined:PQ240-03:whi02172_ch03_Repro:

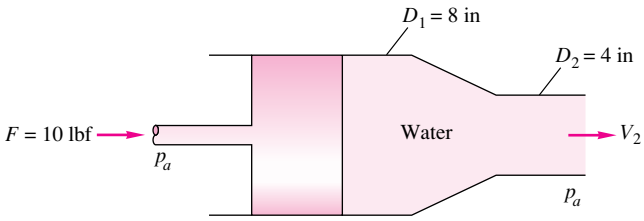

P3.174

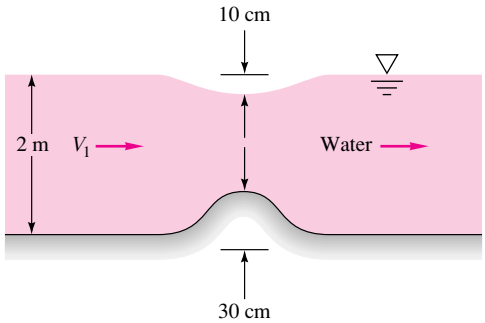

P3.175

shown in Fig. P3.175, $\Delta h = 10$ cm when the bump is 30 cm high, what is the volume flow Q_1 per unit width, assuming no losses? In general, is Δh proportional to Q_1?

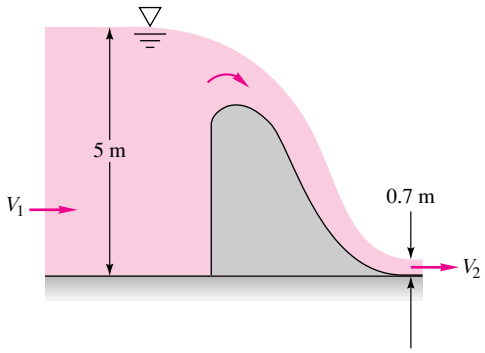

P3.176 In the spillway flow of Fig. P3.176, the flow is assumed uniform and hydrostatic at sections 1 and 2. If losses are neglected, compute (*a*) V_2 and (*b*) the force per unit width of the water on the spillway.

P3.176

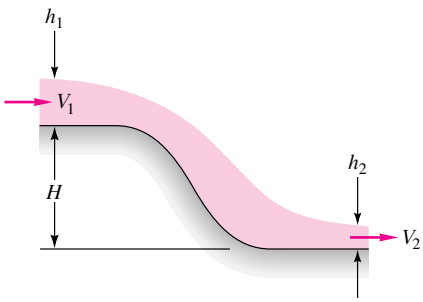

P3.177 For the water channel flow of Fig. P3.177, $h_1 = 1.5$ m, $H = 4$ m, and $V_1 = 3$ m/s. Neglecting losses and assuming uniform flow at sections 1 and 2, find the downstream depth h_2, and show that *two* realistic solutions are possible.

P3.177

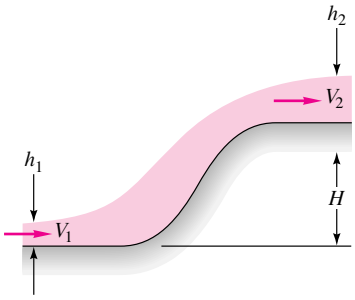

P3.178 For the water channel flow of Fig. P3.178, $h_1 = 0.45$ ft, $H = 2.2$ ft, and $V_1 = 16$ ft/s. Neglecting losses and assuming uniform flow at sections 1 and 2, find the downstream depth h_2; show that *two* realistic solutions are possible.

P3.178

***P3.179** A cylindrical tank of diameter D contains liquid to an initial height h_0. At time $t = 0$ a small stopper of diameter d is removed from the bottom. Using Bernoulli's equation with no losses, derive (*a*) a differential equation for the free-surface height $h(t)$ during draining and (*b*) an expression for the time t_0 to drain the entire tank.

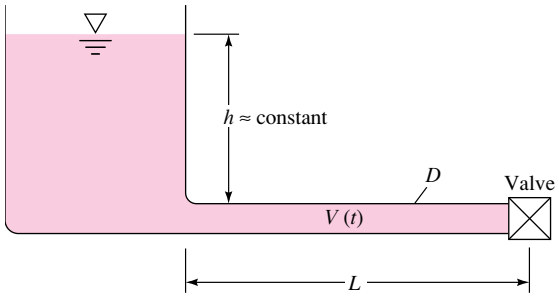

***P3.180** The large tank of incompressible liquid in Fig. P3.180 is at rest when, at $t = 0$, the valve is opened to the atmosphere. Assuming $h \approx$ constant (negligible velocities and accelerations in the tank), use the unsteady frictionless Bernoulli equation to derive and solve a differential equation for $V(t)$ in the pipe.

P3.180

whi02172_ch03.qxd 25/10/02 6:44 PM Page 220 Sahuja 79:PQ240:whi02172_combined:PQ240-03:whi02172_ch03_Repro:

***P3.181** Modify Prob. 3.180 as follows. Let the top of the tank be enclosed and under constant gage pressure p_0. Repeat the analysis to find $V(t)$ in the pipe.

P3.182 The incompressible flow form of Bernoulli's relation, Eq. (3.77), is accurate only for Mach numbers less than about 0.3. At higher speeds, variable density must be accounted for. The most common assumption for compressible fluids is *isentropic flow of an ideal gas,* or $p = C\rho^k$, where $k = c_p/c_v$. Substitute this relation into Eq. (3.75), integrate, and eliminate the constant C. Compare your compressible result with Eq. (3.77) and comment.

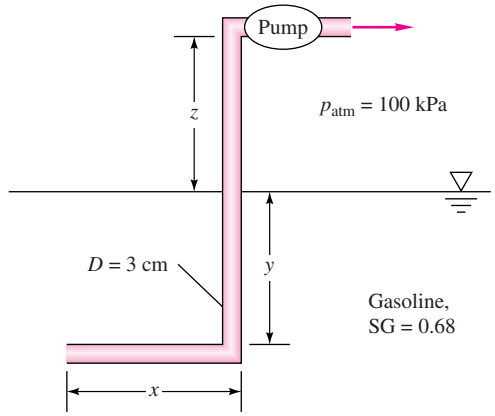

P3.183 The pump in Fig. P3.183 draws gasoline at 20°C from a reservoir. Pumps are in big trouble if the liquid vaporizes (cavitates) before it enters the pump. (*a*) Neglecting losses and assuming a flow rate of 65 gal/min, find the limitations on (x, y, z) for avoiding cavitation. (*b*) If pipe friction losses are included, what additional limitations might be important?

P3.184 For the system of Prob P3.183, let the pump exhaust gasoline at 65 gal/min to the atmosphere through a 3-cm-diameter opening, with no cavitation, when $x = 3$ m, $y = 2.5$ m, and $z = 2$ m. If the friction head loss is $h_{loss} \approx 3.7(V^2/2g)$, where V is the average velocity in the pipe, estimate the horsepower required to be delivered by the pump.

P3.183

P3.185 Water at 20°C flows through a vertical tapered pipe at 163 m^3/h. The entrance diameter is 12 cm, and the pipe diameter reduces linearly by 3 mm for every 2-m rise in elevation. For frictionless flow, if the entrance pressure is 400 kPa, at what elevation will the fluid pressure be 100 kPa?

Word Problems

W3.1 Derive a control volume form of the *second* law of thermodynamics. Suggest some practical uses for your relation in analyzing real fluid flows.

W3.2 Suppose that it is desired to estimate volume flow Q in a pipe by measuring the axial velocity $u(r)$ at specific points. For cost reasons only *three* measuring points are to be used. What are the best radii selections for these three points?

W3.3 Consider water flowing by gravity through a short pipe connecting two reservoirs whose surface levels differ by an amount Δz. Why does the incompressible frictionless Bernoulli equation lead to an absurdity when the flow rate through the pipe is computed? Does the paradox have something to do with the length of the short pipe? Does the paradox disappear if we round the entrance and exit edges of the pipe?

W3.4 Use the steady flow energy equation to analyze flow through a water faucet whose supply pressure is p_0. What physical mechanism causes the flow to vary continuously from zero to maximum as we open the faucet valve?

W3.5 Consider a long sewer pipe, half full of water, sloping downward at angle θ. Antoine Chézy in 1768 determined that the average velocity of such an open channel flow should be $V \approx C\sqrt{R \tan\theta}$, where R is the pipe radius and C is a constant. How does this famous formula relate to the steady flow energy equation applied to a length L of the channel?

W3.6 Put a table tennis ball in a funnel, and attach the small end of the funnel to an air supply. You probably won't be able to blow the ball either up or down out of the funnel. Explain why.

W3.7 How does a *siphon* work? Are there any limitations (such as how high or how low can you siphon water away from a tank)? Also, how far—could you use a flexible tube to siphon water from a tank to a point 100 ft away?

whi02172_ch03.qxd 25/10/02 6:44 PM Page 221 Sahuja 79:PQ240:whi02172_combined:PQ240-03:whi02172_ch03_Repro:

Fundamentals of Engineering Exam Problems

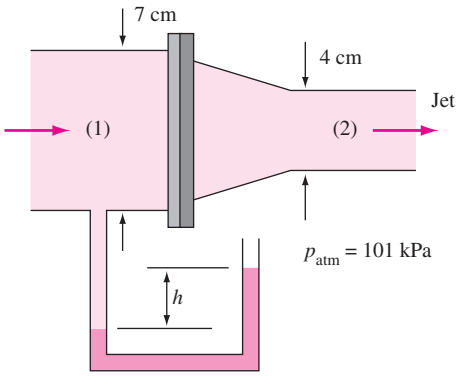

FE3.1 In Fig. FE3.1 water exits from a nozzle into atmospheric pressure of 101 kPa. If the flow rate is 160 gal/min, what is the average velocity at section 1?
(*a*) 2.6 m/s, (*b*) 0.81 m/s, (*c*) 93 m/s, (*d*) 23 m/s, (*e*) 1.62 m/s

FE3.2 In Fig. FE3.1 water exits from a nozzle into atmospheric pressure of 101 kPa. If the flow rate is 160 gal/min and friction is neglected, what is the gage pressure at section 1?
(*a*) 1.4 kPa, (*b*) 32 kPa, (*c*) 43 kPa, (*d*) 29 kPa, (*e*) 123 kPa

FE3.3 In Fig. FE3.1 water exits from a nozzle into atmospheric pressure of 101 kPa. If the exit velocity is $V_2 = 8$ m/s and friction is neglected, what is the axial flange force required to keep the nozzle attached to pipe 1?
(*a*) 11 N, (*b*) 56 N, (*c*) 83 N, (*d*) 123 N, (*e*) 110 N

FE3.1

FE3.4 In Fig. FE3.1 water exits from a nozzle into atmospheric pressure of 101 kPa. If the manometer fluid has a specific gravity of 1.6 and $h = 66$ cm, with friction neglected, what is the average velocity at section 2?
(*a*) 4.55 m/s, (*b*) 2.4 m/s, (*c*) 2.95 m/s, (*d*) 5.55 m/s, (*e*) 3.4 m/s

FE3.5 A jet of water 3 cm in diameter strikes normal to a plate as in Fig. FE3.5. If the force required to hold the plate is 23 N, what is the jet velocity?
(*a*) 2.85 m/s, (*b*) 5.7 m/s, (*c*) 8.1 m/s, (*d*) 4.0 m/s, (*e*) 23 m/s

FE3.6 A fireboat pump delivers water to a vertical nozzle with a 3:1 diameter ratio, as in Fig. FE3.6. If friction is neglected and the flow rate is 500 gal/min, how high will the outlet water jet rise?
(*a*) 2.0 m, (*b*) 9.8 m, (*c*) 32 m, (*d*) 64 m, (*e*) 98 m

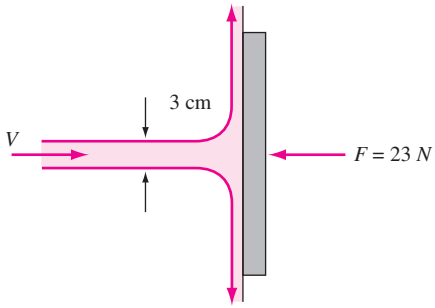

FE3.5

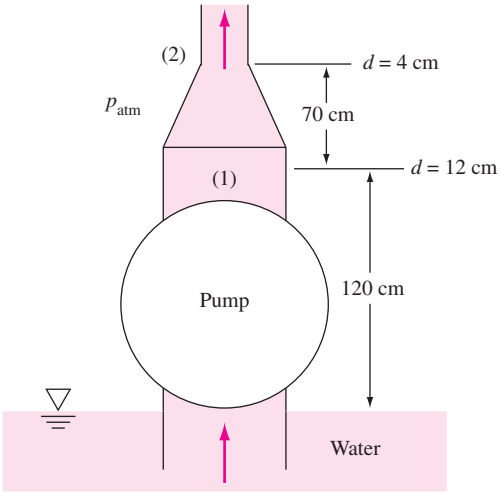

FE3.6

FE3.7 A fireboat pump delivers water to a vertical nozzle with a 3:1 diameter ratio, as in Fig. FE3.6. If friction is neglected and the pump increases the pressure at section 1 to 51 kPa (gage), what will be the resulting flow rate?
(*a*) 187 gal/min, (*b*) 199 gal/min, (*c*) 214 gal/min, (*d*) 359 gal/min, (*e*) 141 gal/min

FE3.8 A fireboat pump delivers water to a vertical nozzle with a 3:1 diameter ratio, as in Fig. FE3.6. If duct and nozzle friction are neglected and the pump provides 12.3 ft of head to the flow, what will be the outlet flow rate?
(*a*) 85 gal/min, (*b*) 120 gal/min, (*c*) 154 gal/min, (*d*) 217 gal/min, (*e*) 285 gal/min

whi02172_ch03.qxd 25/10/02 6:45 PM Page 222 Sahuja 79:PQ240:whi02172_combined:PQ240-03:whi02172_ch03_Repro:

FE3.9 Water flowing in a smooth 6-cm-diameter pipe enters a venturi contraction with a throat diameter of 3 cm. Upstream pressure is 120 kPa. If cavitation occurs in the throat at a flow rate of 155 gal/min, what is the estimated fluid vapor pressure, assuming ideal frictionless flow?
(*a*) 6 kPa, (*b*) 12 kPa, (*c*) 24 kPa, (*d*) 31 kPa, (*e*) 52 kPa

FE3.10 Water flowing in a smooth 6-cm-diameter pipe enters a venturi contraction with a throat diameter of 4 cm. Upstream pressure is 120 kPa. If the pressure in the throat is 50 kPa, what is the flow rate, assuming ideal frictionless flow?
(*a*) 7.5 gal/min, (*b*) 236 gal/min, (*c*) 263 gal/min, (*d*) 745 gal/min, (*e*) 1053 gal/min

Comprehensive Problems

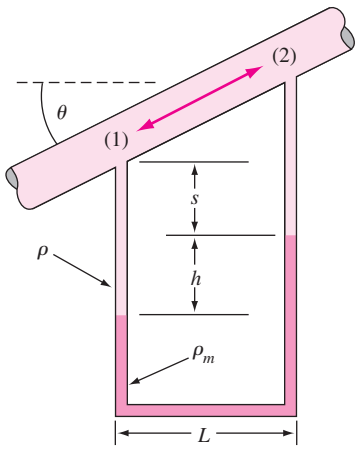

C3.1 In a certain industrial process, oil of density ρ flows through the inclined pipe in Fig. C3.1. A *U*-tube manometer, with fluid density ρ_m, measures the pressure difference between points 1 and 2, as shown. The pipe flow is steady, so that the fluids in the manometer are stationary. (*a*) Find an analytic expression for $p_1 - p_2$ in terms of the system parameters. (*b*) Discuss the conditions on h necessary for there to be no flow in the pipe. (*c*) What about flow *up,* from 1 to 2? (*d*) What about flow *down*, from 2 to 1?

C3.1

C3.2 A rigid tank of volume $\mathcal{V} = 1.0\ \text{m}^3$ is initially filled with air at 20°C and $p_0 = 100$ kPa. At time $t = 0$, a vacuum pump is turned on and evacuates air at a constant volume flow rate $Q = 80$ L/min (regardless of the pressure). Assume an ideal gas and an isothermal process. (*a*) Set up a differential equation for this flow. (*b*) Solve this equation for t as a function of ($\mathcal{V}$, Q, p, p_0). (*c*) Compute the time in minutes to pump the tank down to $p = 20$ kPa. *Hint:* Your answer should lie between 15 and 25 min.

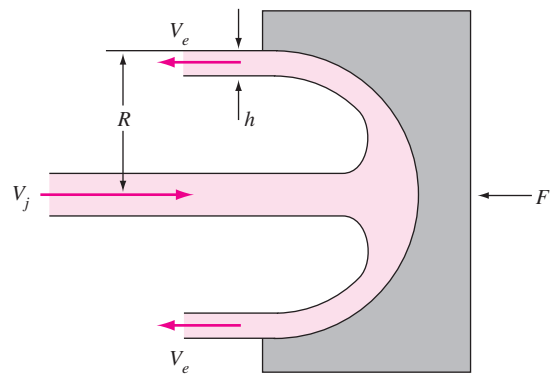

C3.3 Suppose the same steady water jet as in Prob. P3.40 (jet velocity 8 m/s and jet diameter 10 cm) impinges instead on a cup cavity as shown in Fig. C3.3. The water is turned 180° and exits, due to friction, at lower velocity, $V_e = 4$ m/s. (Looking from the left, the exit jet is a circular annulus of outer radius R and thickness h, flowing toward the viewer.) The cup has a radius of curvature of 25 cm. Find (*a*) the thickness h of the exit jet and (*b*) the force F required to hold the cupped object in place. (*c*) Compare part (*b*) to Prob. 3.40, where $F \approx 500$ N, and give a physical explanation as to why F has changed.

C3.3

C3.4 The air flow underneath an air hockey puck is very complex, especially since the air jets from the air hockey table impinge on the underside of the puck at various points nonsymmetrically. A reasonable approximation is that at any given time, the gage pressure on the bottom of the puck is halfway between zero (atmospheric pressure) and the stagnation pressure of the impinging jets. (Stagnation pressure is defined as $p_0 = \frac{1}{2}\rho V_{\text{jet}}^2$.) (*a*) Find the jet velocity V_{jet} required to support an air hockey puck of weight W and diameter d. Give your answer in terms of W, d, and the density ρ of the air. (*b*) For $W = 0.05$ lbf and $d = 2.5$ in, estimate the required jet velocity in ft/s.

whi02172_ch03.qxd 25/10/02 6:45 PM Page 223 Sahuja 79:PQ240:whi02172_combined:PQ240-03:whi02172_ch03_Repro:

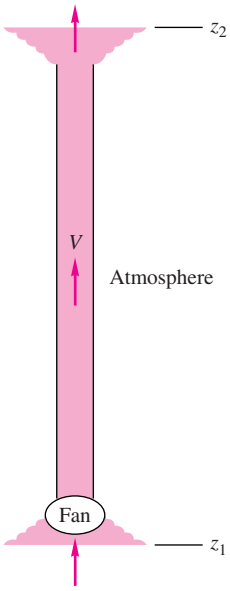

C3.5

C3.5 Neglecting friction sometimes leads to odd results. You are asked to analyze and discuss the following example in Fig. C3.5. A fan blows air through a duct from section 1 to section 2, as shown. Assume constant air density ρ. Neglecting frictional losses, find a relation between the required fan head h_p and the flow rate and the elevation change. Then explain what may be an unexpected result.

Design Project

D3.1 Let us generalize Probs. P3.141 and P3.142, in which a pump performance curve was used to determine the flow rate between reservoirs. The particular pump in Fig. P3.142 is one of a family of pumps of similar shape, whose dimensionless performance is as follows:

Head:

$$\phi \approx 6.04 - 161\zeta \qquad \phi = \frac{gh}{n^2 D_p^2} \quad \text{and} \quad \zeta = \frac{Q}{nD_p^3}$$

Efficiency:

$$\eta \approx 70\zeta - 91{,}500\zeta^3 \qquad \eta = \frac{\text{power to water}}{\text{power input}}$$

where h_p is the pump head (ft), n is the shaft rotation rate (r/s), and D_p is the impeller diameter (ft). The range of validity is $0 < \zeta < 0.027$. The pump of Fig. P3.142 had $D_p = 2$ ft in diameter and rotated at $n = 20$ r/s (1200 r/min). The solution to Prob. P3.142, namely, $Q \approx 2.57$ ft^3/s and $h_p \approx 172$ ft, corresponds to $\phi \approx 3.46$, $\zeta \approx 0.016$, $\eta \approx 0.75$ (or 75 percent), and power to the water $= \rho g Q h_p \approx$ 27,500 ft · lbf/s (50 hp). Please check these numerical values before beginning this project.

Now restudy Prob. P3.142 to select a *low-cost* pump that rotates at a rate no slower than 600 r/min and delivers no less than 1.0 ft^3/s of water. Assume that the cost of the pump is linearly proportional to the power input required. Comment on any limitations to your results.

References

1. D. T. Greenwood and W. M. Greenfield, *Principles of Dynamics*, 2d ed., Prentice-Hall, Upper Saddle River, NJ, 1987.
2. T. von Kármán, *The Wind and Beyond*, Little, Brown, Boston, 1967.
3. J. P. Holman, *Heat Transfer*, 8th ed., McGraw-Hill, New York, 1997.
4. A. G. Hansen, *Fluid Mechanics*, Wiley, New York, 1967.
5. M. C. Potter, D. C. Wiggert, and M. Hondzo, *Mechanics of Fluids*, Brooks/Cole, Chicago, 2001.
6. R. E. Sonntag, C. Borgnakke, and G. J. Van Wylen, *Fundamentals of Thermodynamics,* 5th ed., John Wiley, New York, 1997.
7. Y. A. Cengel and M. A. Boles, *Thermodynamics: An Engineering Approach*, 4th ed., McGraw-Hill, New York, 2001.
8. J. D. Anderson, *Computational Fluid Dynamics: The Basics with Applications*, McGraw-Hill, New York, 1995.